To be able to count using coins

Success criteria:

- ✓ I can use coins to count in 1s, 2s, 5s and 10s, comparing sets of coins of different values

To be able to count using coins

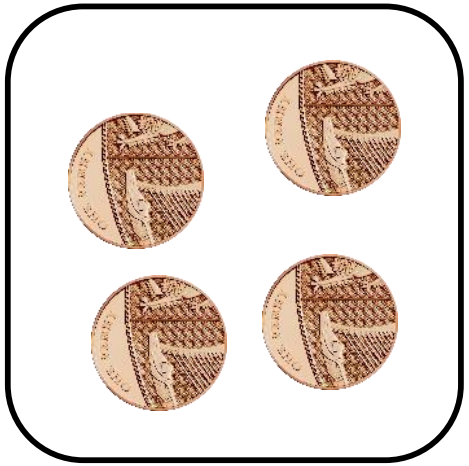

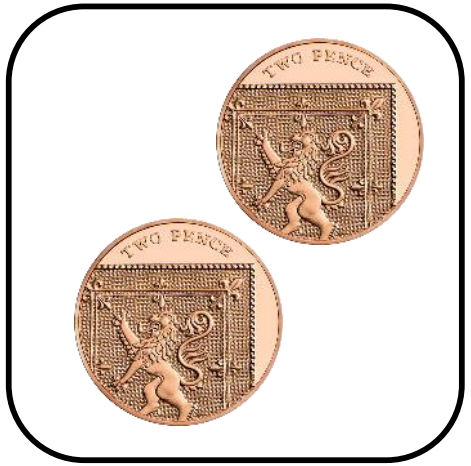

Starter:

Look at the sets of coins below

What’s the same? What’s different?

Explain your answer to your grown up.

To be able to count using coins

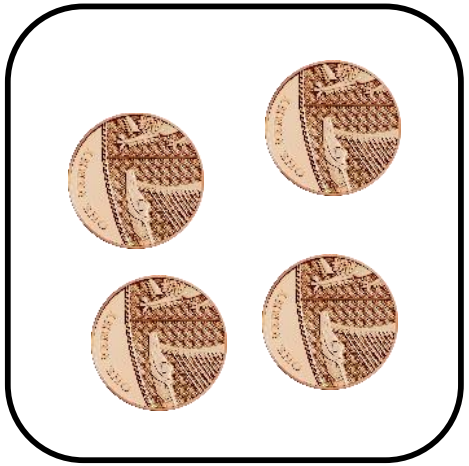

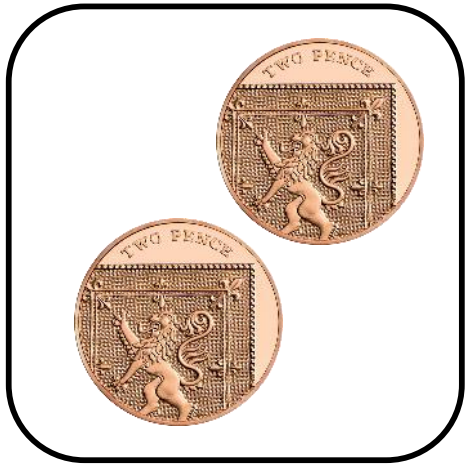

Starter:

Look at the sets of coins below

Both boxes have 4 p in them.
The left-hand box has four 1 p coins, the right-hand box has two 2 p coins.

To be able to count using coins

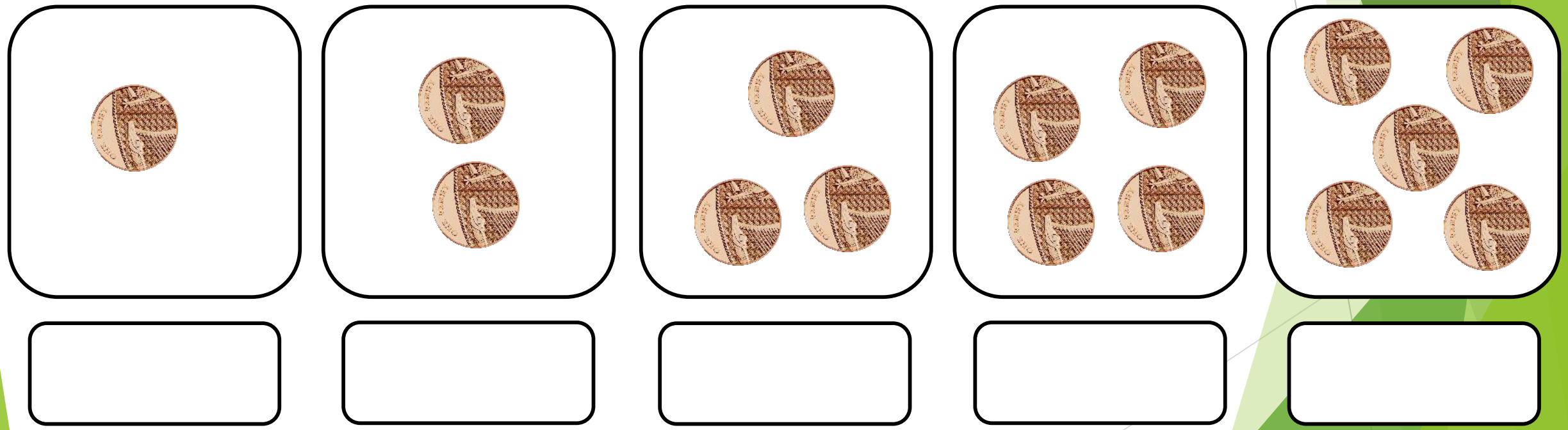

Talking Time:

How much money is in each of the boxes below? Write the answers into your book.

To be able to count using coins

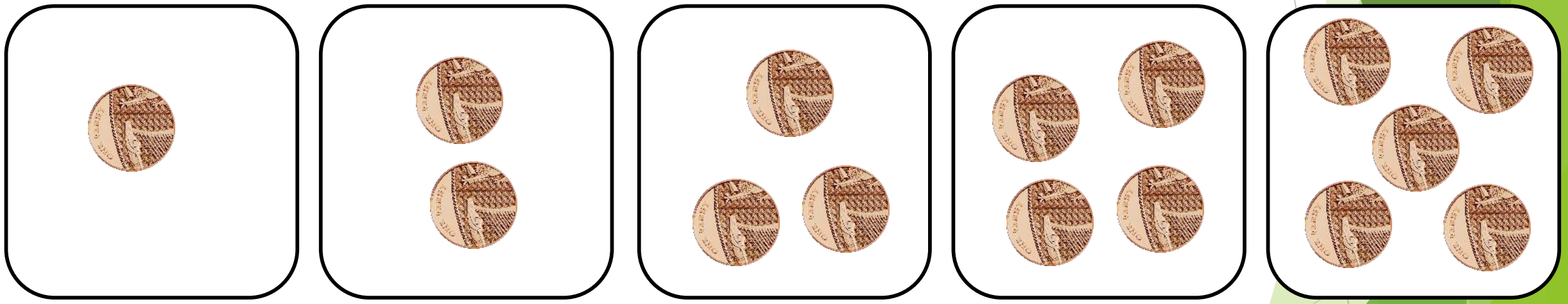

Talking Time:

How much money is in each of the boxes below?

1 p

2 p

3 p

4 p

5 p

To be able to count using coins

Activity 1:

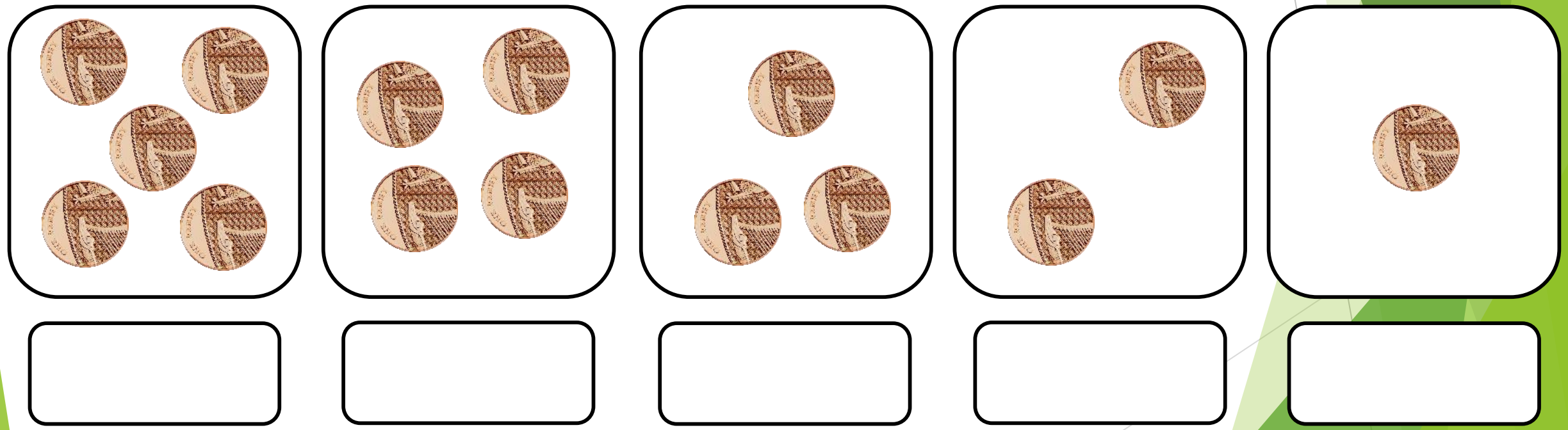

How much money is in each of the boxes below?

To be able to count using coins

Activity 1:

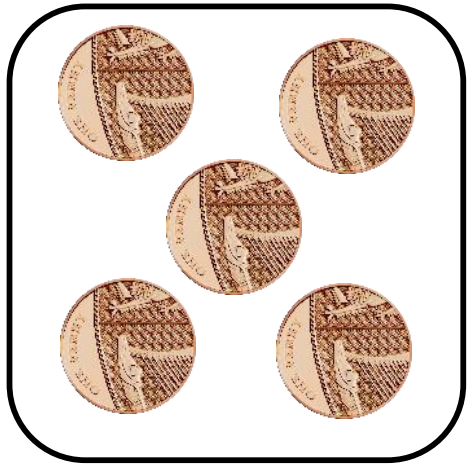

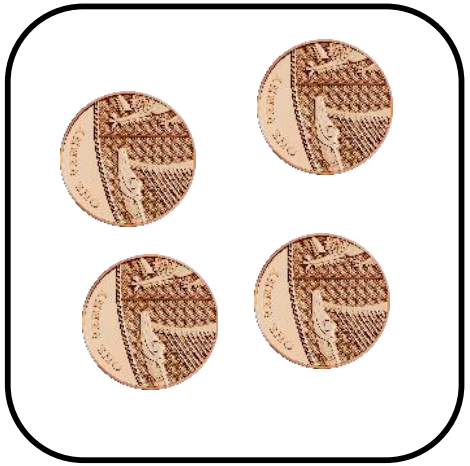

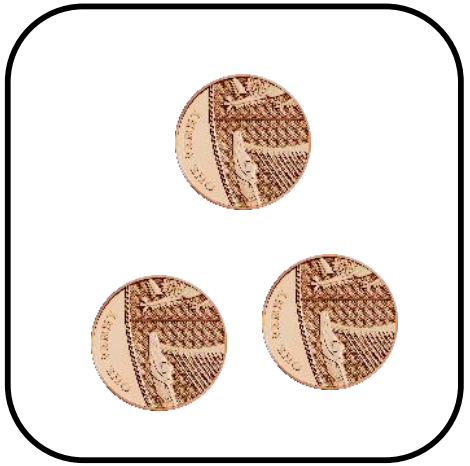

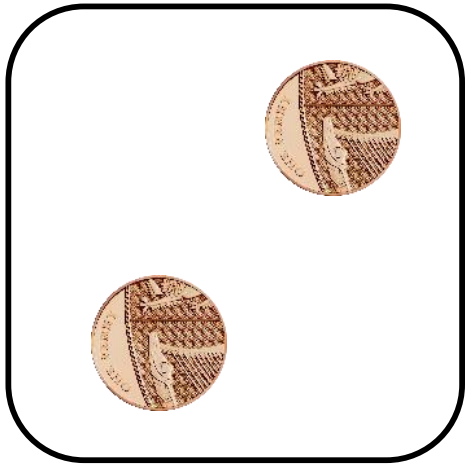

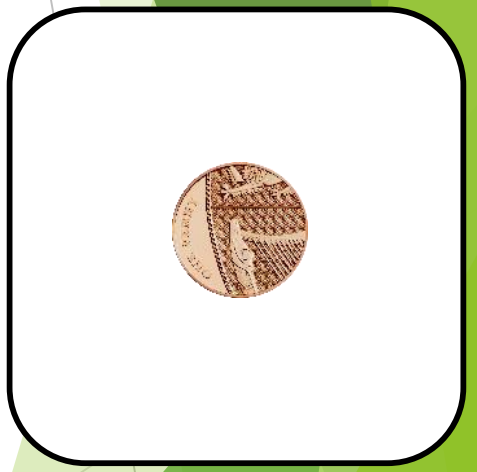

How much money is in each of the boxes below?

5 p

4 p

3 p

2 p

1 p

To be able to count using coins

Talking Time:

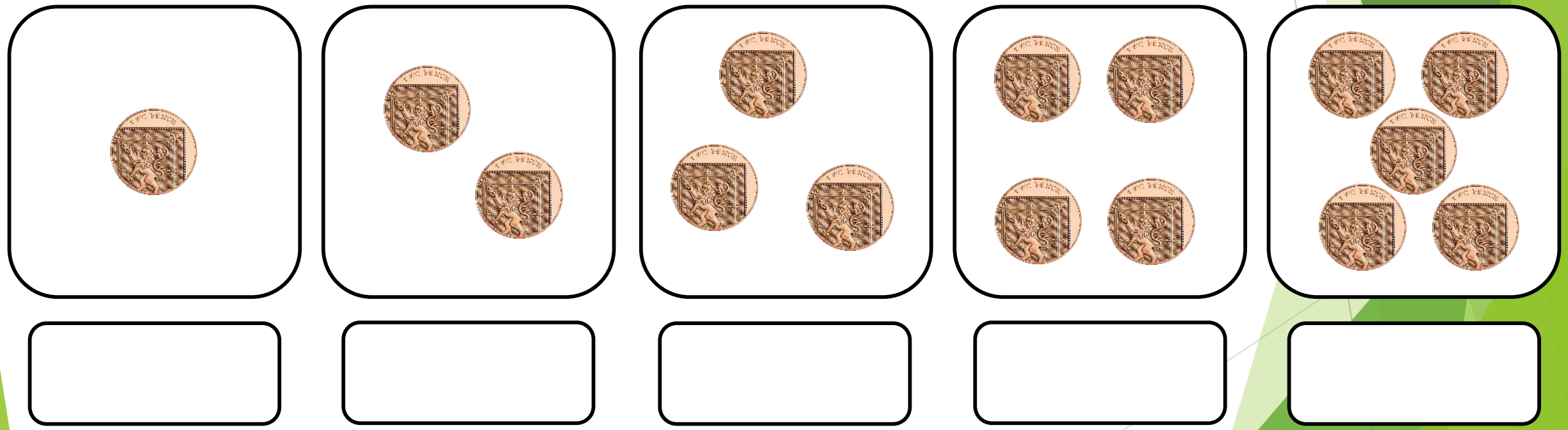

How much money is in each of the boxes below?

To be able to count using coins

Talking Time:

How much money is in each of the boxes below?

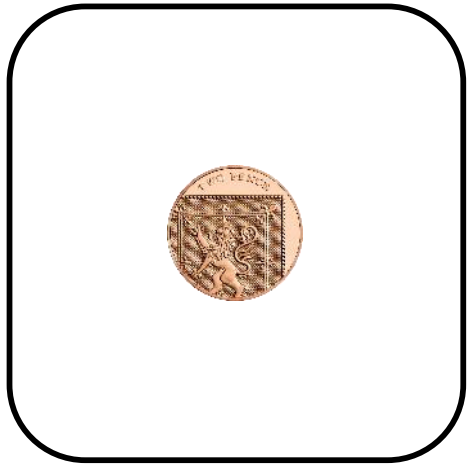

2 p

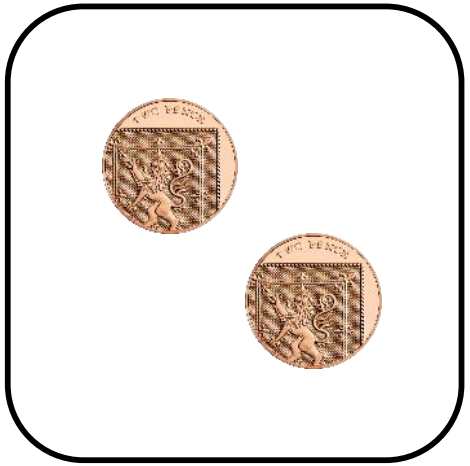

4 p

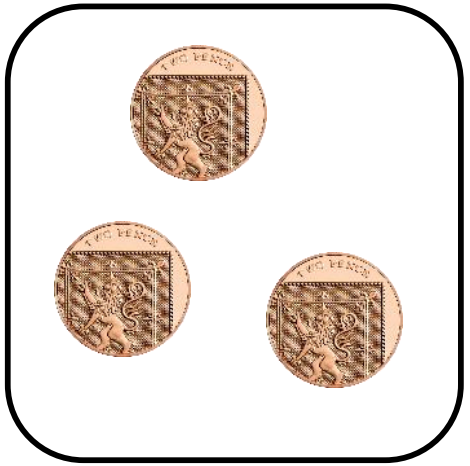

6 p

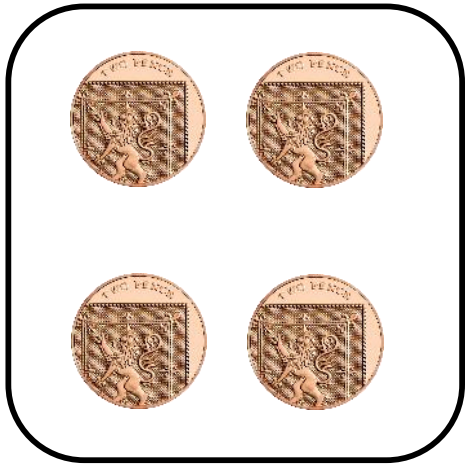

8 p

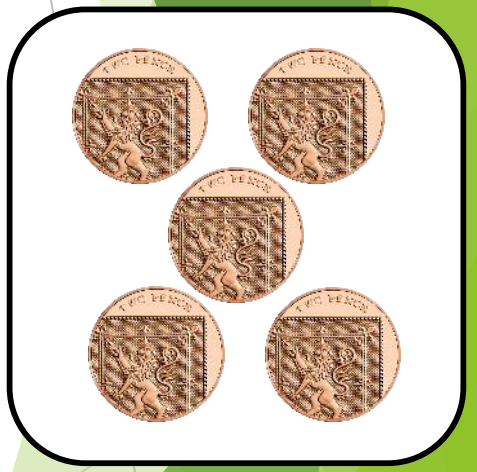

10 p

To be able to count using coins

Activity 2:

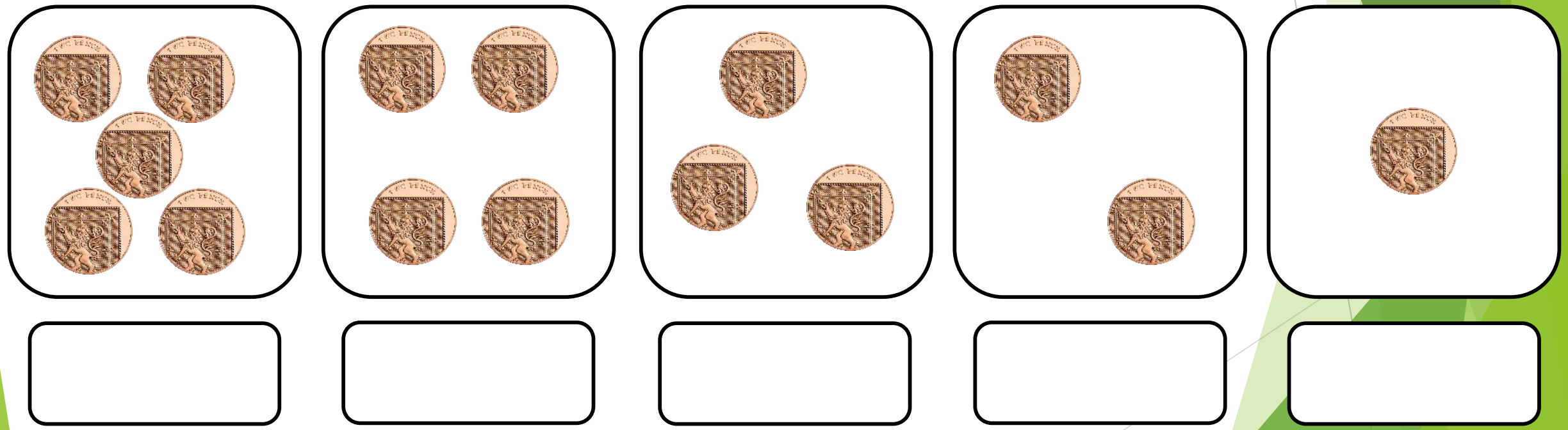

How much money is in each of the boxes below?

To be able to count using coins

Activity 2:

How much money is in each of the boxes below?

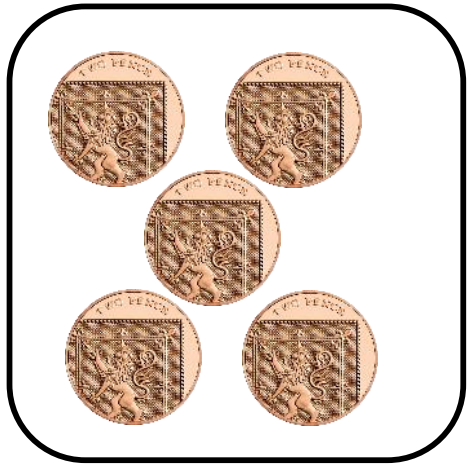

10 p

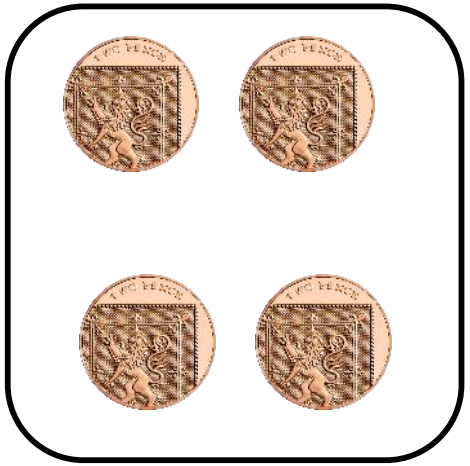

8 p

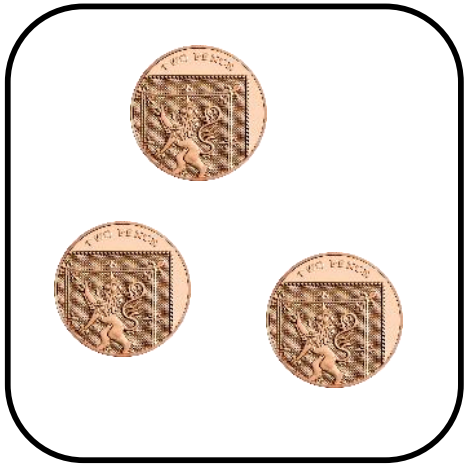

6 p

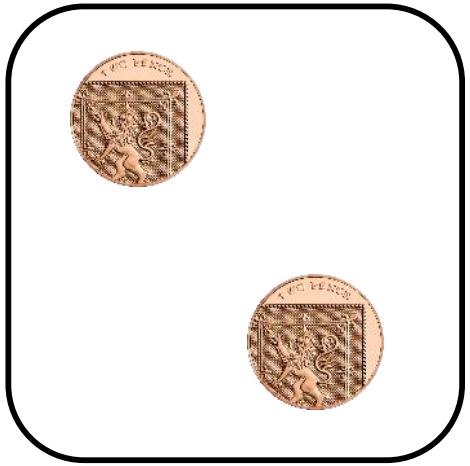

4 p

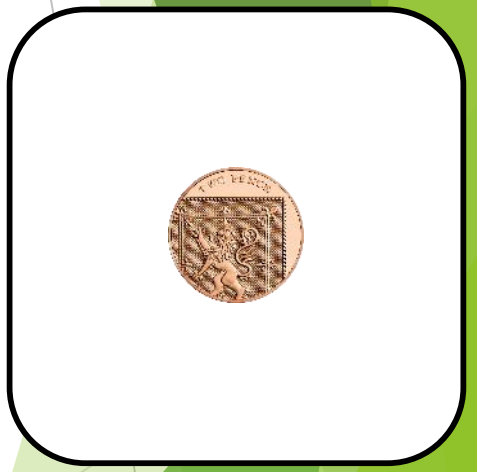

2 p

To be able to count using coins

Talking Time:

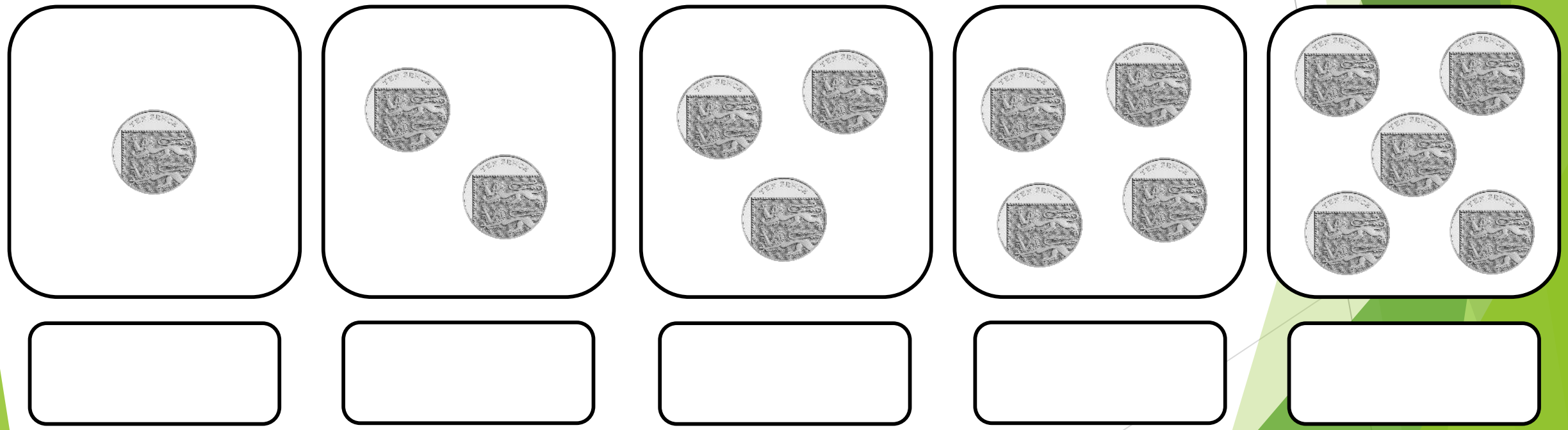

How much money is in each of the boxes below?

Look Carefully!
What is each coin worth?

To be able to count using coins

Talking Time:

How much money is in each of the boxes below?

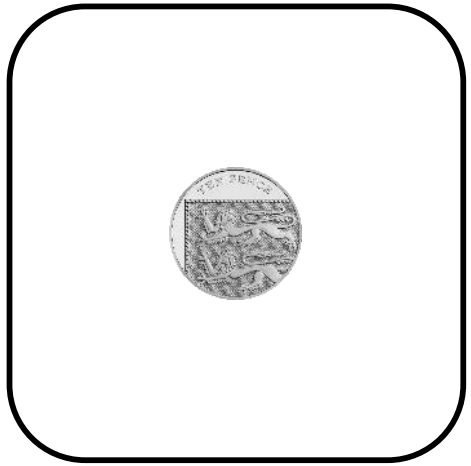

10 p

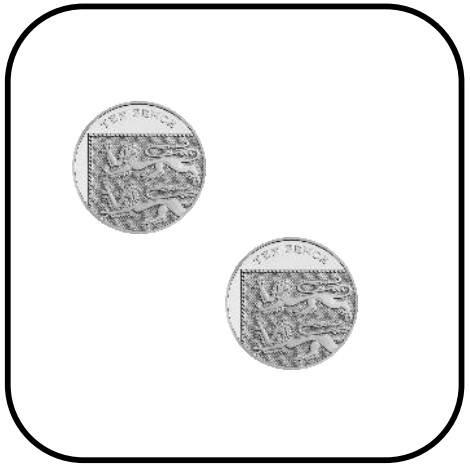

20 p

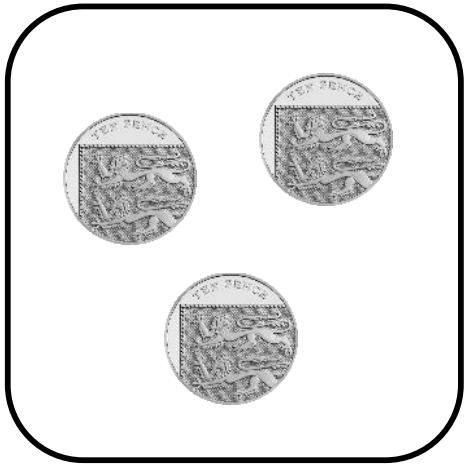

30 p

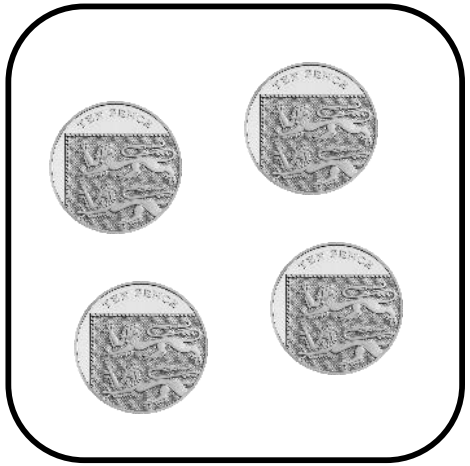

40 p

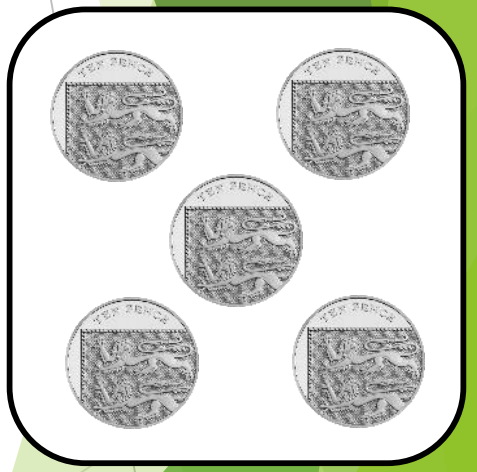

50 p

To be able to count using coins

Activity 3:

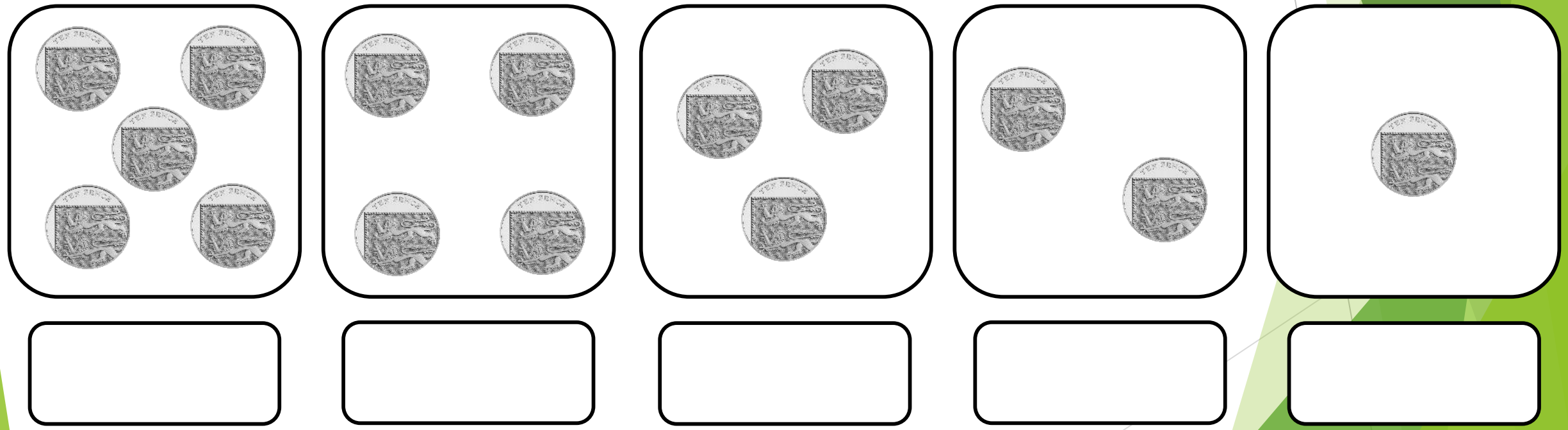

How much money is in each of the boxes below?

Umm, have you noticed? What are you counting in?

To be able to count using coins

Activity 3:

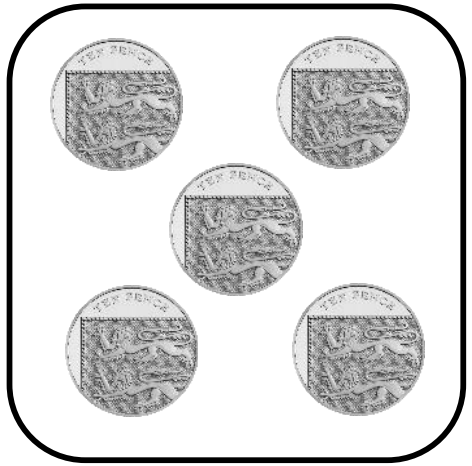

How much money is in each of the boxes below?

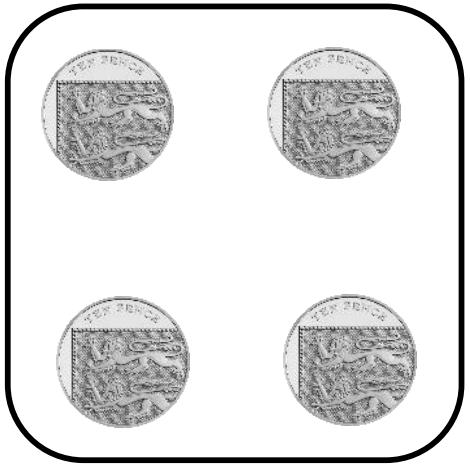

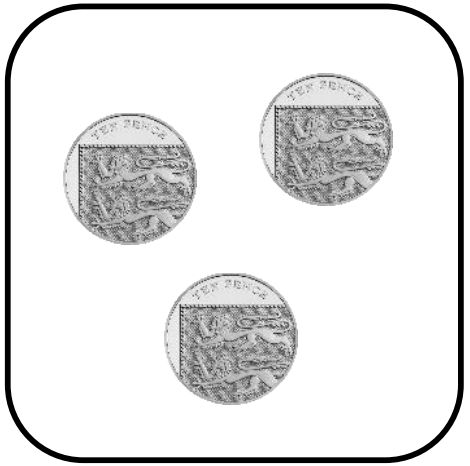

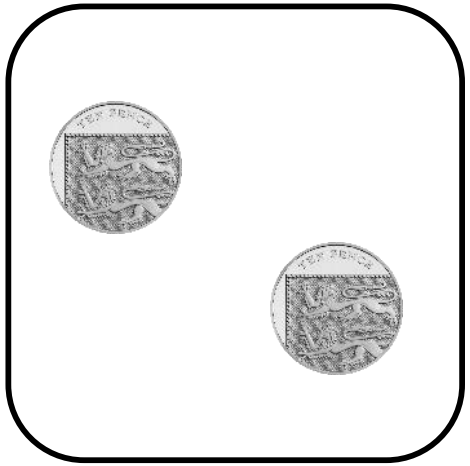

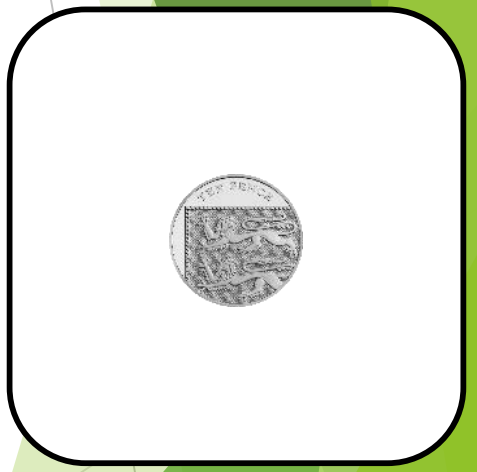

50 p

40 p

30 p

20 p

10 p

To be able to count using coins

Look carefully again, the coins have changed.

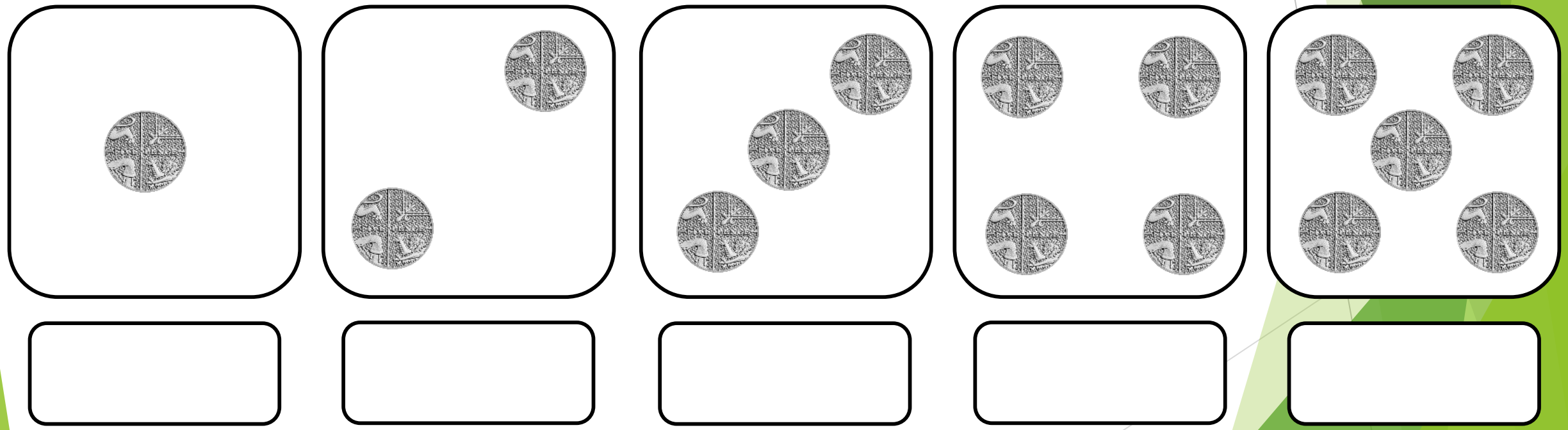

Talking Time:

How much money is in each of the boxes below?

To be able to count using coins

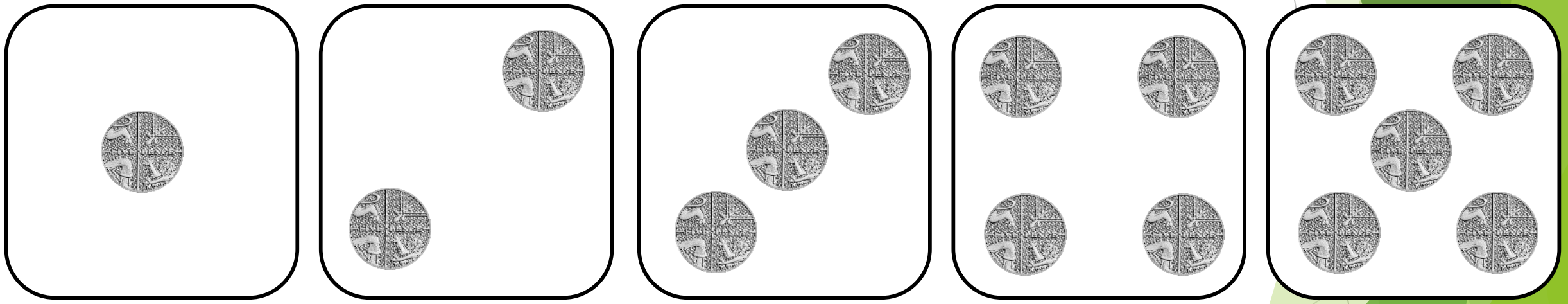

Talking Time:

How much money is in each of the boxes below?

5 p

10 p

15 p

20 p

25 p

To be able to count using coins

Activity 4:

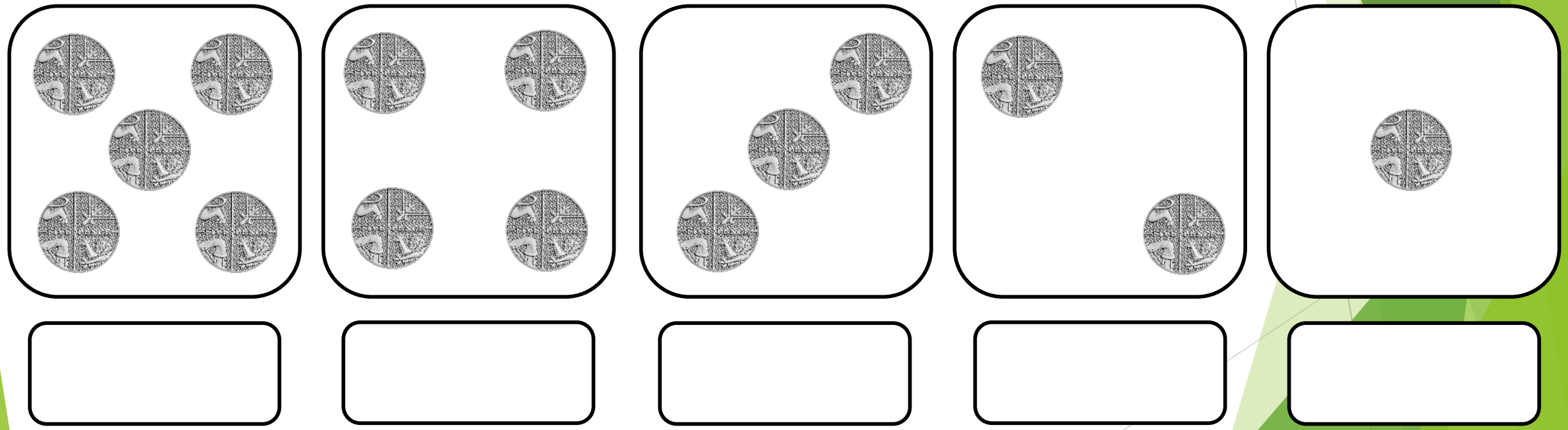

How much money is in each of the boxes below?

To be able to count using coins

Activity 4:

How much money is in each of the boxes below?

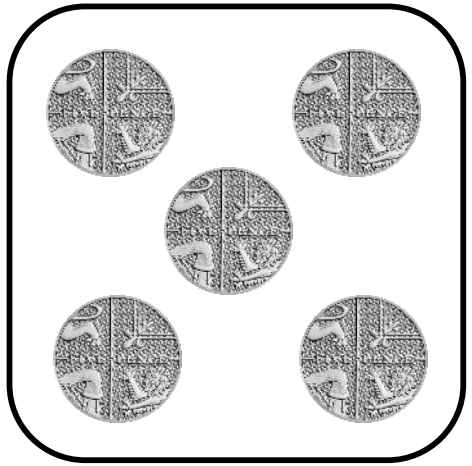

25 p

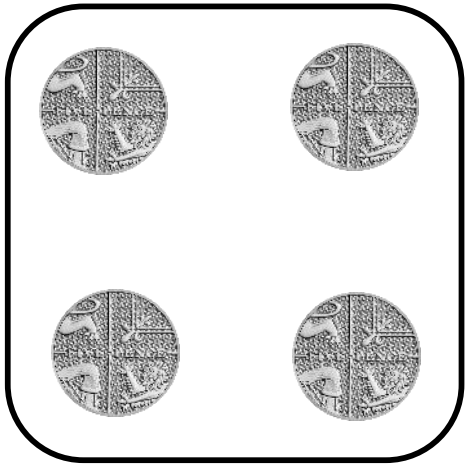

20 p

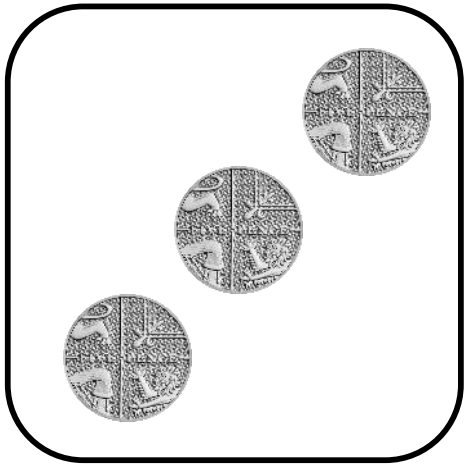

15 p

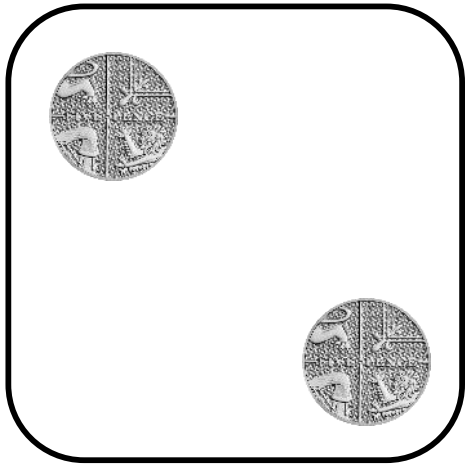

10 p

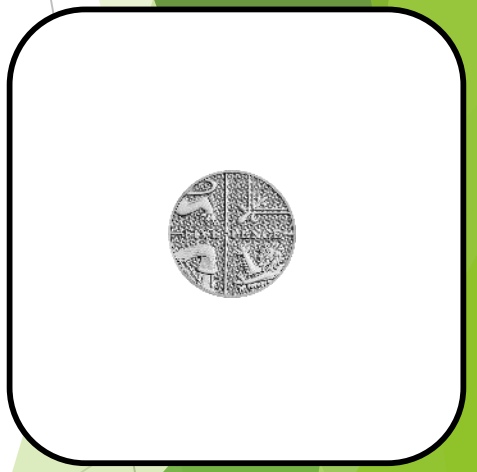

5 p

To be able to count using coins

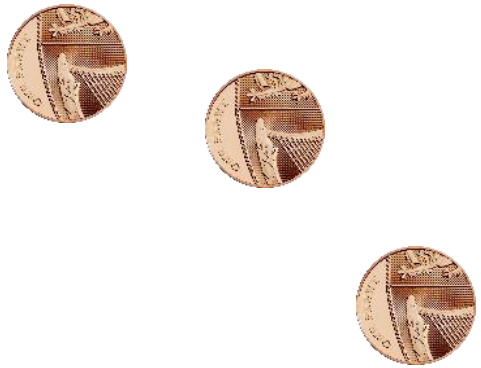

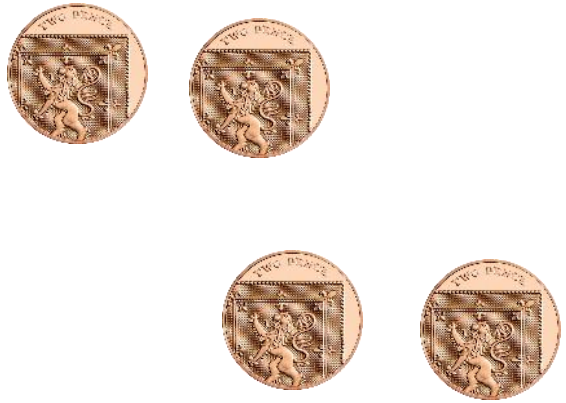

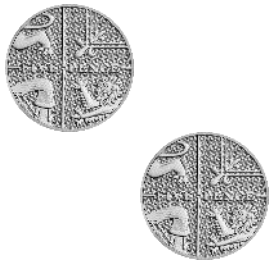

Talking Time:

How much money is in each of the boxes below?

To be able to count using coins

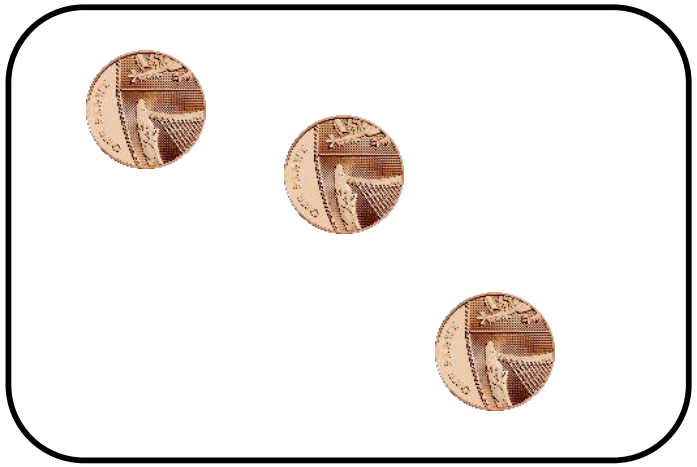

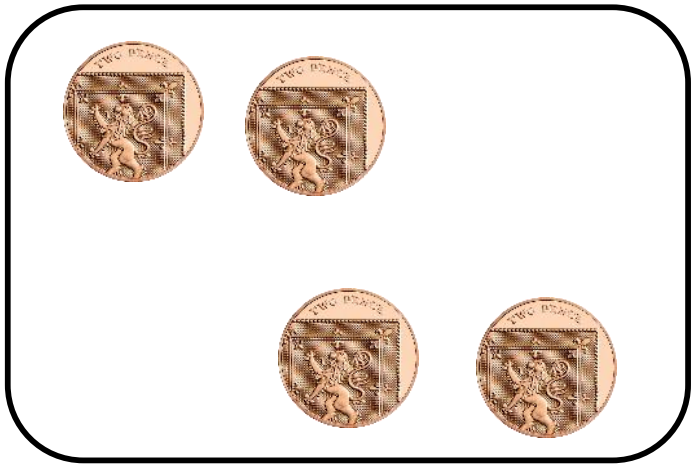

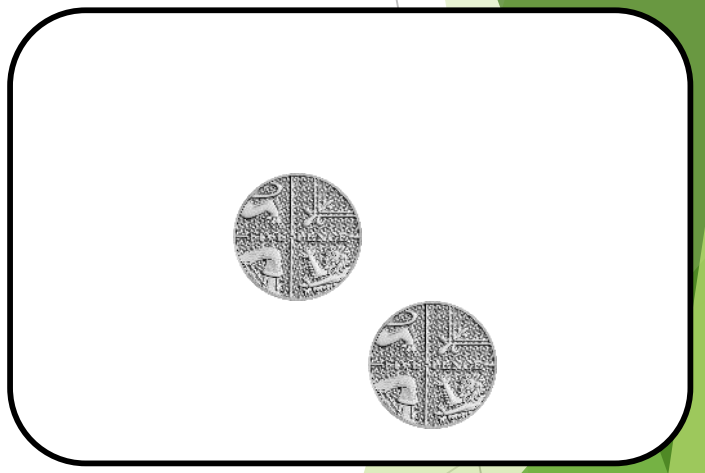

Talking Time:

How much money is in each of the boxes below?

3 p

8 p

10 p

To be able to count using coins

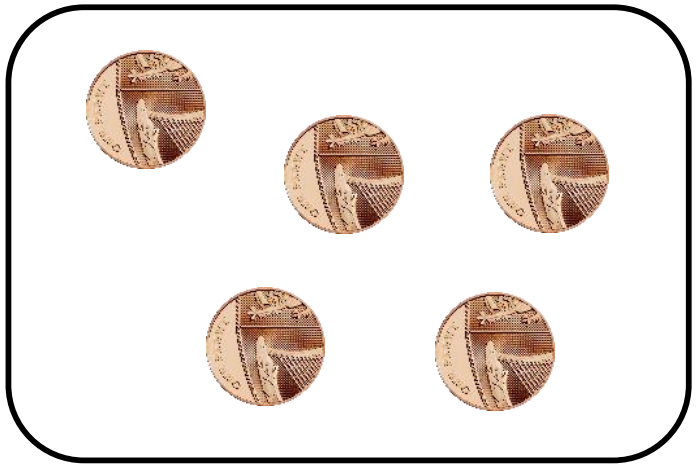

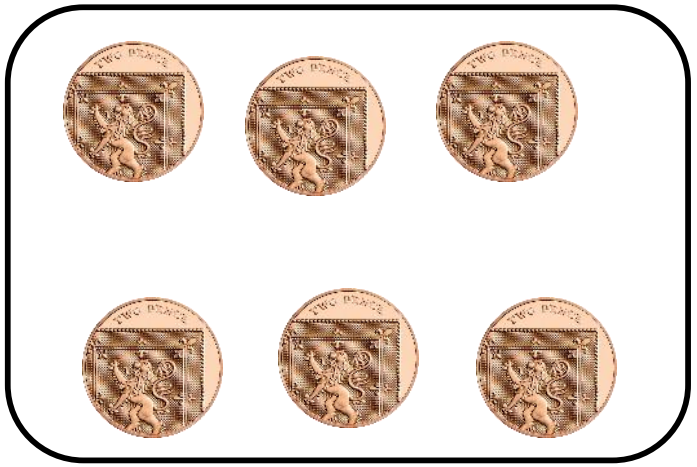

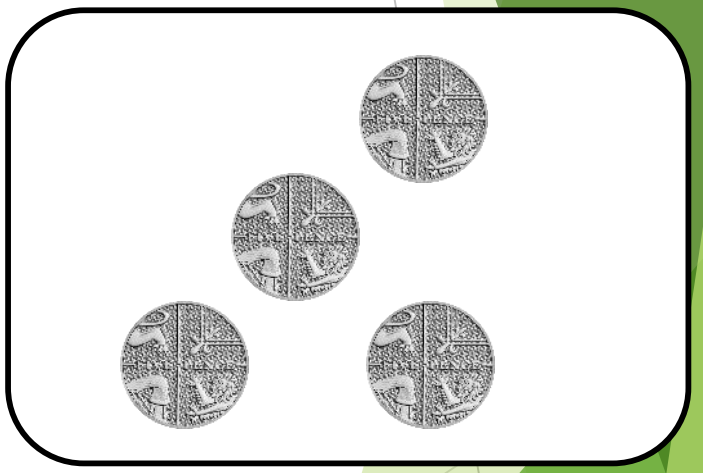

Talking Time:

How much money is in each of the boxes below?

To be able to count using coins

Talking Time:

How much money is in each of the boxes below?

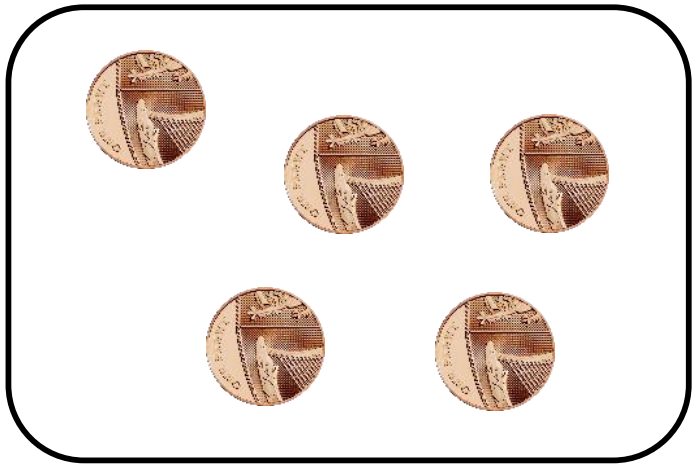

5 p

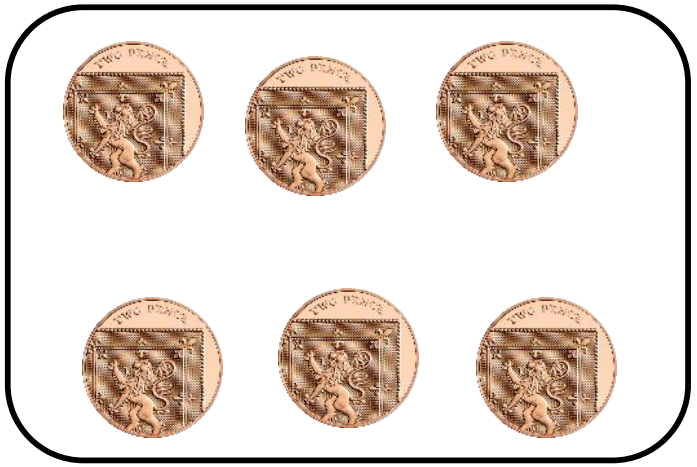

12 p

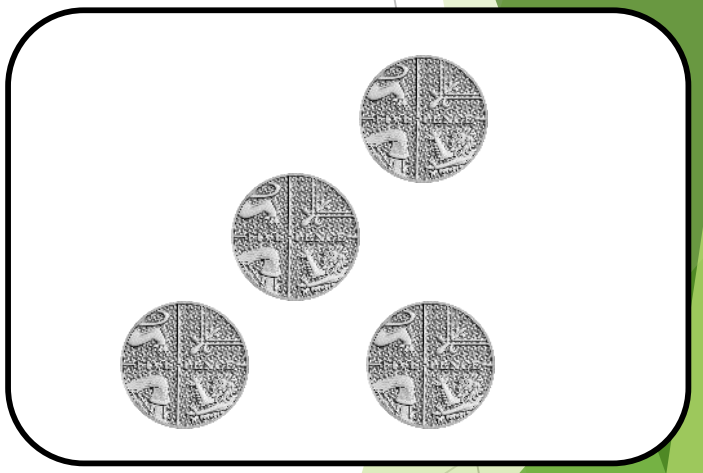

20 p

To be able to count using coins

Activity 5:

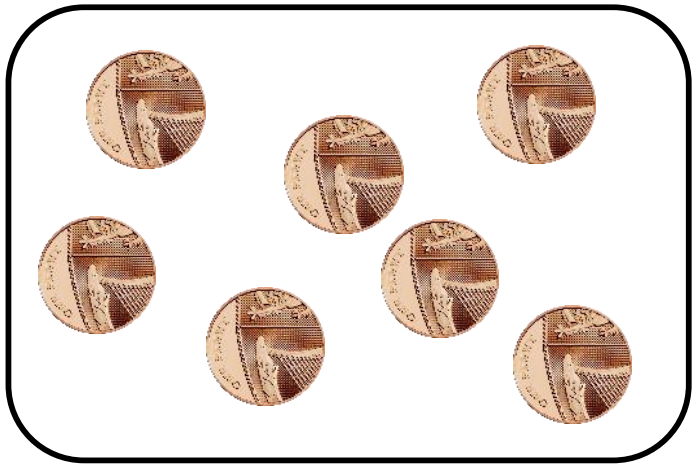

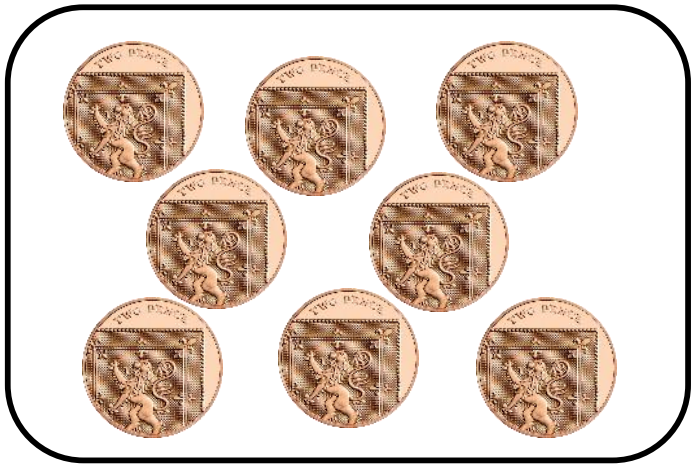

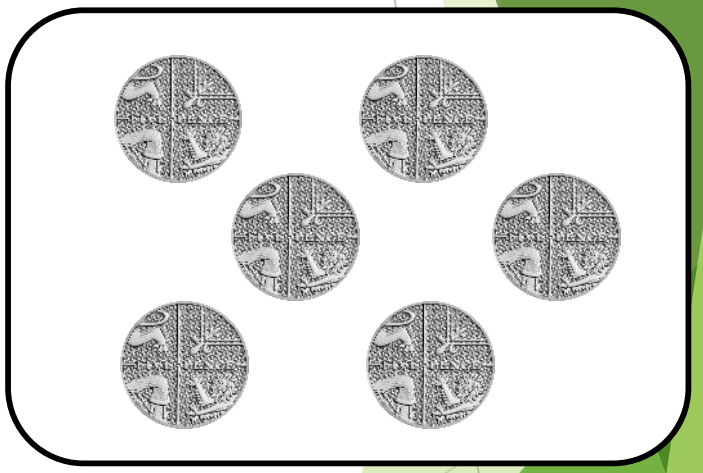

How much money is in each of the boxes below?

To be able to count using coins

Activity 5:

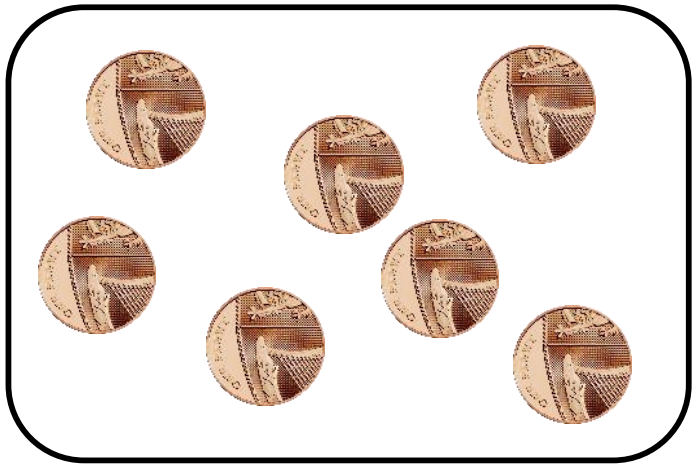

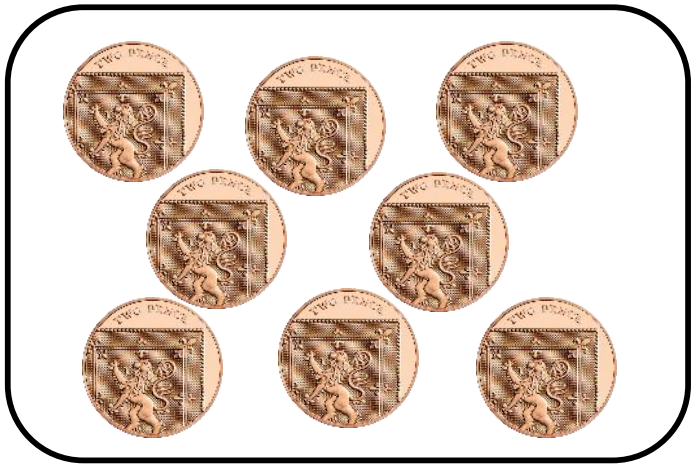

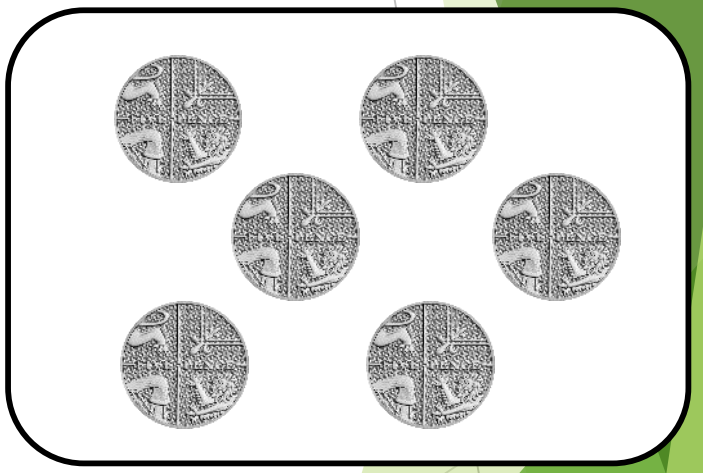

How much money is in each of the boxes below?

7 p

16 p

30 p

To be able to count using coins

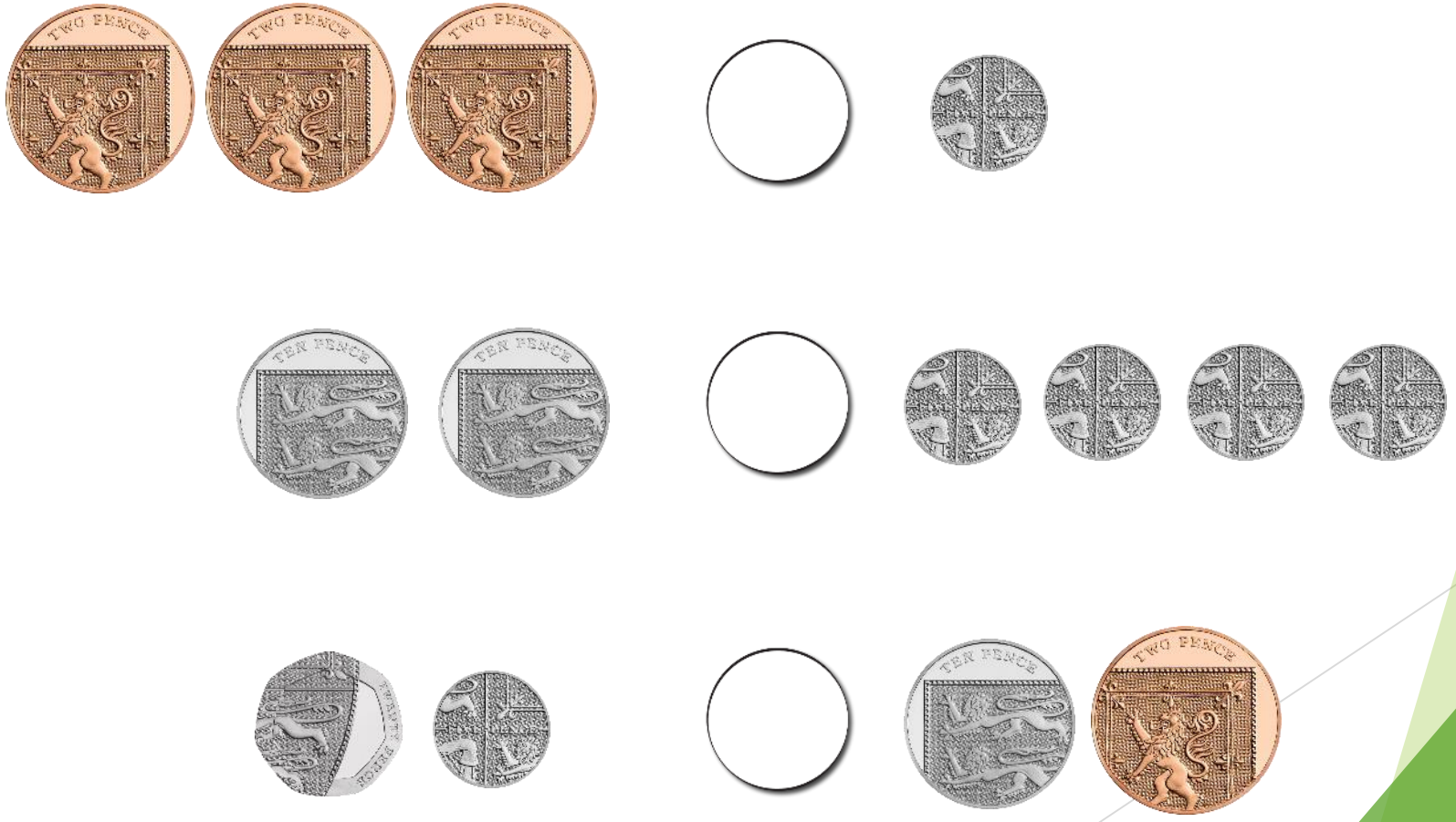

Talking Time:

Use the comparison symbols <, > and = to compare the sets of coins below.

To be able to count using coins

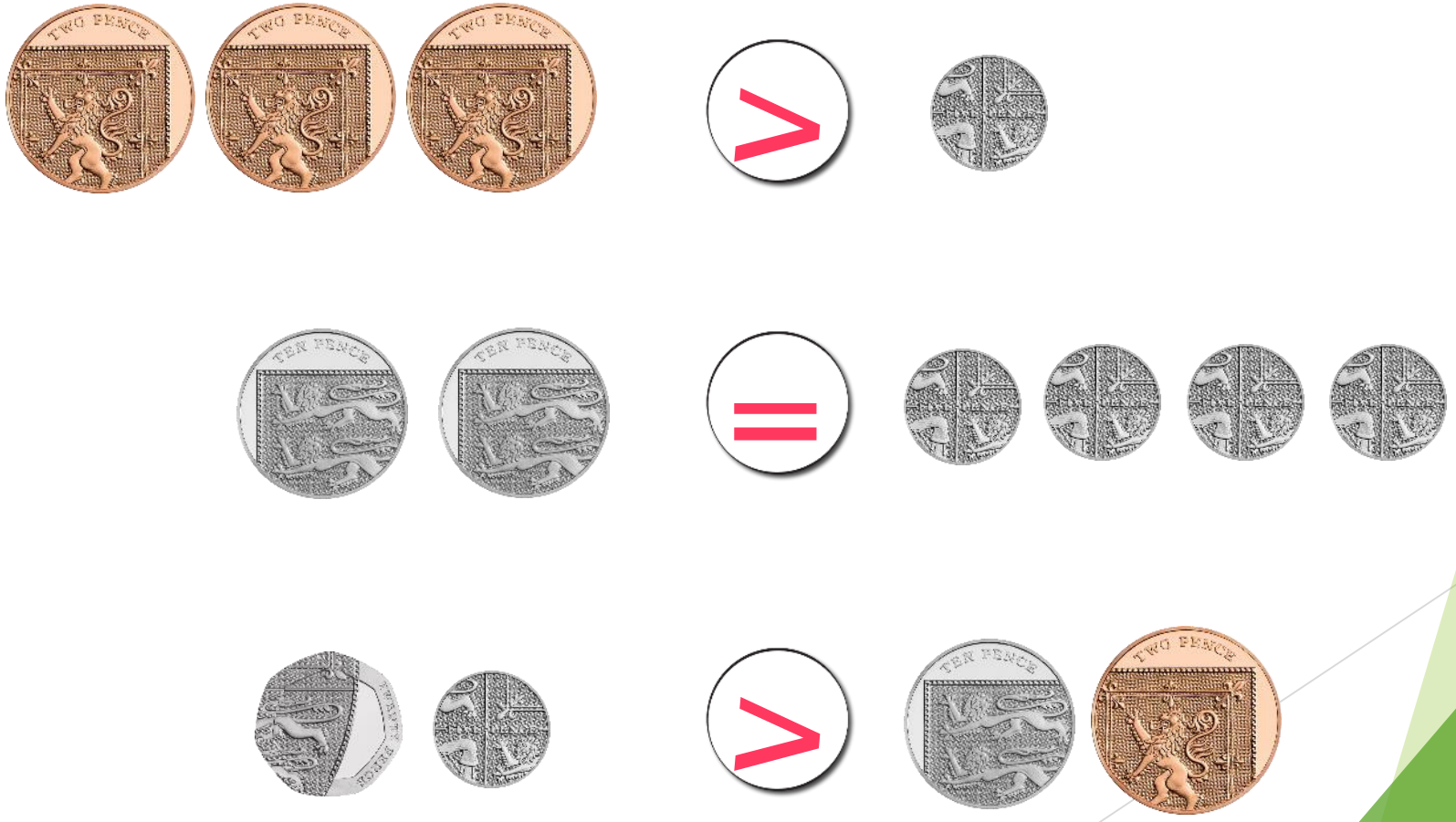

Talking Time:

Use the comparison symbols <, > and = to compare the sets of coins below.

To be able to count using coins

Activity 6:

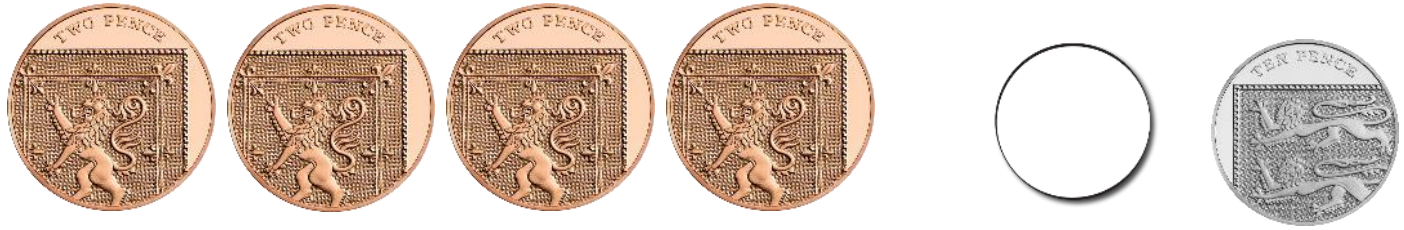

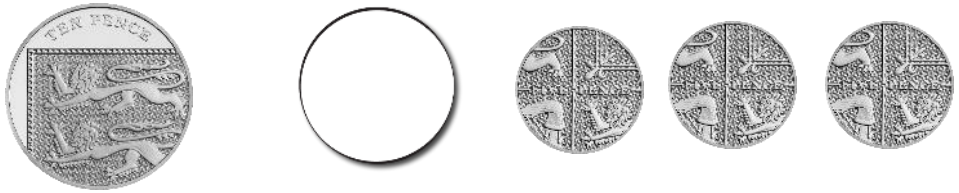

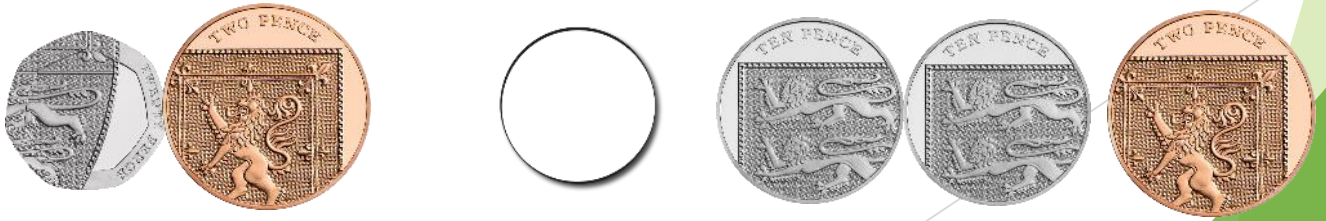

Use the comparison symbols <, > and = to compare the sets of coins below.

To be able to count using coins

Activity 6:

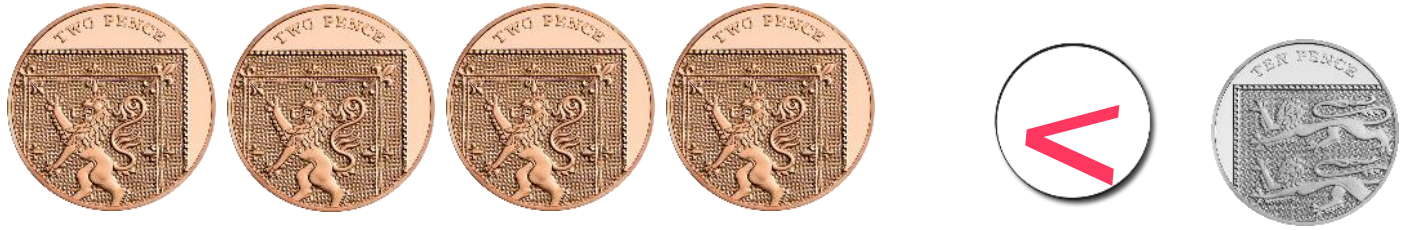

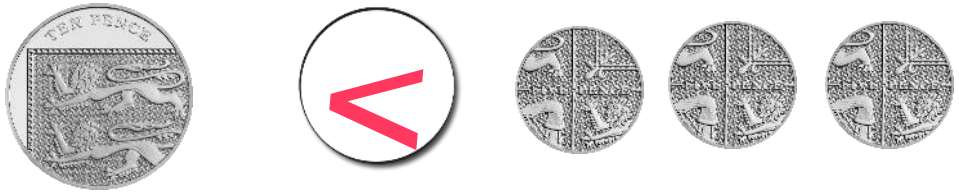

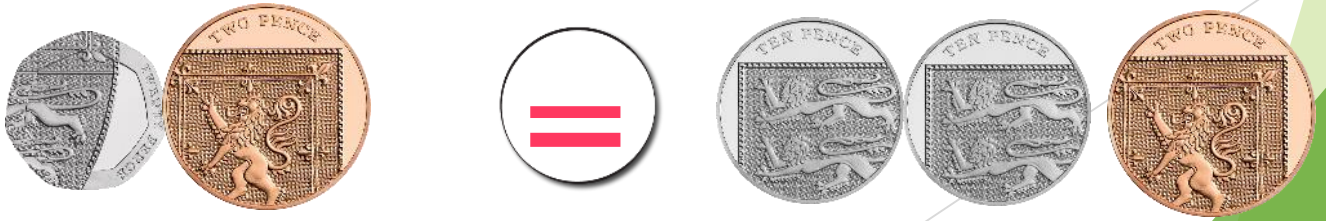

Use the comparison symbols <, > and = to compare the sets of coins below.

To be able to count using coins

Evaluation:

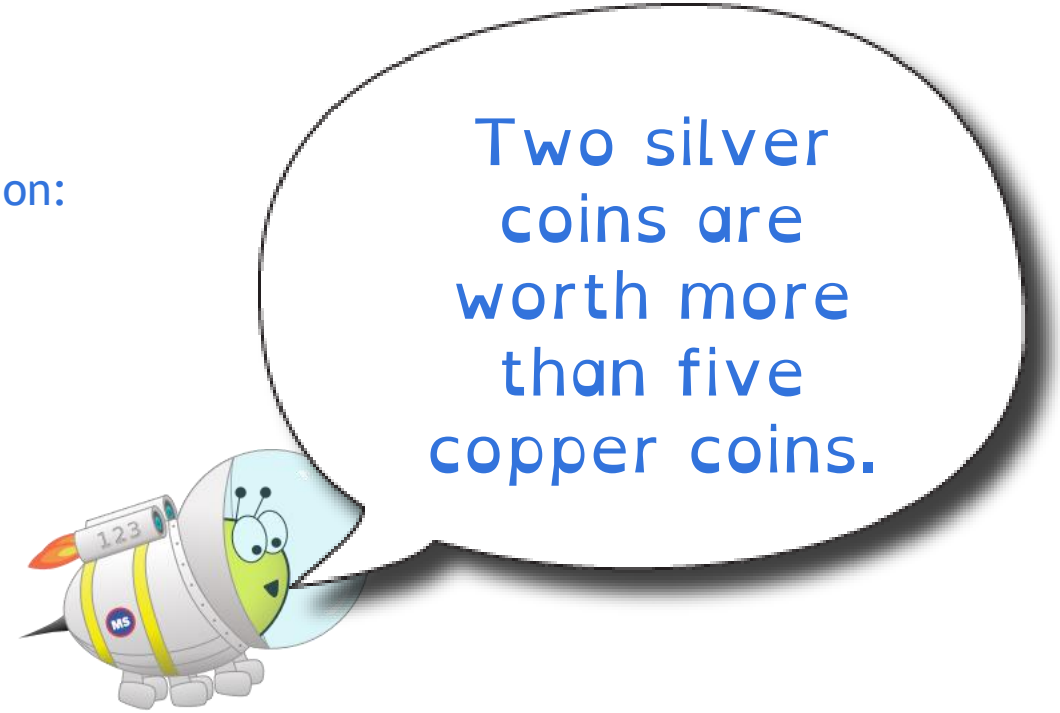

Is Astrobee's statement always, sometimes or never true?

Explain your answer.

To be able to count using coins

Evaluation:

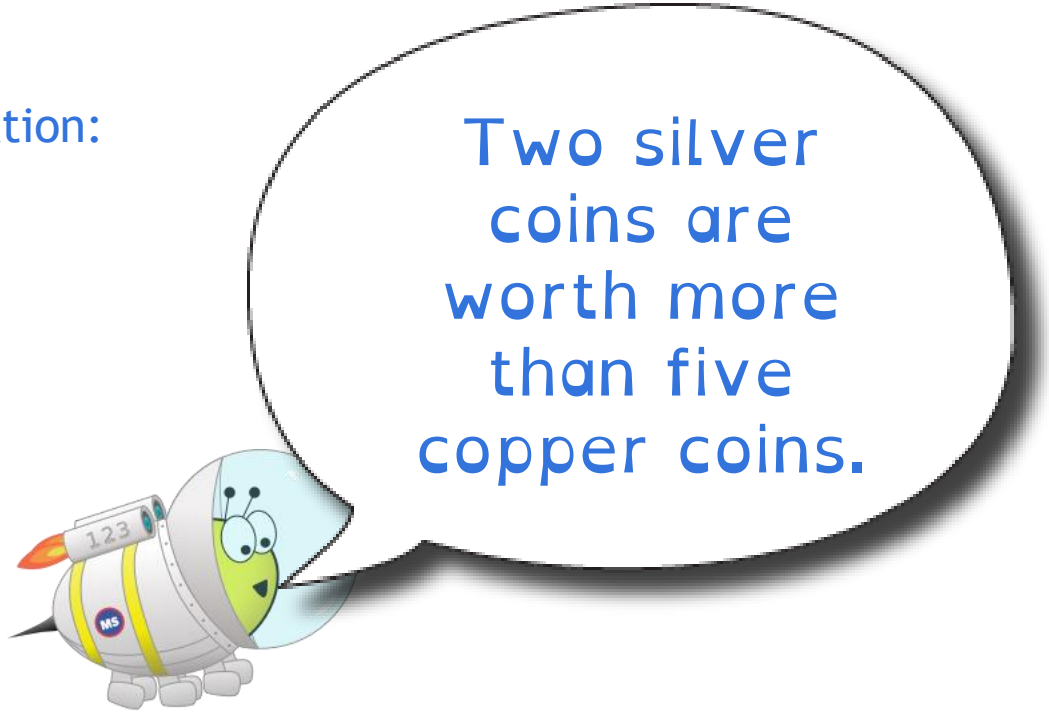

Astrobee's statement is only sometimes true. Although most sets of two silver coins are more than most sets of five copper coins, two 5 p coins are worth the same as five 2 p coins!