TIME – DAY 3

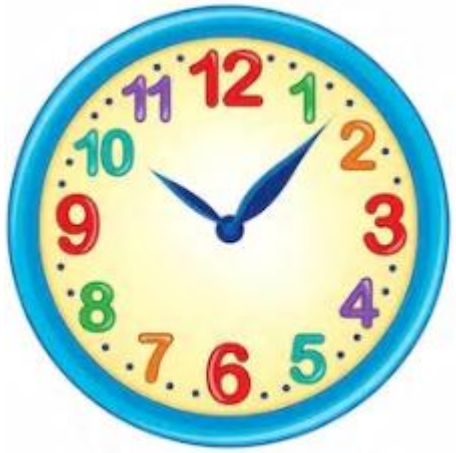

Analogue to digital – 12 hour

STARTER

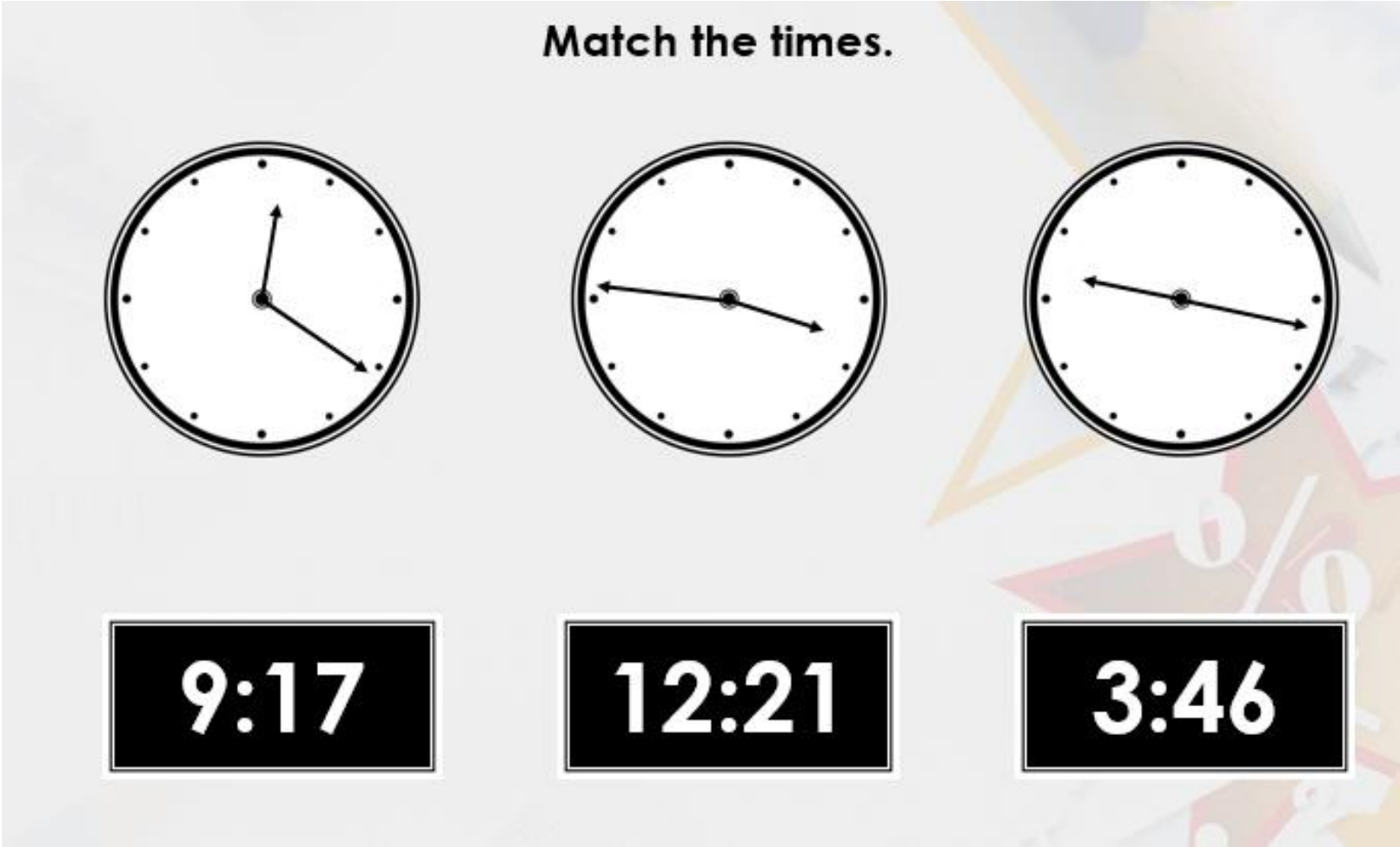

STARTER

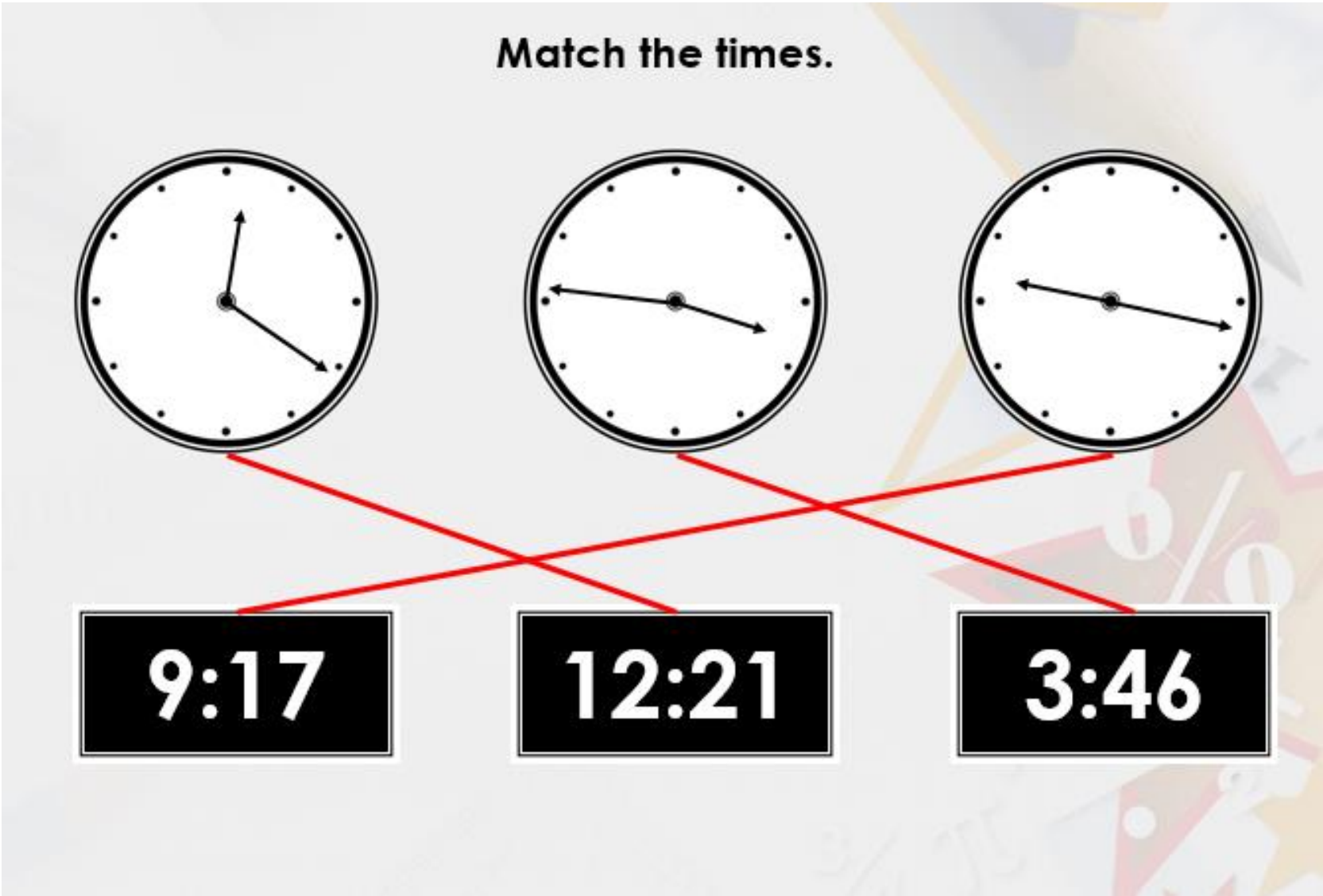

FLUENCY

Draw the hands on the clock face to represent the digital time.

12:19

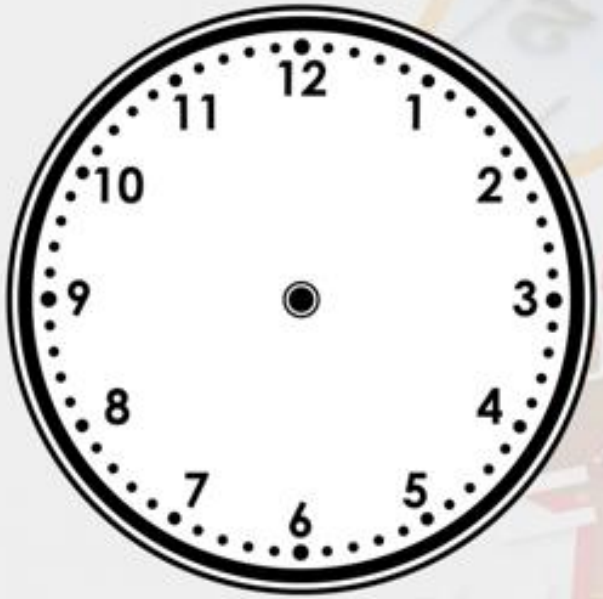

FLUENCY

Draw the hands on the clock face to represent the digital time.

12:19

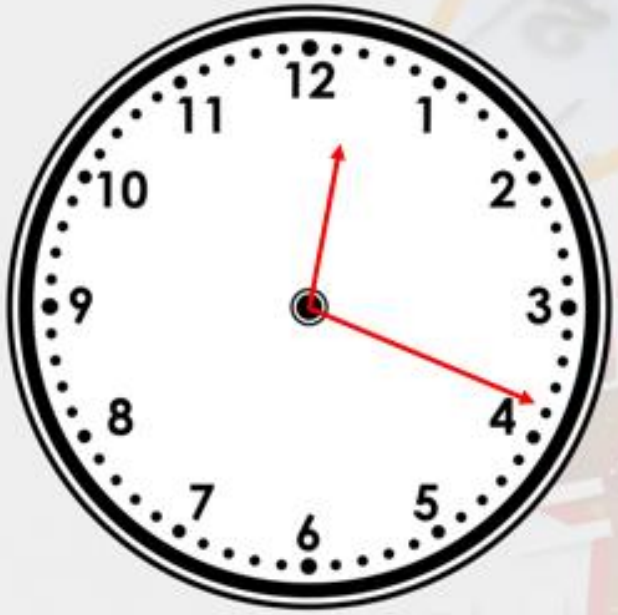

FLUENCY

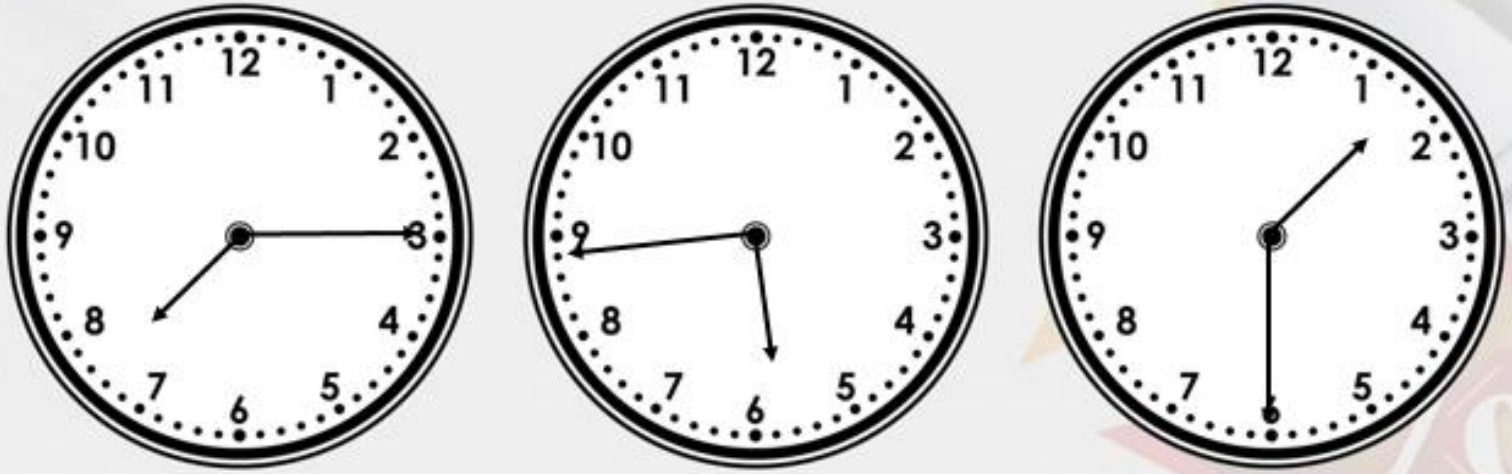

Convert these AM times to digital and order them from earliest to latest.

:

:

:

FLUENCY

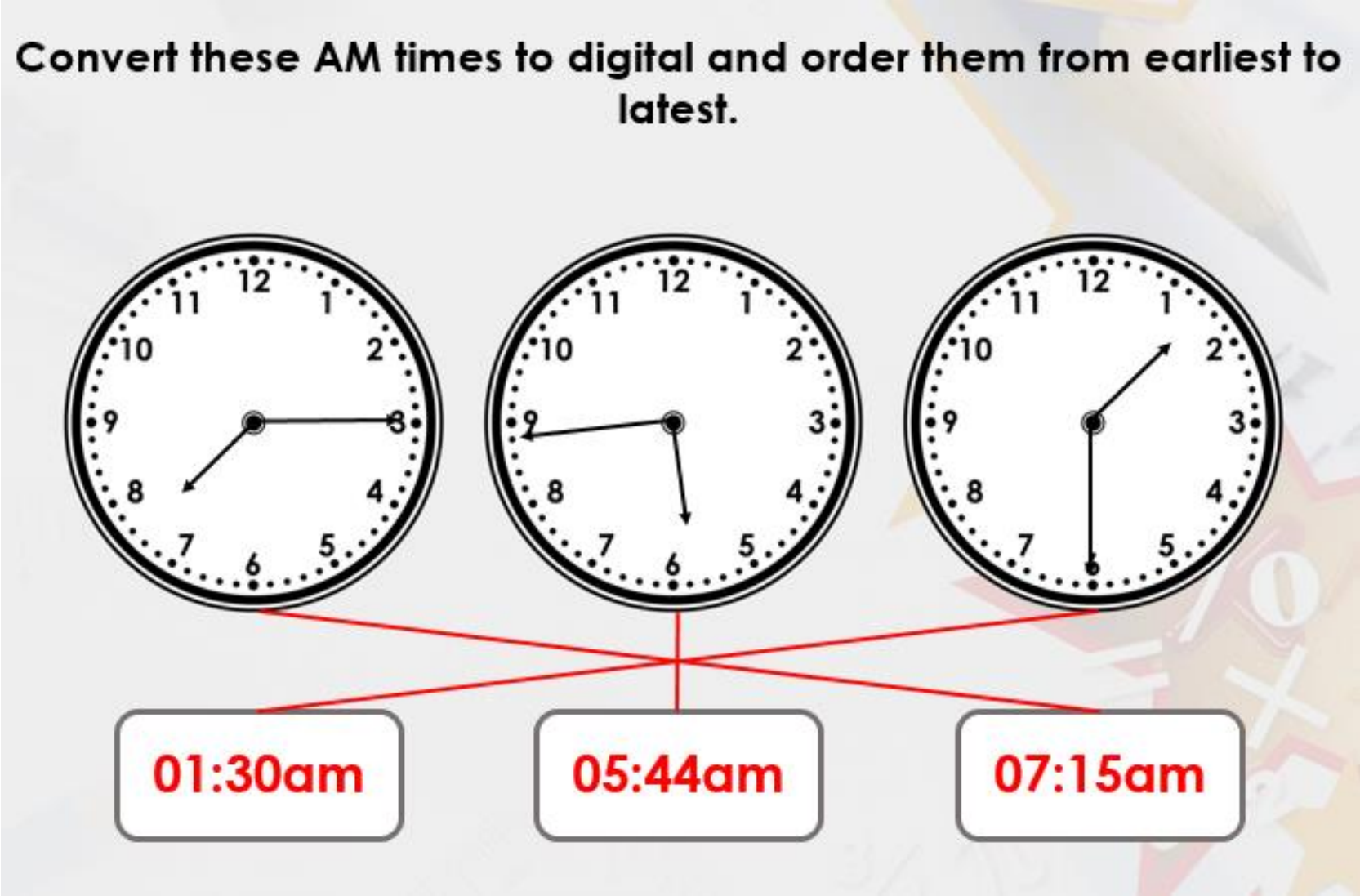
Convert these AM times to digital and order them from earliest to latest.
01:30am
05:44am
07:15am

REASONING

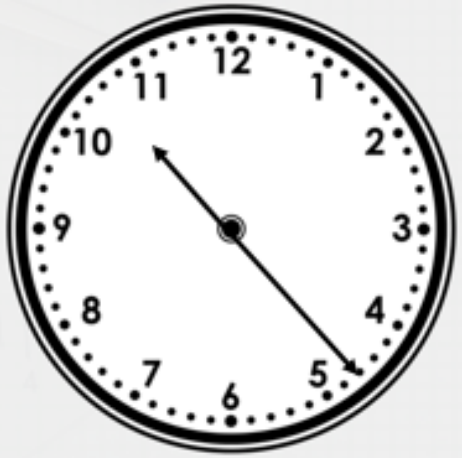

Grayson arrives at the dog show at the time shown on the analogue clock. He thinks he's on time to watch agility.

Event	Start Time
Agility	10:33am
Best in show	10:52am
Obedience	11:16am

Is he correct? Explain why.

REASONING

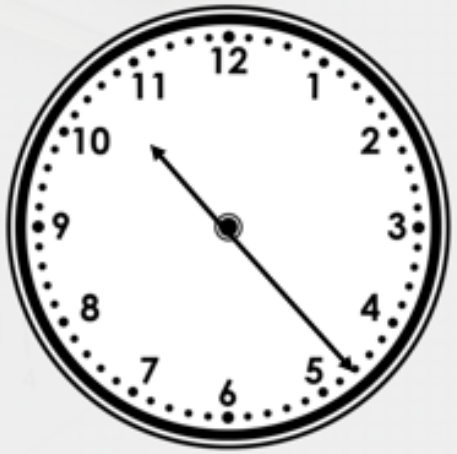

Grayson arrives at the dog show at the time shown on the analogue clock. He thinks he's on time to watch agility.

Event	Start Time
Agility	10:33am
Best in show	10:52am
Obedience	11:16am

Is he correct? Explain why.

Grayson is on time to watch the agility as he is 10 minutes early.

PROBLEM SOLVING

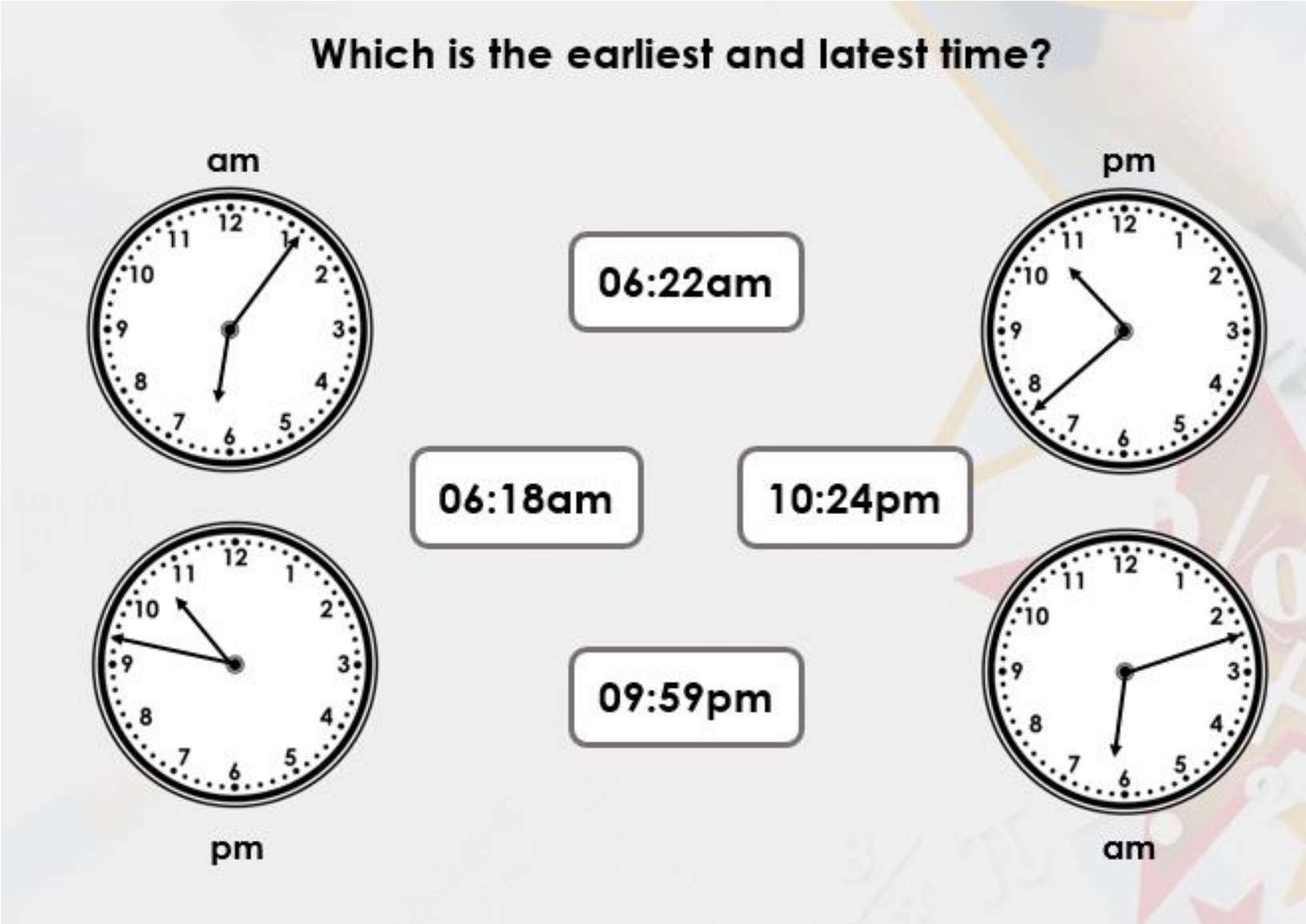

PROBLEM SOLVING

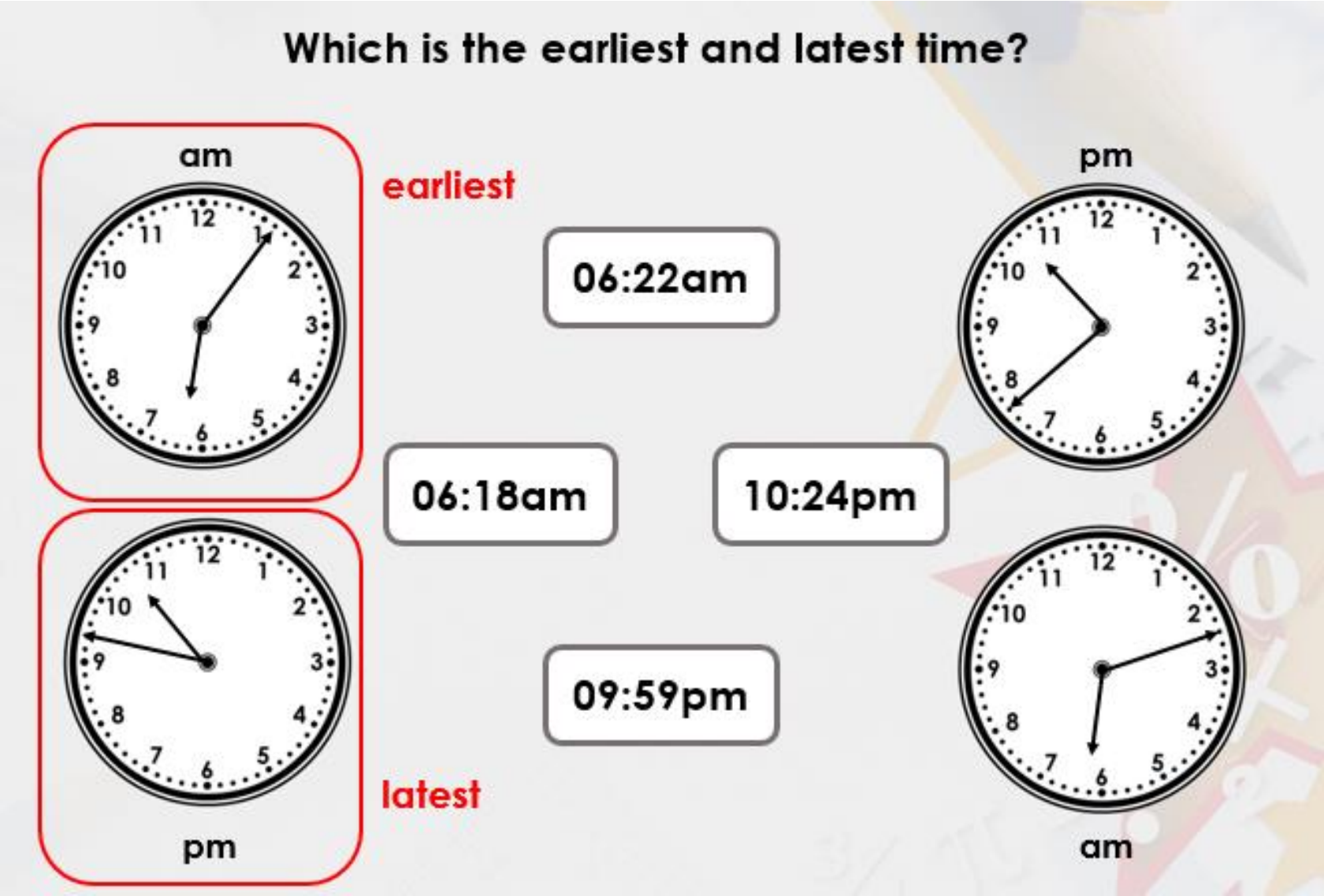

Reasoning and Problem Solving questions.

Choose between Grey, Green or Gold Group…

GREY GROUP

1a.

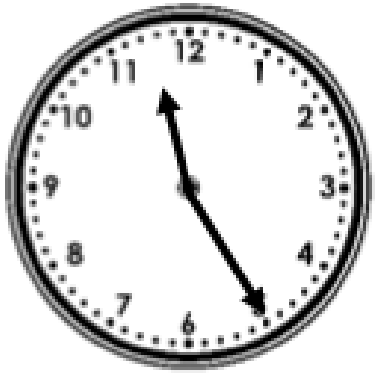

Carter arrives at the zoo at the time shown on the analogue clock. He thinks he's on time to watch the sealion show.

Event	Start Time
Petting zoo	10:45am
Lion feeding	11:10am
Sealion show	11:30am

Is he correct? Explain why.

3a.

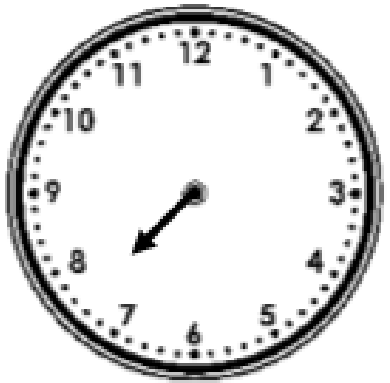

These clocks both show the same time. What could the missing minute hand and hour be?

:25

GREEN GROUP

4a.

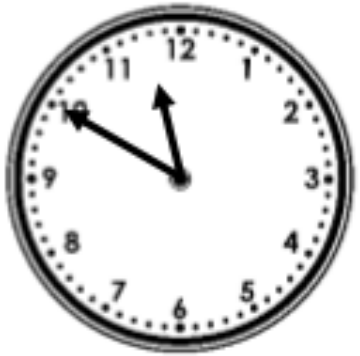

Ryan arrives at the cinema at the time shown on the analogue clock. He thinks he's on time to watch Space Wars.

Film	Start Time
Captain Britain	11:30am
Space Wars	11:46am
Spider Boy	12:07pm

Is he correct? Explain why.

6a.

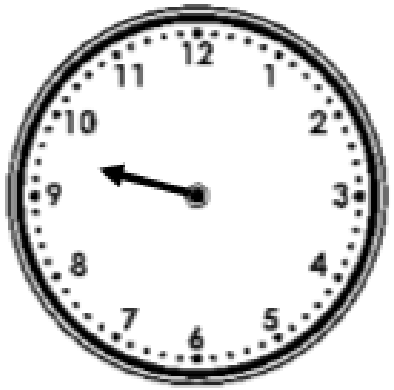

These clocks both show the same time. What could the missing minute hand and hour be?

:27

GOLD GROUP

7a.

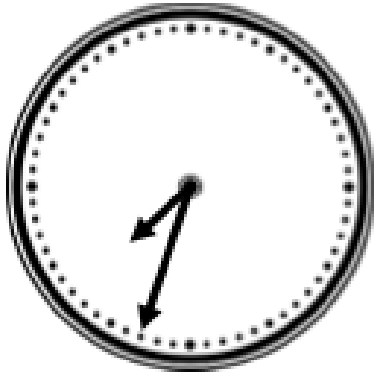

Louis arrives at the theatre at the time shown on the analogue clock. He thinks he's on time to watch the play.

Act	Start Time
Warm-up act	07:12pm
Play	07:28pm
Interval	08:47pm

Is he correct? Explain why.

9a.

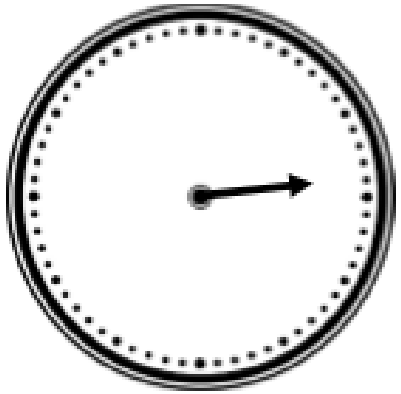

These clocks both show the same time. What could the missing minute hand and hour be?

:49