To be able to recognise notes

Success criteria:

- ✓ I can recognise notes and be able to give their value, also comparing notes of different values

To be able to recognise notes

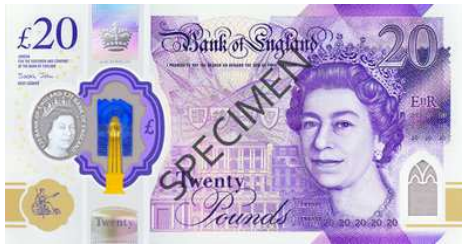

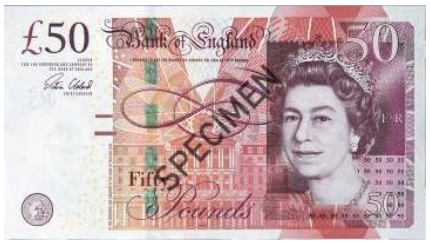

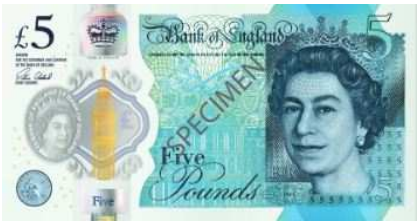

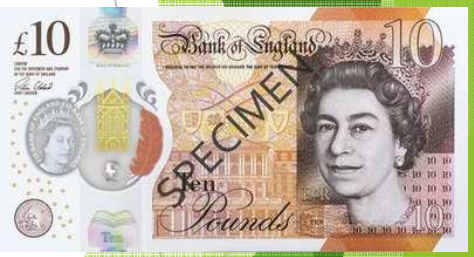

Starter:

Have you seen these before? Can you see their value?

To be able to recognise notes

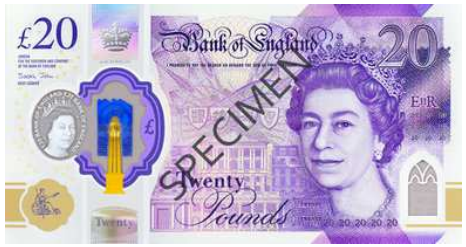

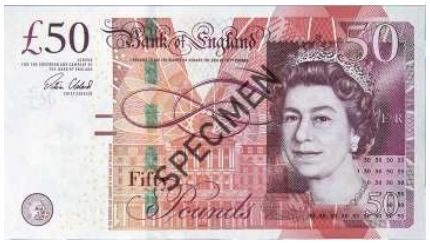

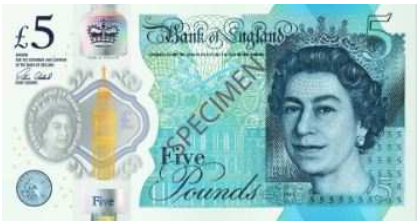

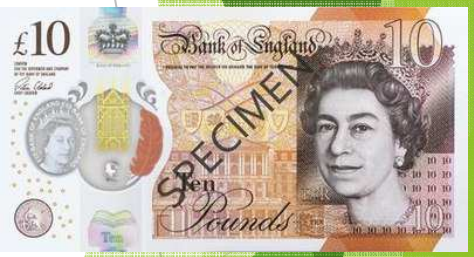

Talking Time:

Circle the £50 note.

To be able to recognise notes

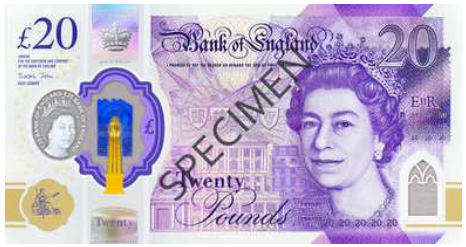

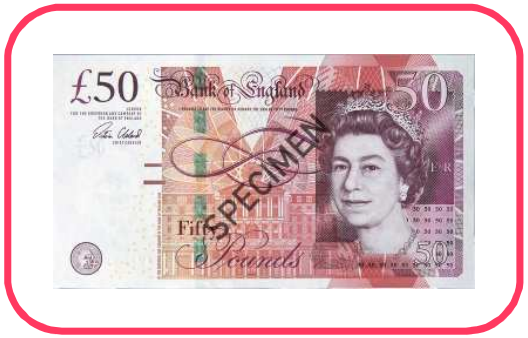

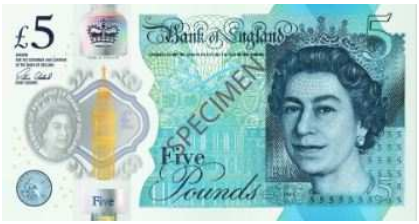

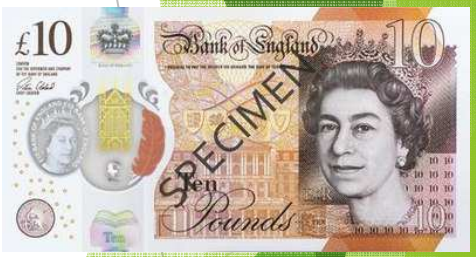

Talking Time:

Circle the £50 note.

To be able to recognise notes

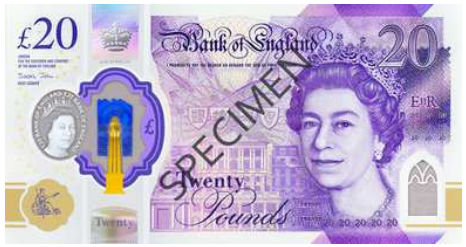

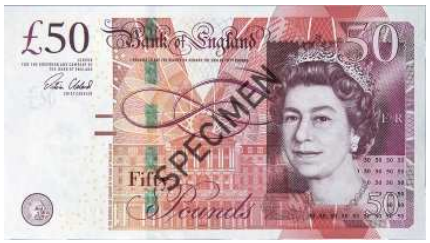

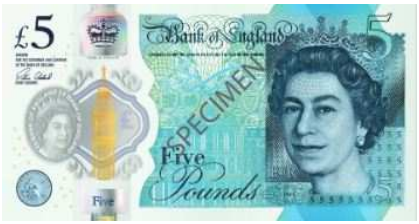

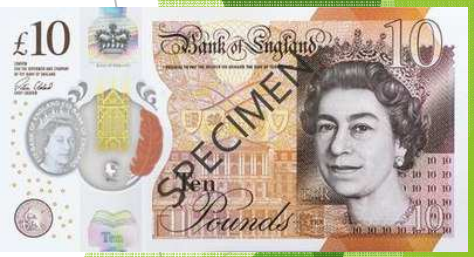

Talking Time:

Circle the £20 note.

To be able to recognise notes

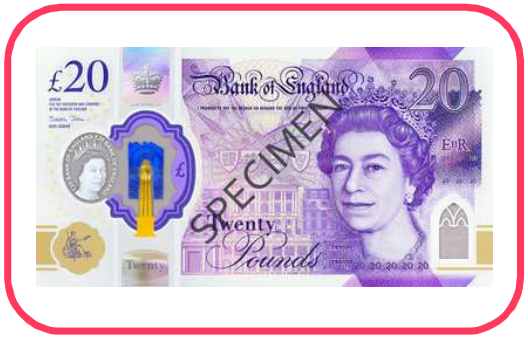

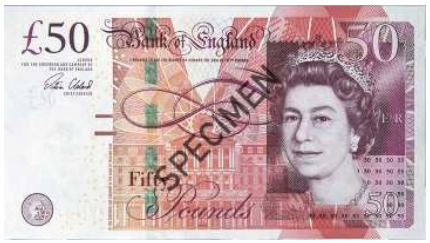

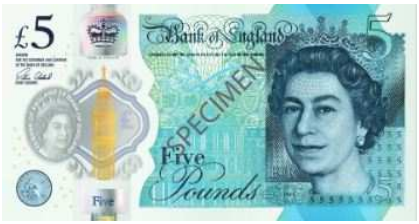

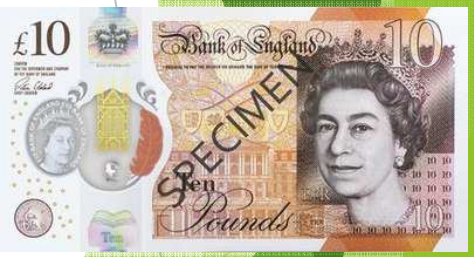

Talking Time:

Circle the £20 note.

To be able to recognise notes

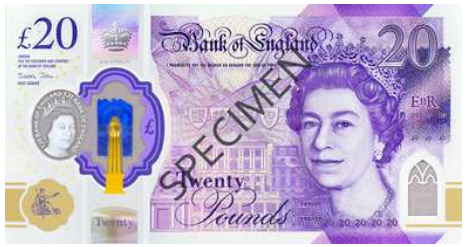

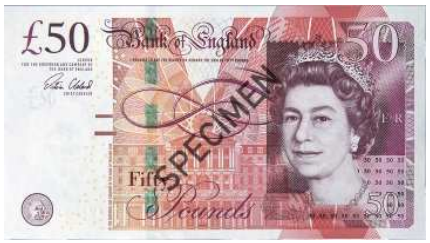

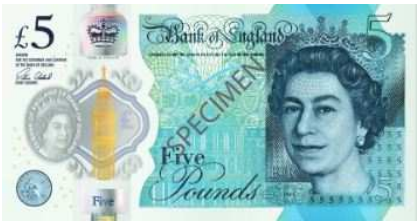

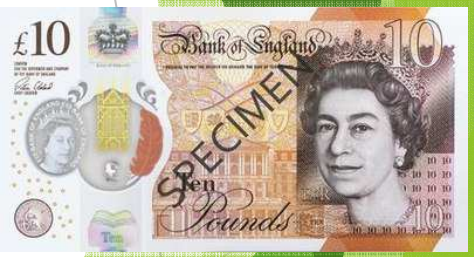

Talking Time:

Circle the £10 note.

To be able to recognise notes

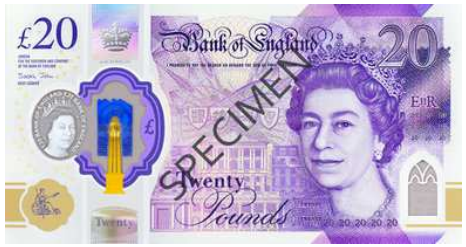

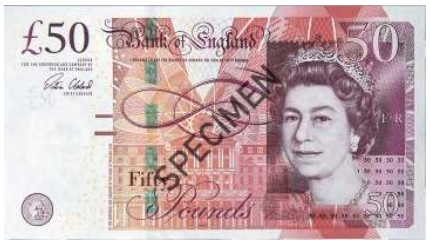

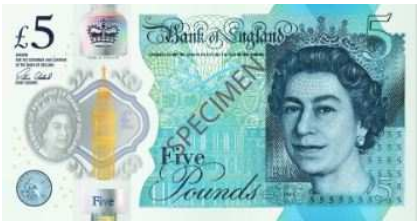

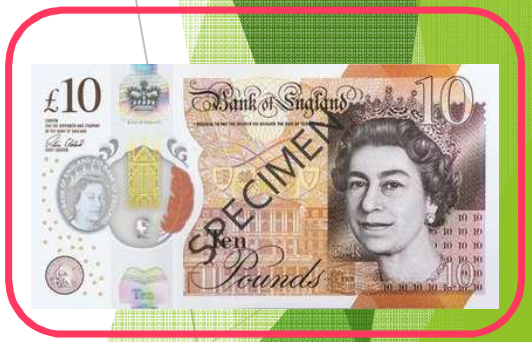

Talking Time:

Circle the £10 note.

To be able to recognise notes

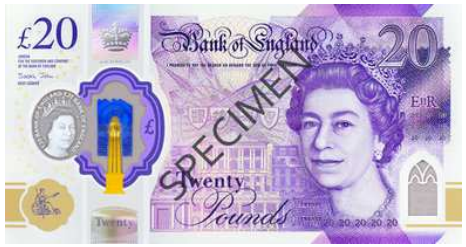

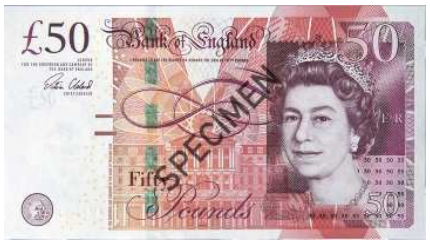

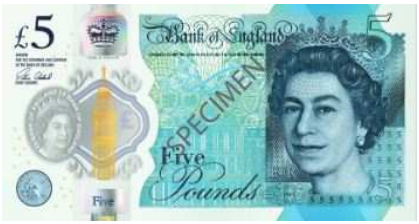

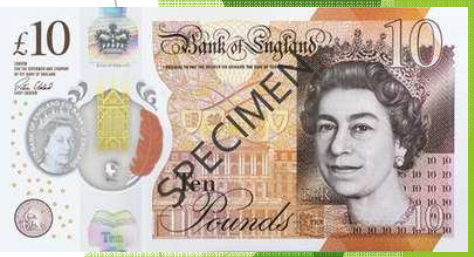

Talking Time:

Circle the £5 note.

To be able to recognise notes

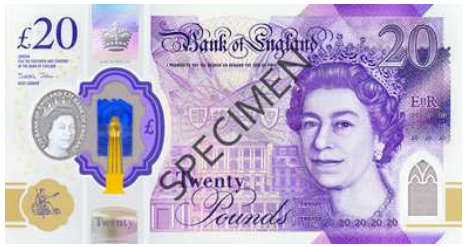

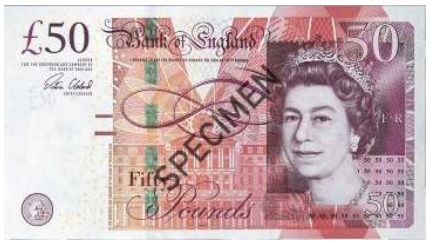

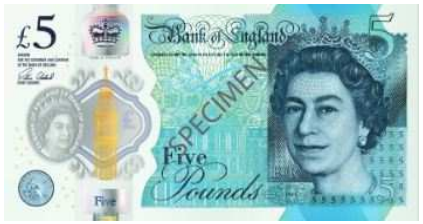

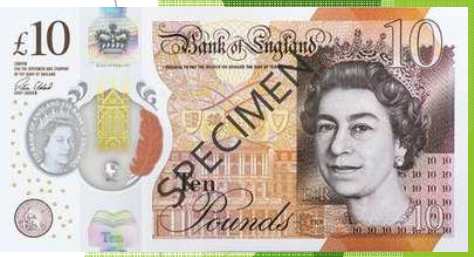

Talking Time:

Circle the £5 note.

To be able to recognise notes

Point and tell your grown up

Activity 1:

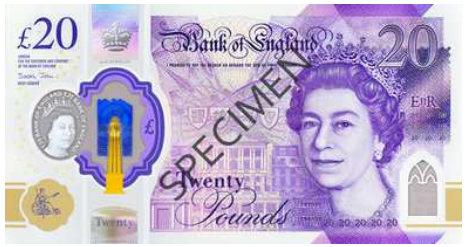

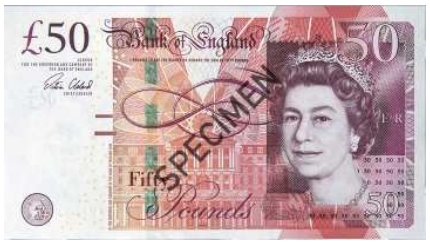

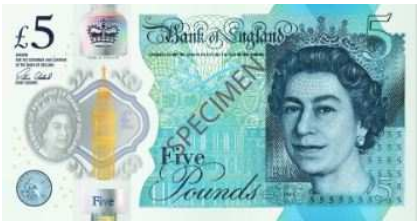

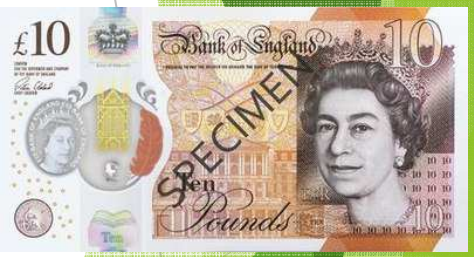

Match each note to its value.

£50

£20

£10

£5

To be able to recognise notes

Activity 1:

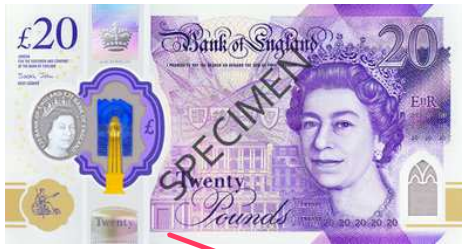

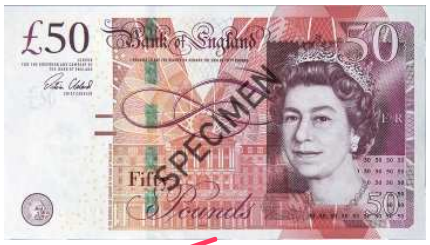

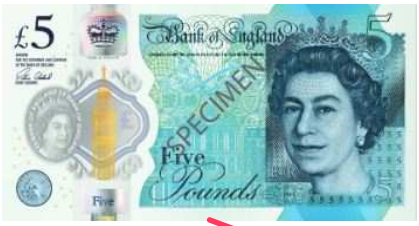

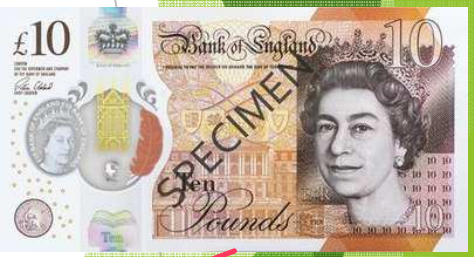

Match each note to its value.

£50 £20 £10 £5

To be able to recognise notes

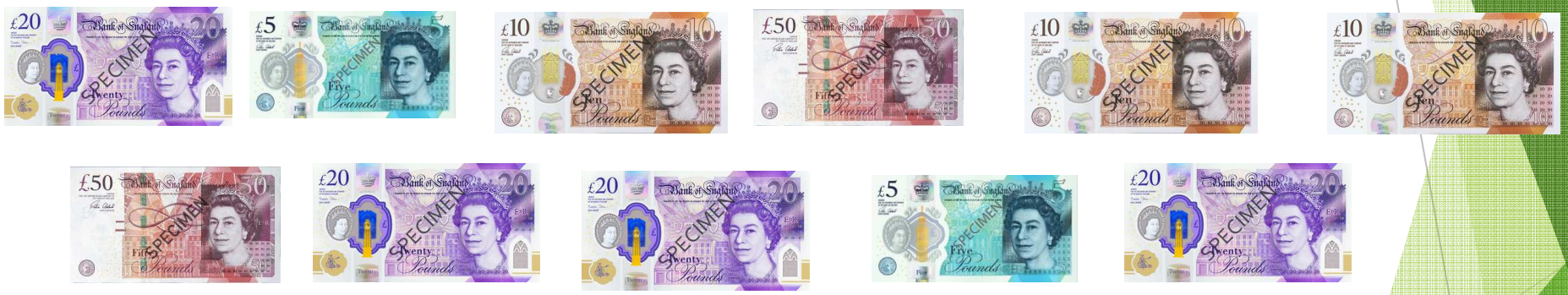

Talking Time:

Look at the set of notes, then complete the sentences below.

There are _____ £5 notes.

There are _____ £20 notes.

There are _____ £10 notes.

There are _____ £50 notes.

To be able to recognise notes

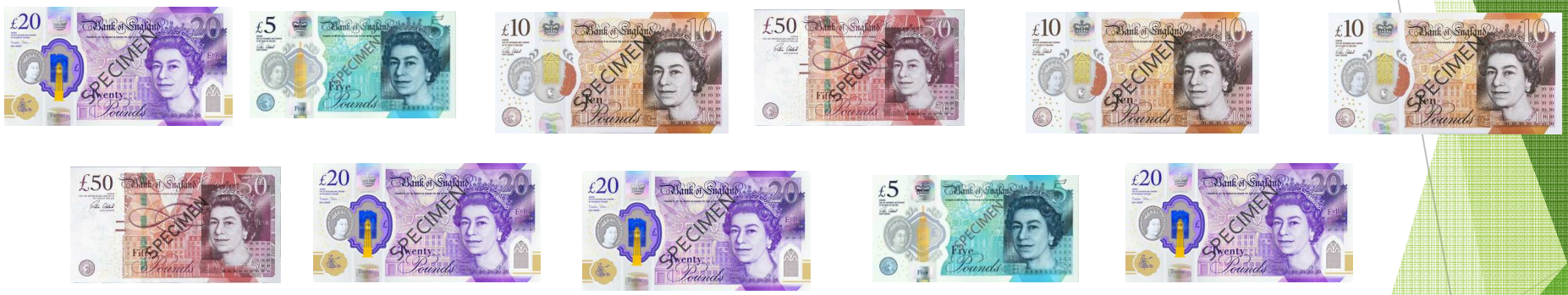

Talking Time:

Look at the set of notes, then complete the sentences below.

There are **two** £5 notes.

There are **four** £20 notes.

There are **three** £10 notes.

There are **two** £50 notes.

To be able to recognise notes

Activity 2:

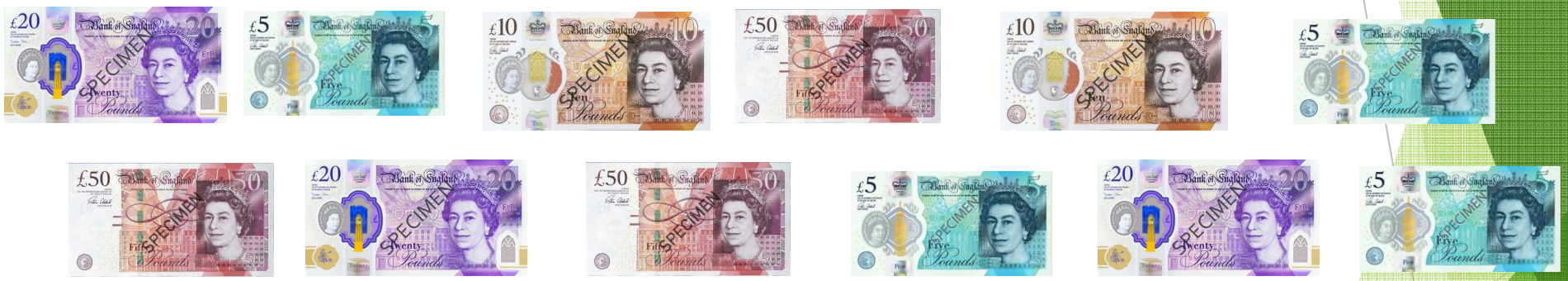

Look at the set of notes, then complete the sentences below.

There are _____ £5 notes.

There are _____ £20 notes.

There are _____ £10 notes.

There are _____ £50 notes.

To be able to recognise notes

Activity 2:

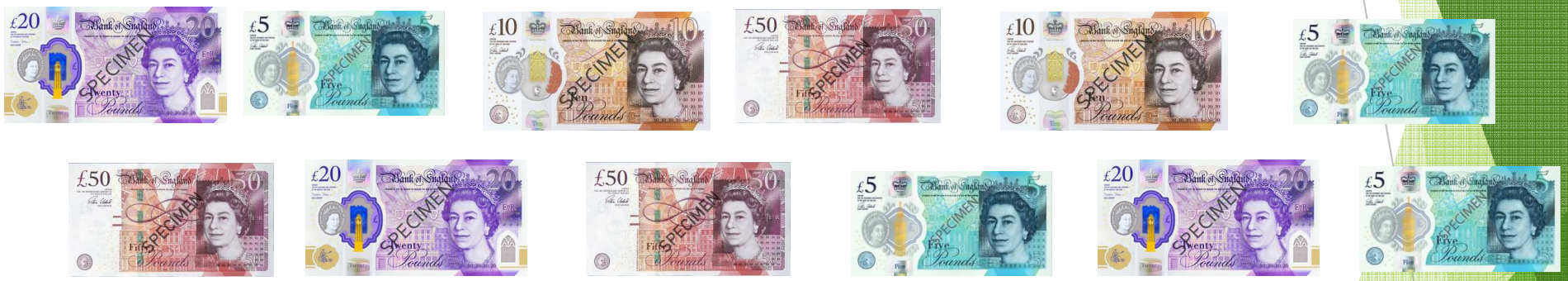

Look at the set of notes, then complete the sentences below.

There are four £5 notes.

There are three £20 notes.

There are two £10 notes.

There are three £50 notes.

To be able to recognise notes

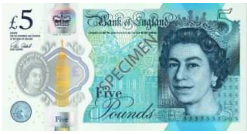

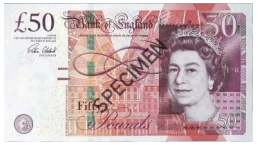

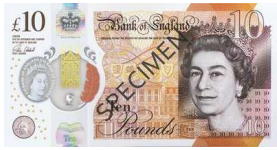

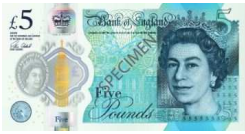

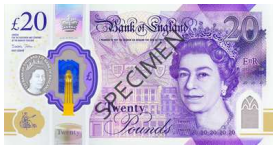

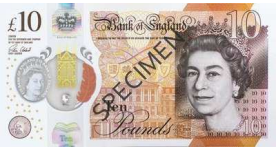

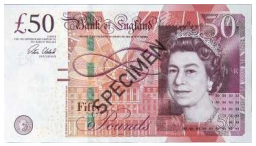

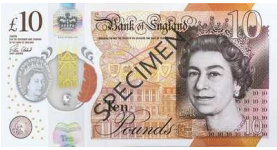

Talking Time:

Circle the note with the smaller value in each of the pairs of notes below.

To be able to recognise notes

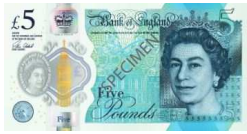

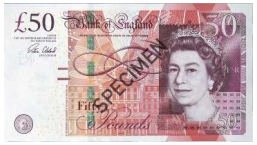

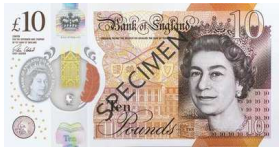

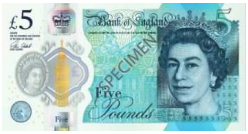

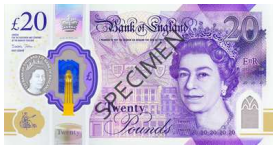

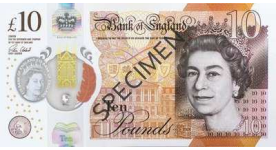

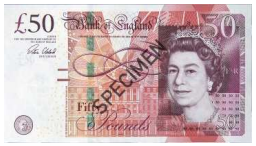

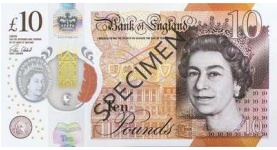

Talking Time:

Circle the note with the smaller value in each of the pairs of notes below.

To be able to recognise notes

Activity 3:

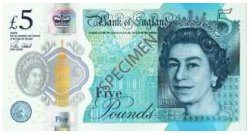

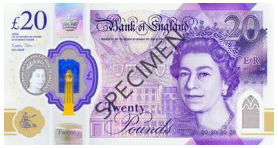

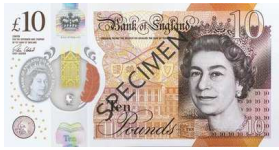

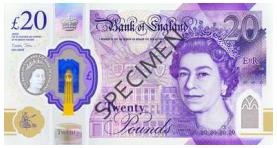

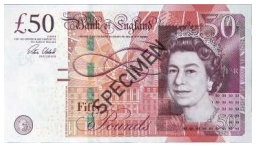

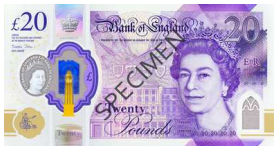

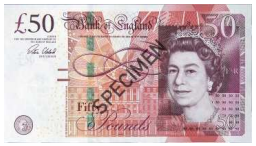

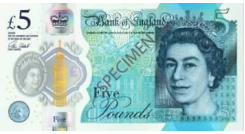

Circle the note with the smaller value in each of the pairs of notes below.

To be able to recognise notes

Activity 3:

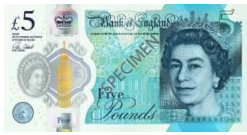

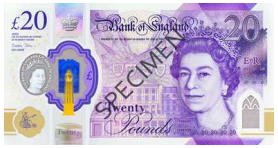

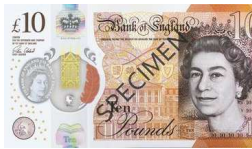

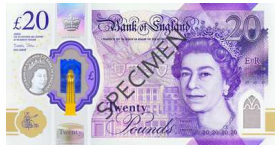

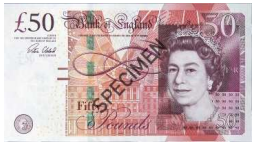

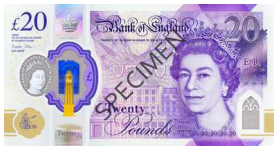

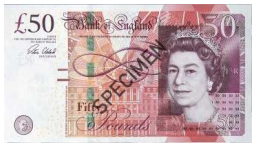

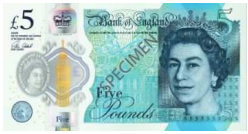

Circle the note with the smaller value in each of the pairs of notes below.

To be able to recognise notes

Remember
< means less than
> Means more than

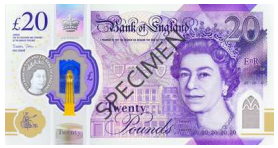

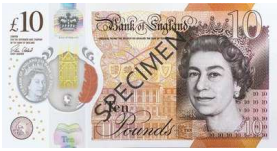

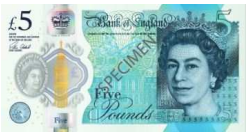

Talking Time:

Use the comparison symbols <, > and = to compare the notes and values below.

five pounds

ten pounds

fifty pounds

To be able to recognise notes

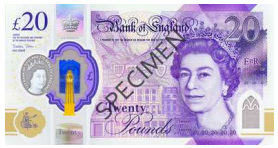

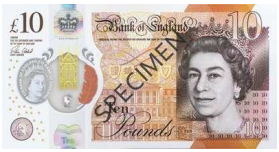

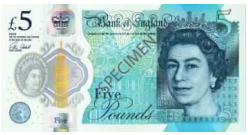

Talking Time:

Use the comparison symbols <, > and = to compare the notes and values below.

>

five pounds

ten pounds

=

<

fifty pounds

To be able to recognise notes

Activity 4:

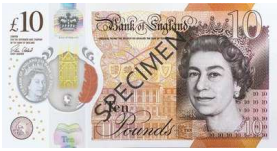

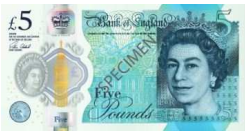

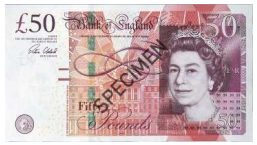

Use the comparison symbols <, > and = to compare the notes and values below.

twenty pounds

ten pounds

fifty pounds

To be able to recognise notes

Activity 4:

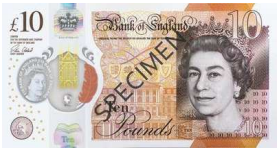

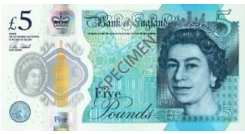

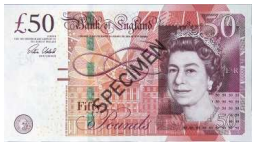

Use the comparison symbols <, > and = to compare the notes and values below.

<

twenty pounds

ten pounds

>

=

fifty pounds

To be able to recognise notes

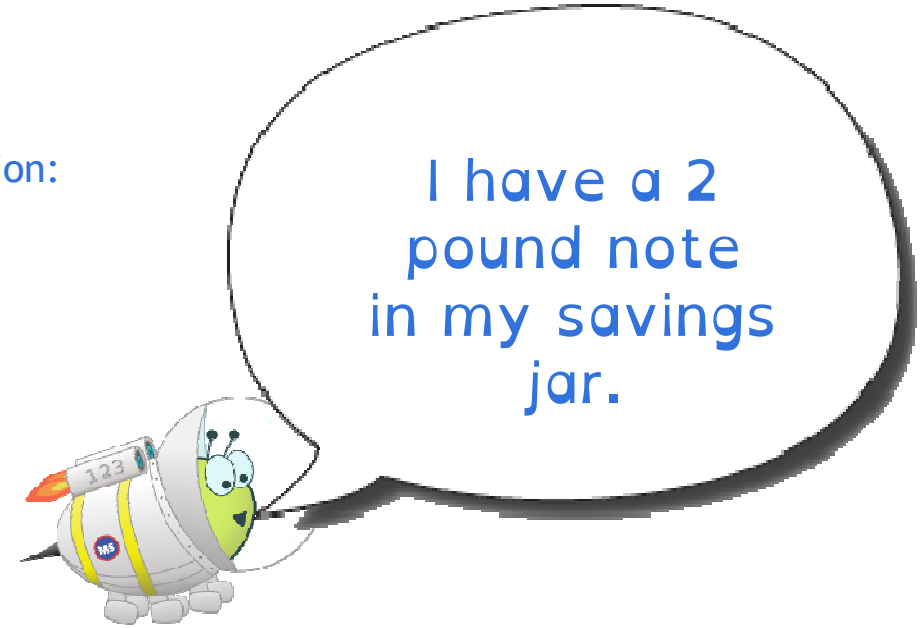

Evaluation:

Do you agree?

Explain your answer.

To be able to recognise notes

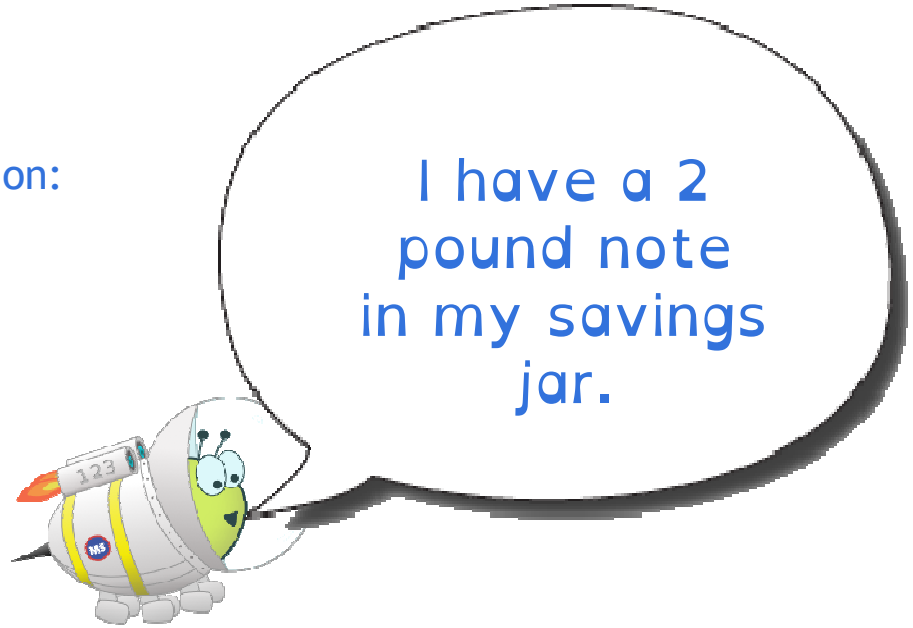

Evaluation:

No, I do not agree. We have £2 coins, but not £2 notes.

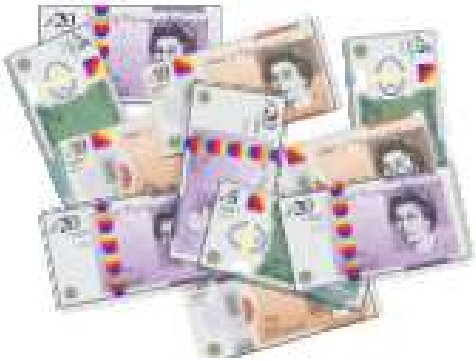

How many of each note can you see?

There are _____ 5 pound notes.
There are _____ 10 pound notes.
There are _____ 20 pound notes.

Fill in the blanks.

One 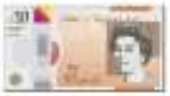 = ☐ 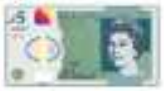

One 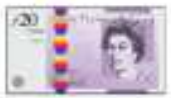 = ☐ 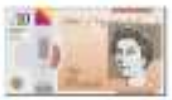