Dear Parents/Carers,
This powerpoint takes the children through the learning sequence. If possible please talk through the slides with your child and check their understanding. The slides start at a basic level to re-cap previous learning.

Time

21.4.20

23.4.20

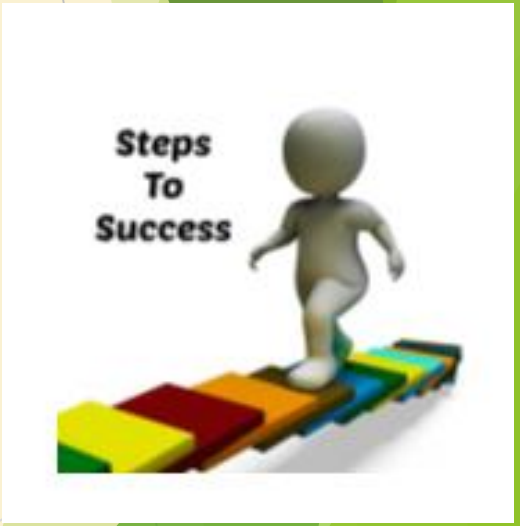

LO: I can tell the time to the minute

Starter

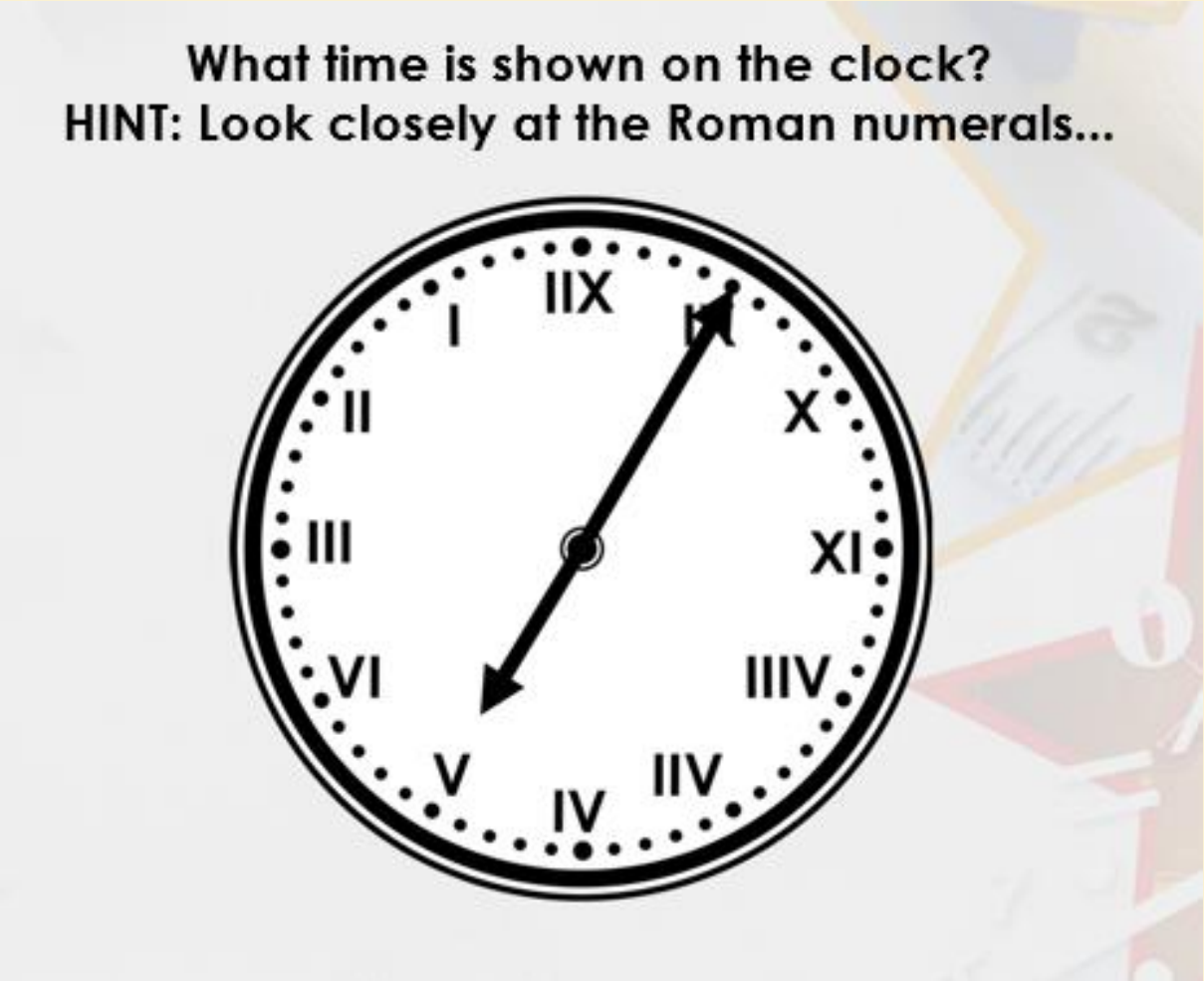

Something is wrong…

Use the additional resource about roman numerals to help.

Starter - answer

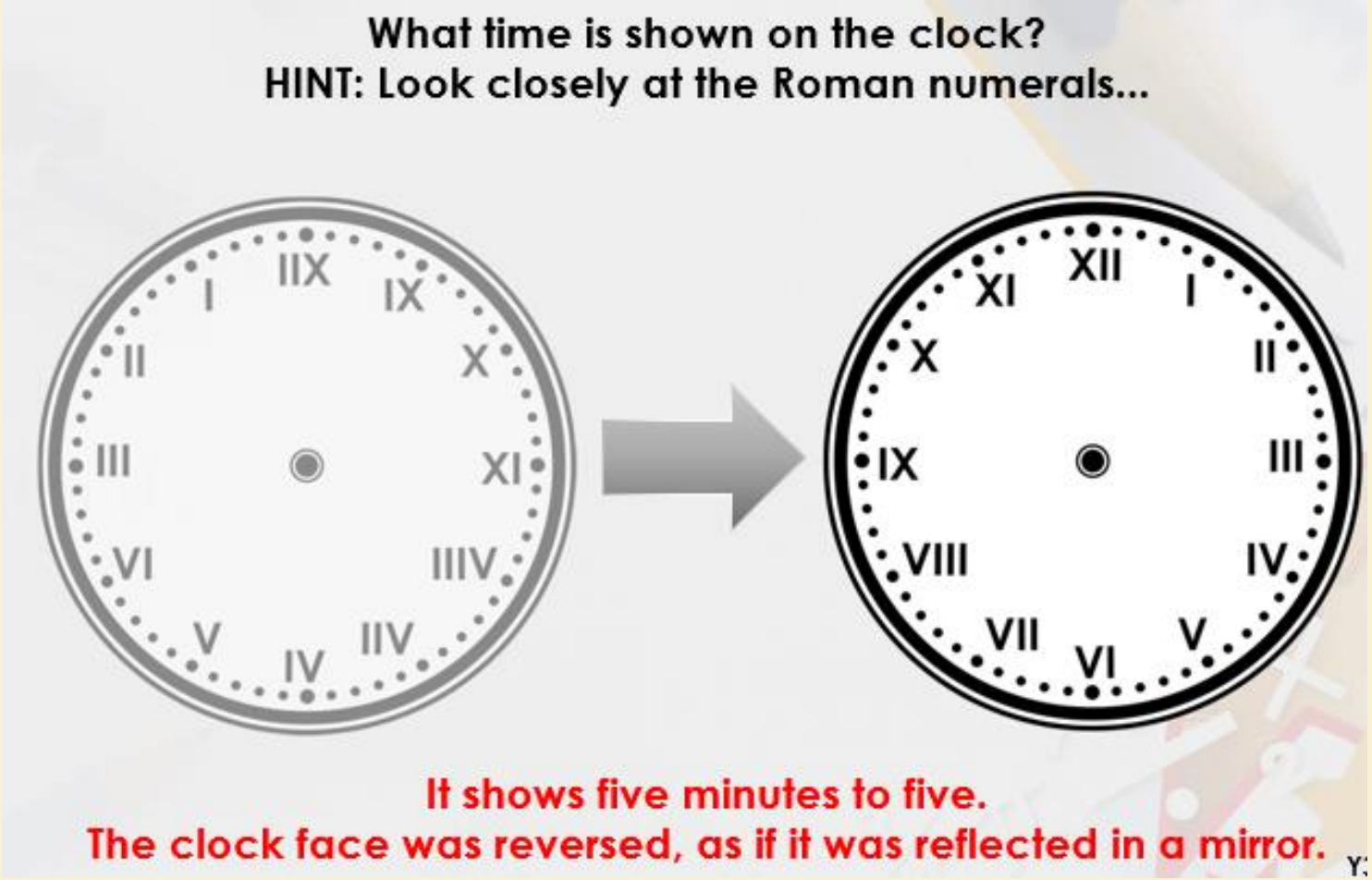

Descriptive Teaching

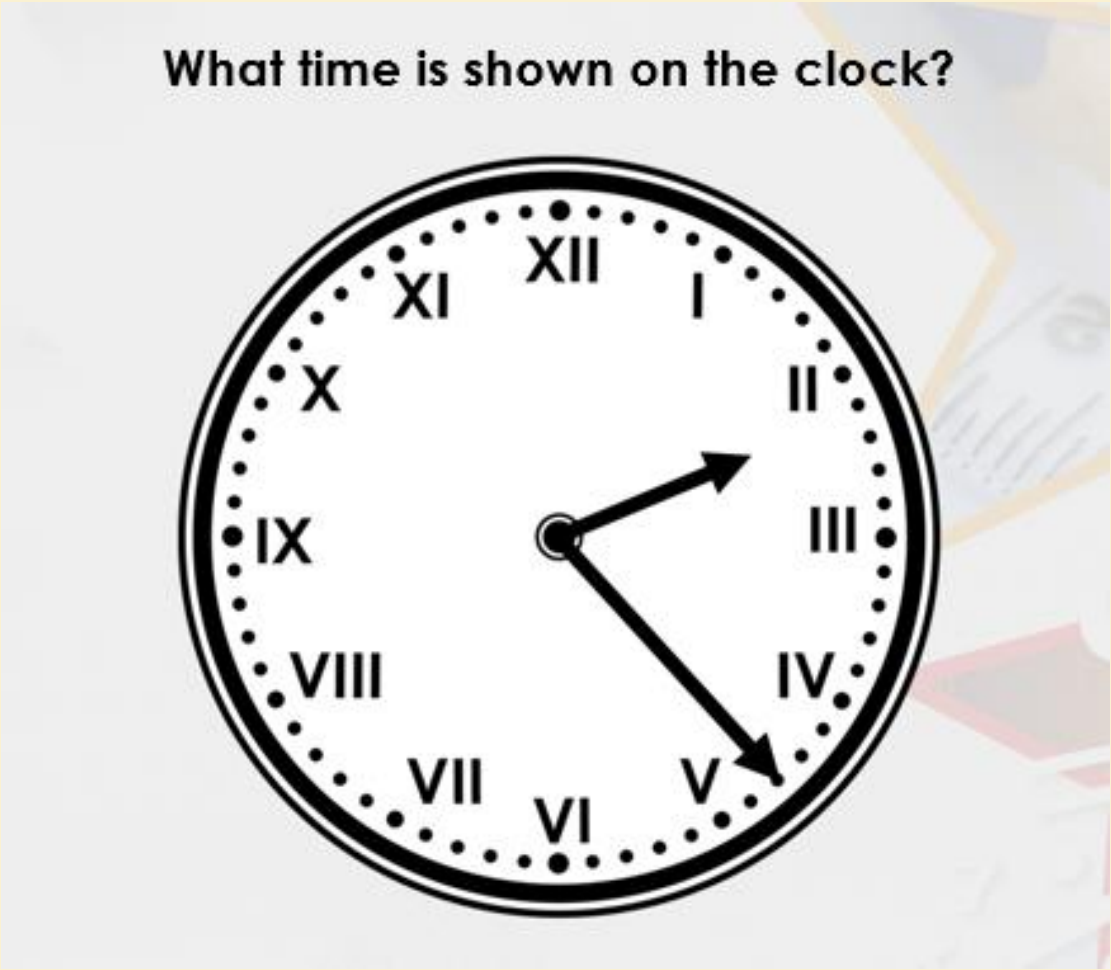

Look at where the minute and hour hands are.

Tell an adult the time.

Descriptive Teaching - Answer

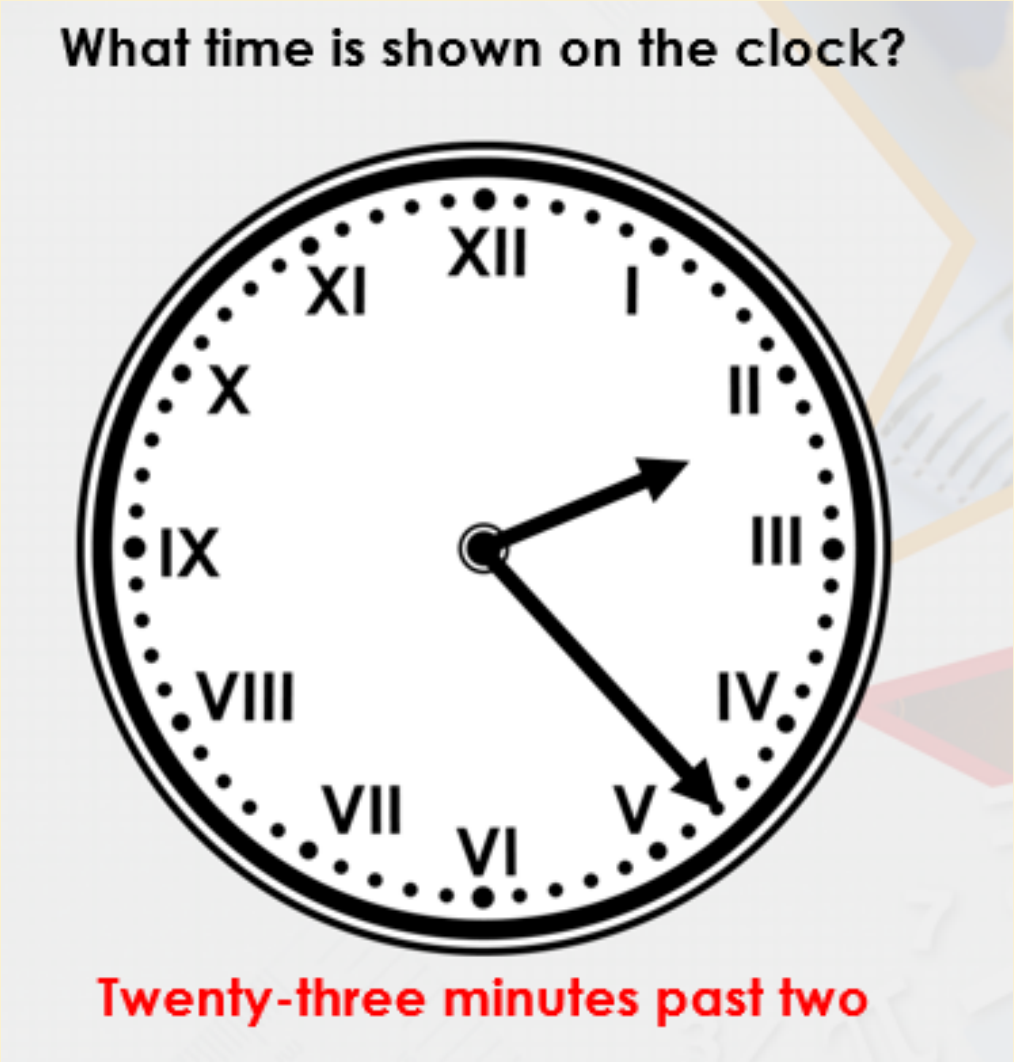

Descriptive Doing

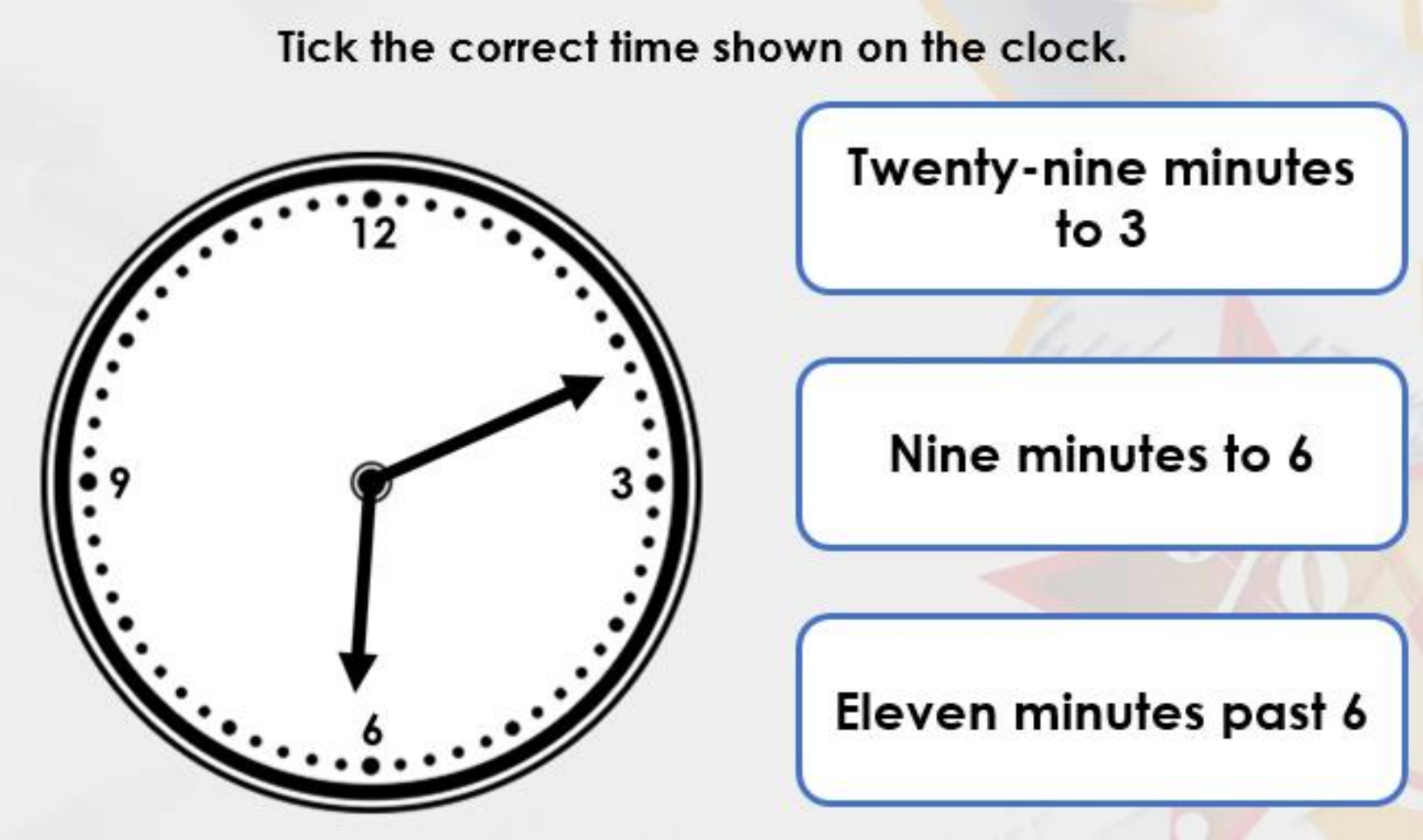

Tell an adult the time. Use the dots to help you count the minutes.

Descriptive Doing - Answer

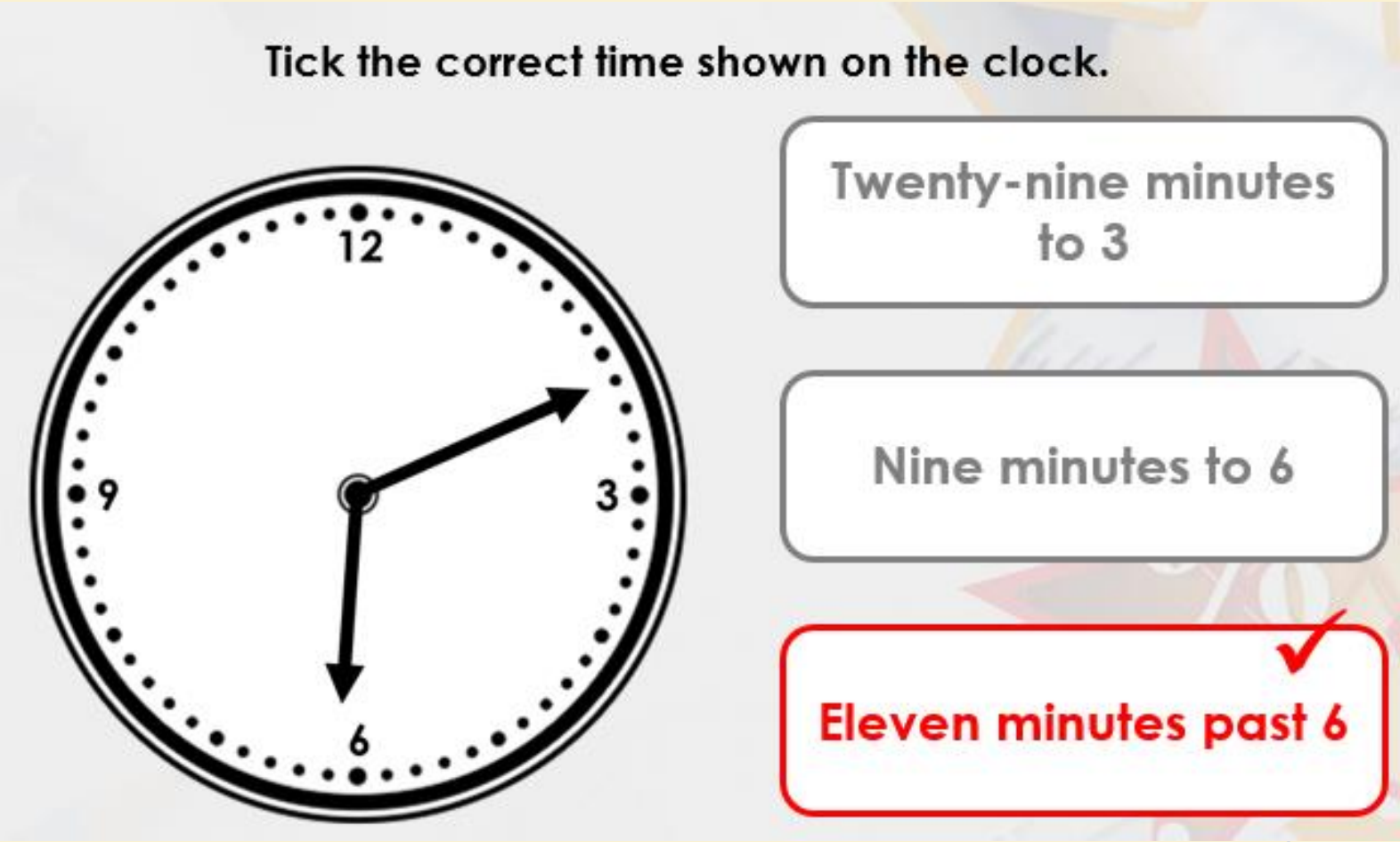

Reflective Teaching

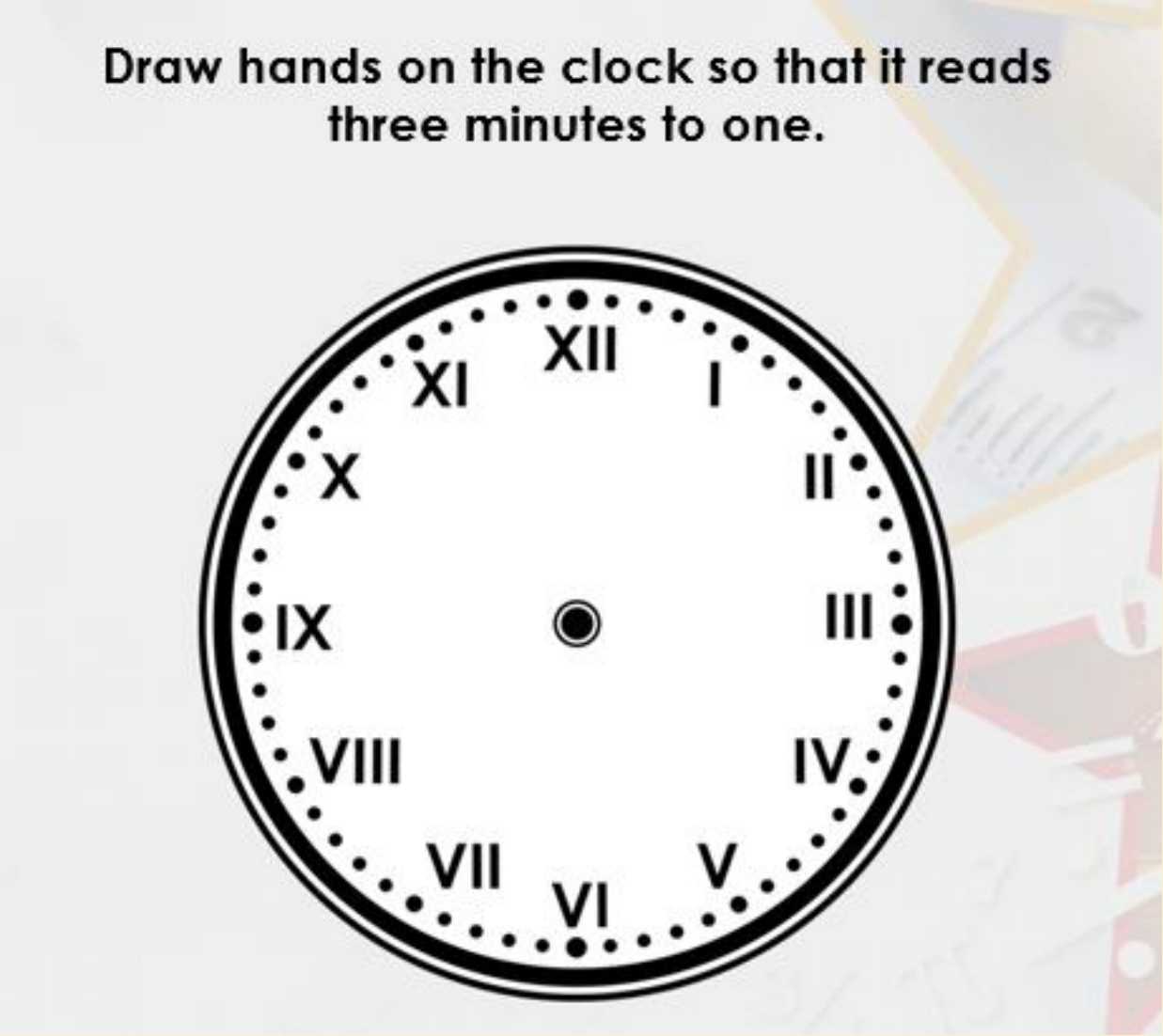

Draw it in your exercise book.

Reflective Teaching - Answers

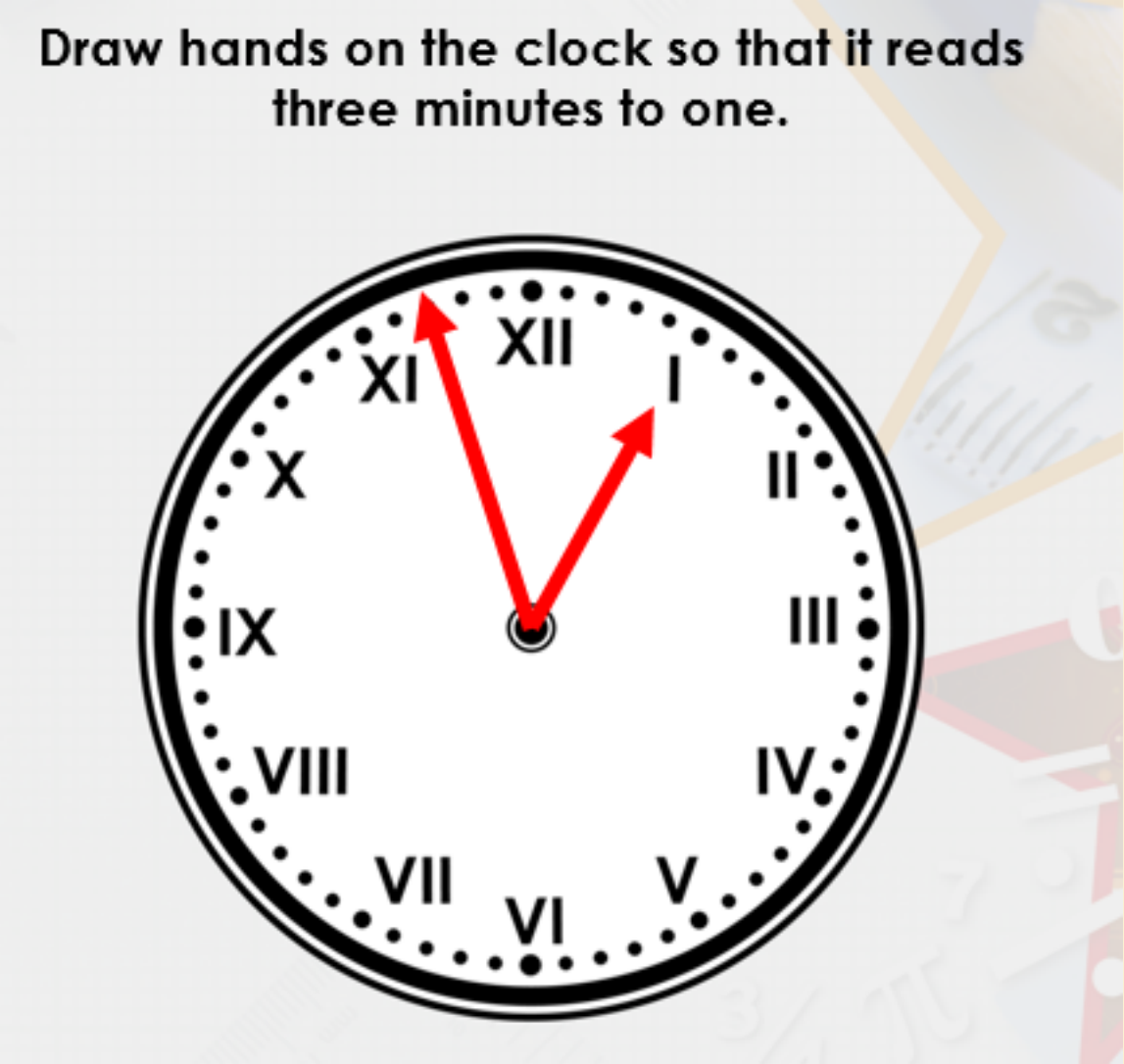

Reflective Doing

True or false?

At eleven minutes past six, the minute hand is pointing between the two and the three.

Draw the clock in your book with the hands in the correct place for the time.

Reflective Doing - Answers

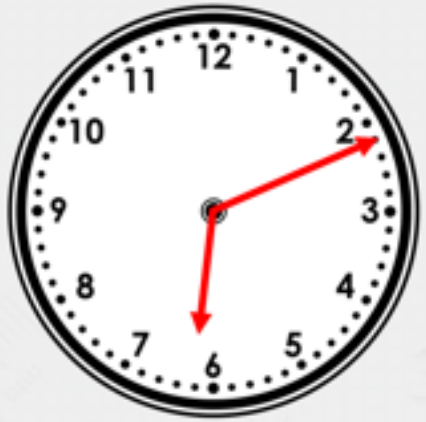

True or false?

At eleven minutes past six, the minute hand is pointing between the two and the three.

True

Independent work

The following slides are questions for you to work through independently.

There are 3 sets of work - 1 chili (the easiest), 2 chilies, 3 chilies (the hardest). Choose one set you feel most comfortable with.

Independent work

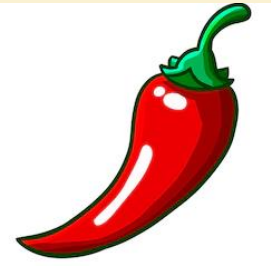

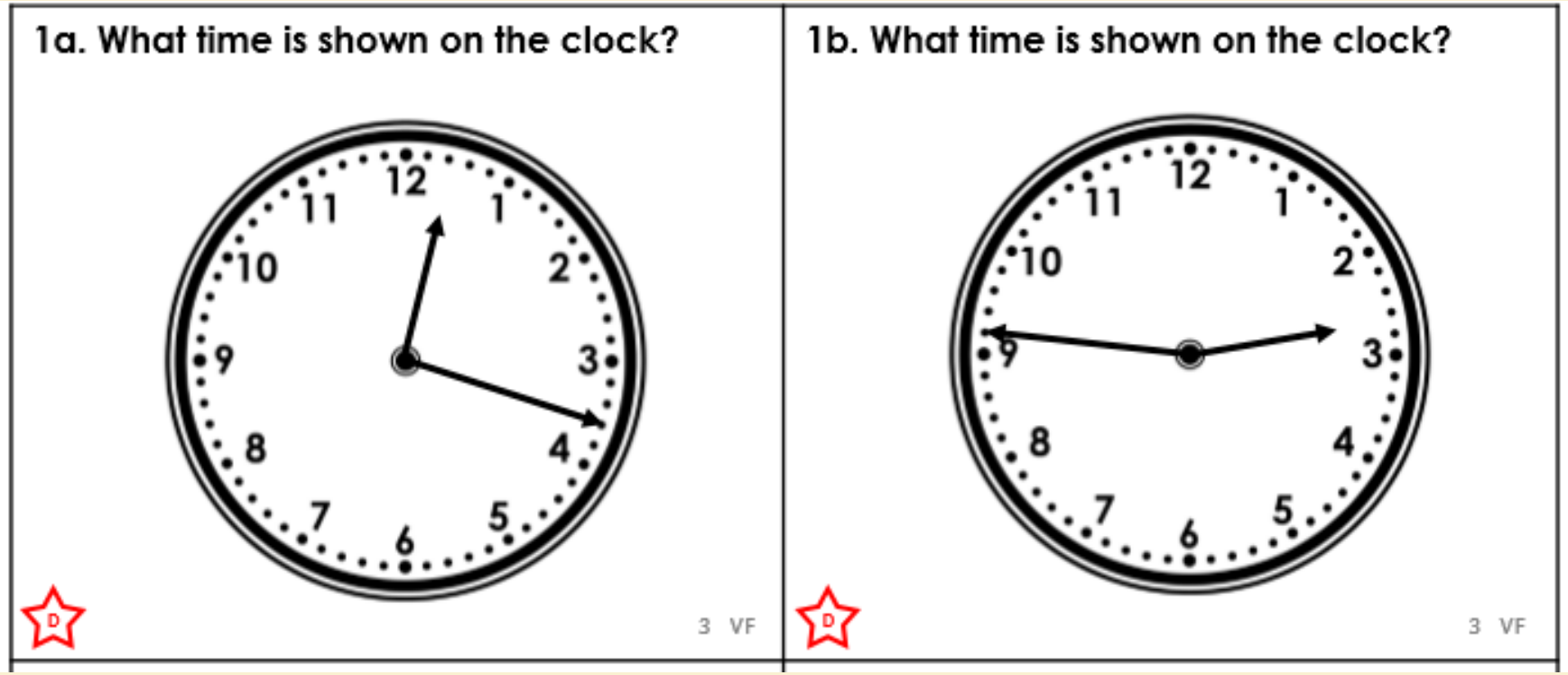

Independent work

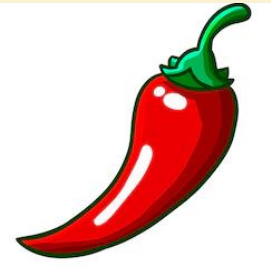

2a.

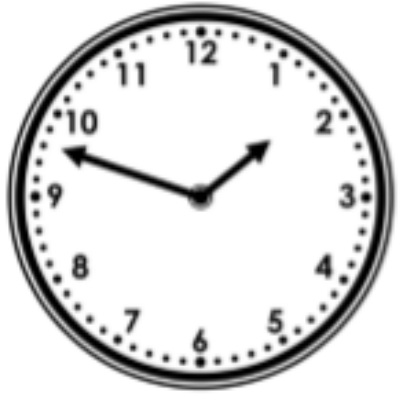

Tick the correct time shown on the clock.

- Seven minutes to 10
- Eight minutes past 1
- Twelve minutes to two

D

3 VF

2b.

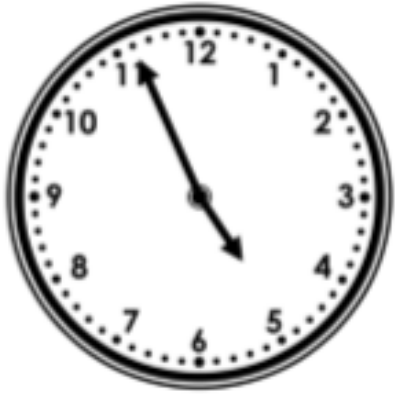

Tick the correct time shown on the clock.

- Five past 11
- Six minutes to 5
- Four minutes to 5

D

3 VF

Independent work

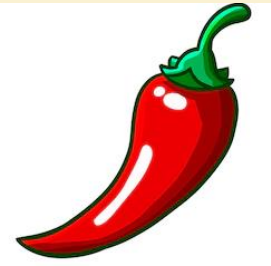

3a.

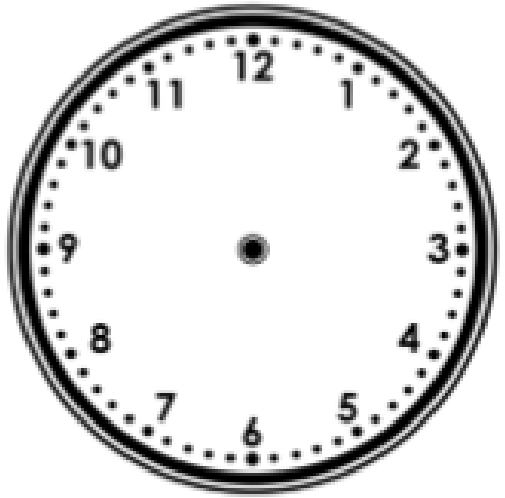

Draw hands on the clock so that it reads twenty-two minutes past three.

3 VF

3b.

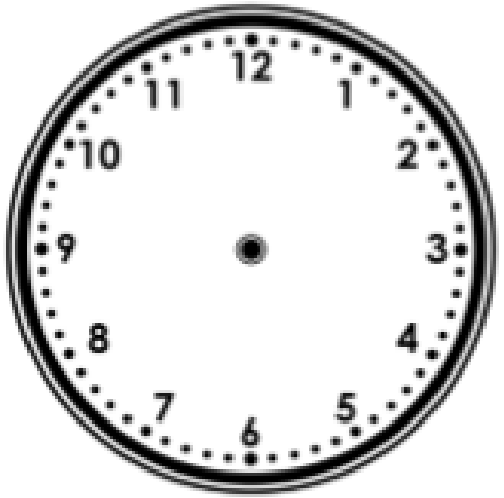

Draw hands on the clock so that it reads eleven minutes to one.

3 VF

Independent work

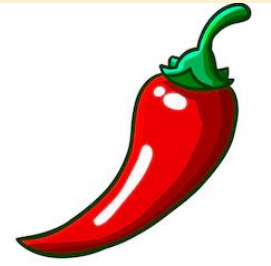

4a. True or false? At twenty-two minutes past three, the minute hand is pointing between the three and the four. D 3 VF	**4b. True or false?** At 8 minutes past one, the minute hand is pointing between the one and the two. D 3 VF

Independent work

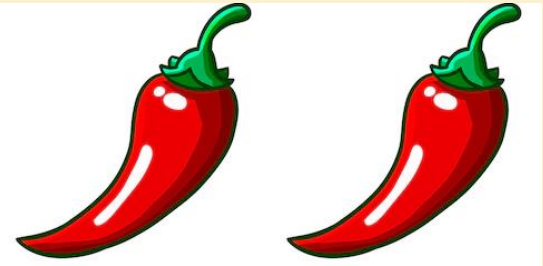

5a.

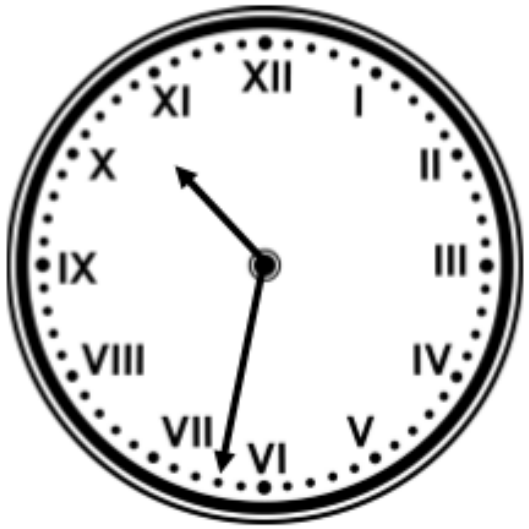

What time is shown on the clock?

3
VF

5b.

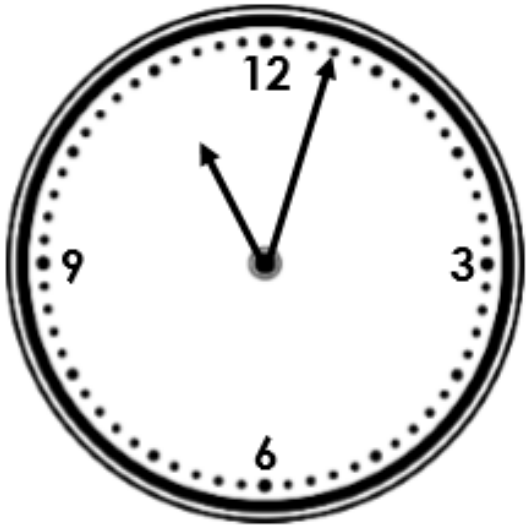

What time is shown on the clock?

3
VF

Independent work

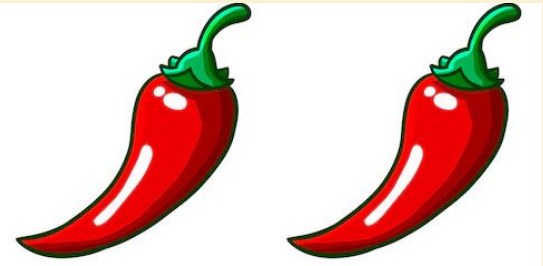

6a.

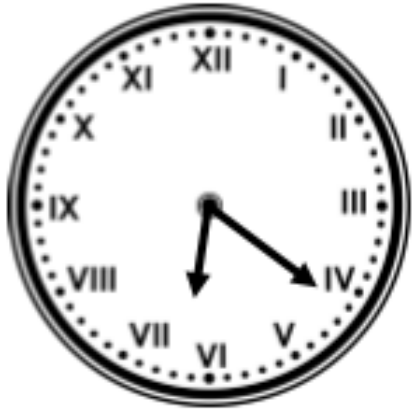

Tick the correct time shown on the clock.

- Twenty-one minutes past 6
- Twenty-eight minutes to 4
- Twenty-one minutes past 7

E

3 VF

6b.

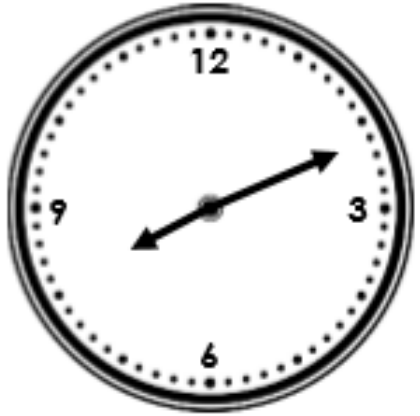

Tick the correct time shown on the clock.

- Nineteen minutes to 2
- Eleven minutes past eight.
- Forty minutes past 2

E

3 VF

Independent work

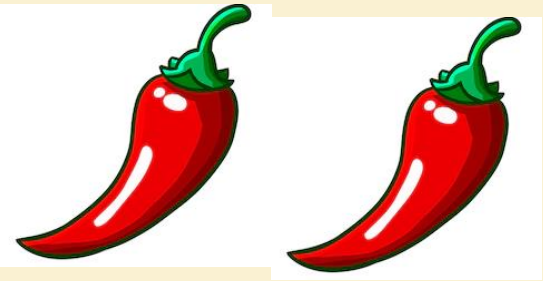

7a.

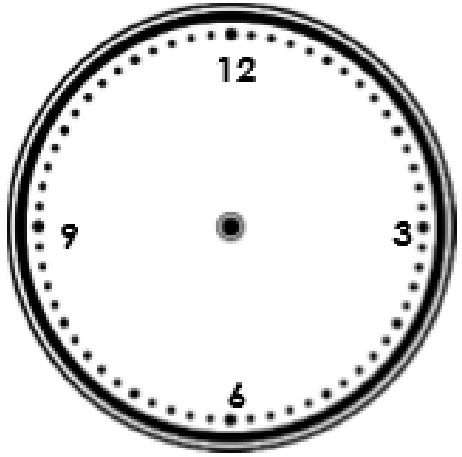

Draw hands on the clock so that it reads four minutes past eight.

3 VF

7b. Draw hands on the clock so that it reads thirteen minutes to five.

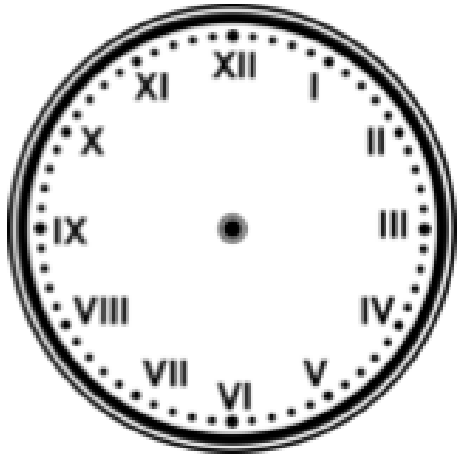

3 VF

Independent work

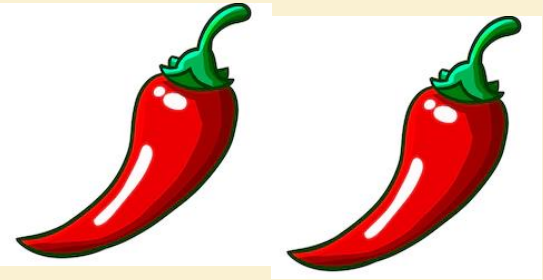

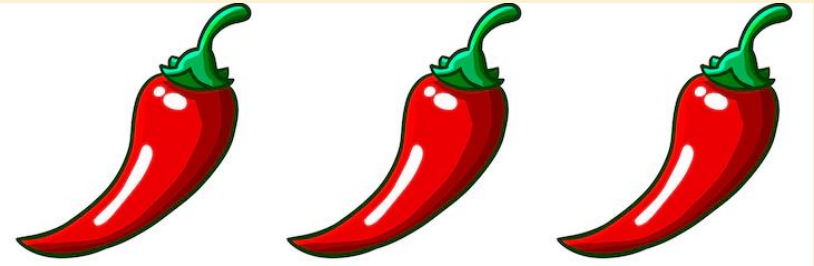

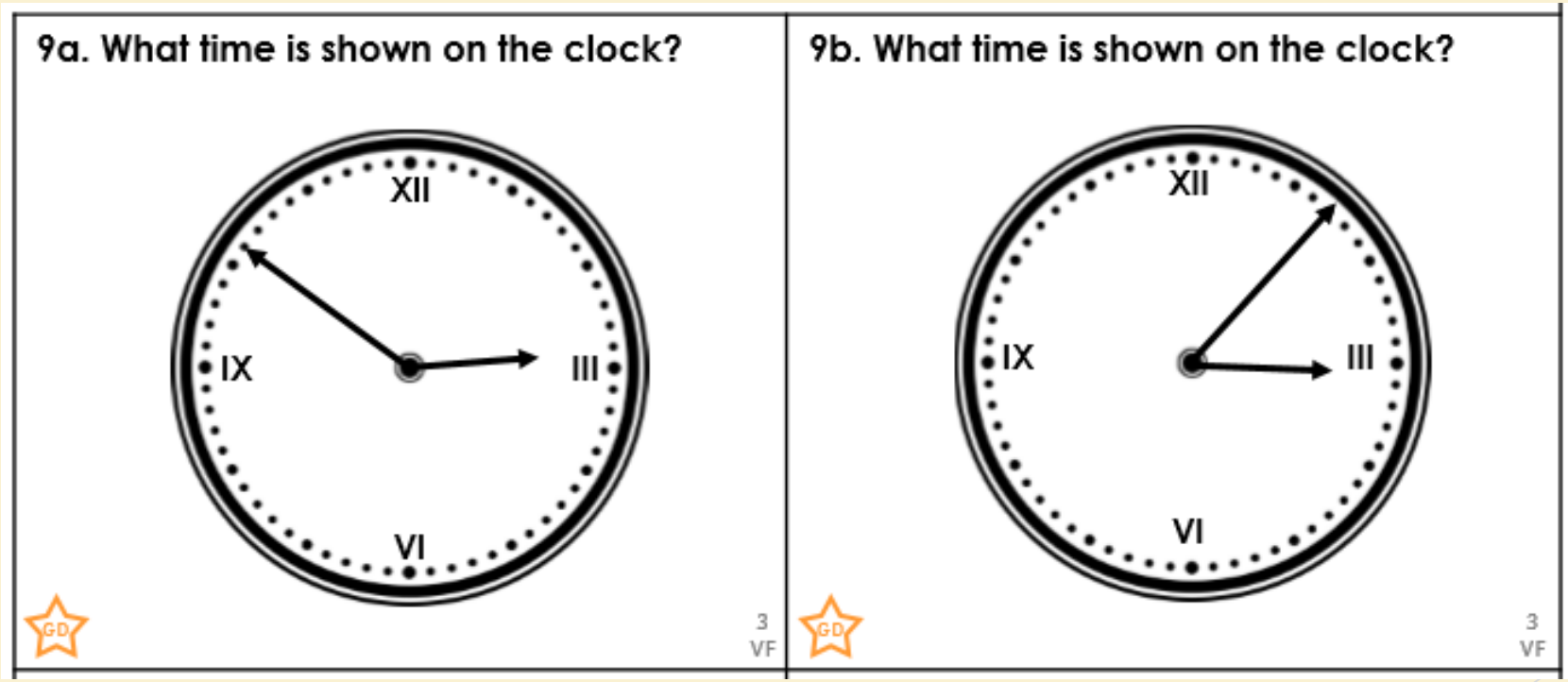

8a. True or false?	8b. True or false?
At twenty-three minutes to eleven, the minute hand is pointing between the seven and the eight.	At seventeen minutes past ten, the minute hand is pointing between the four and the five.
E 3 VF	E 3 VF

Independent work

Independent work

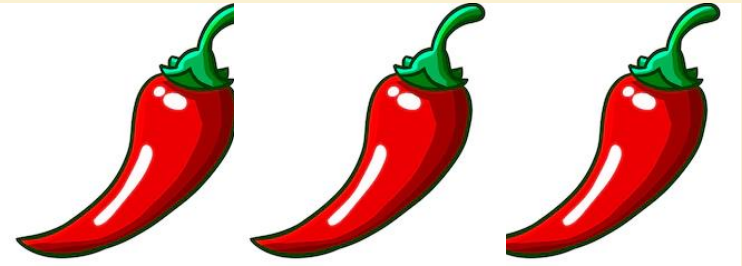

10a.

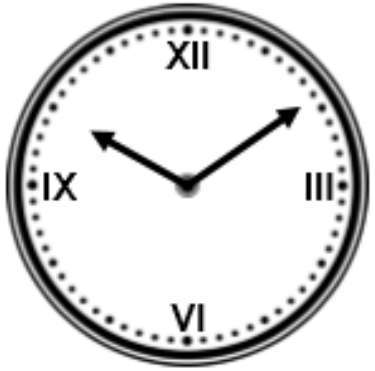

Tick the correct time shown on the clock.

- Nine minutes to ten
- Nine minutes to two
- Nine minutes past ten

GD

3 VF

10b.

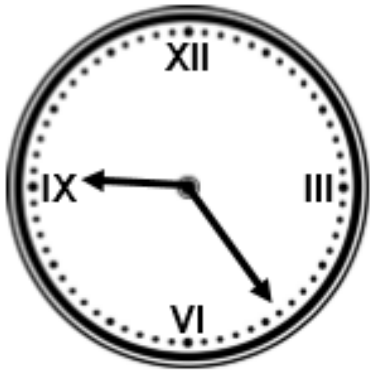

Tick the correct time shown on the clock.

- Twenty-four minutes to 9
- Twenty-four minutes past 9
- Fourteen minutes to five

GD

3 VF

Independent work

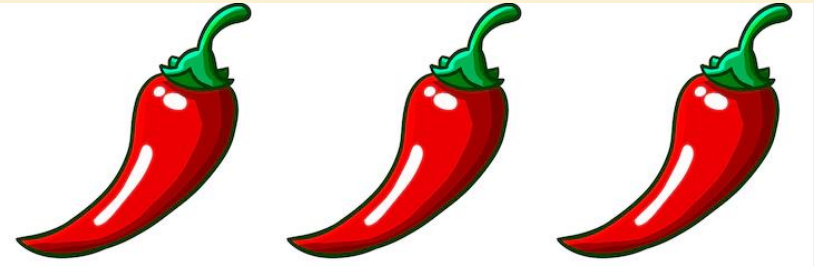

11a.

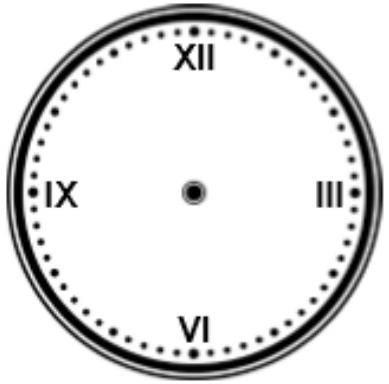

Draw hands on the clock so that it reads twenty-seven minutes past ten.

3 VF

11b.

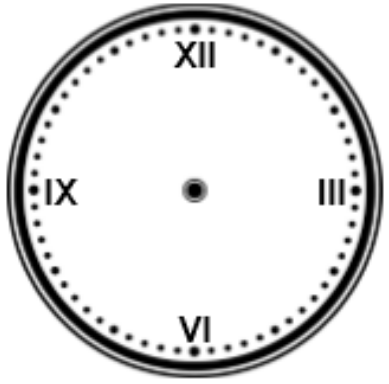

Draw hands on the clock so that it reads six minutes to two.

3 VF

Independent work

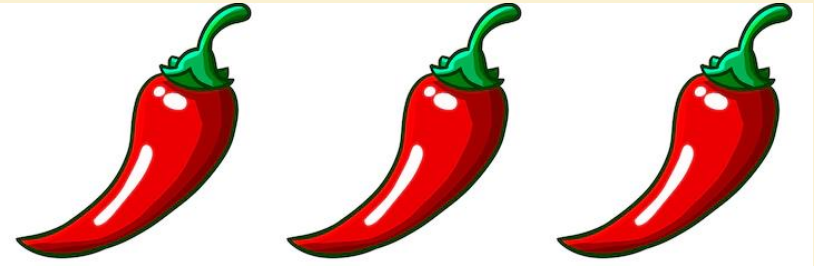

12a. True or false?	12b. True or false?
At nine minutes past six, the minute hand is pointing between the twelve and the one.	At thirteen minutes to ten, the minute hand is pointing between the nine and the ten.
GD 3 VF	GD 3 VF

Answers

Developing

1a. 18 minutes past 12

2a. Twelve minutes to 2

3a.

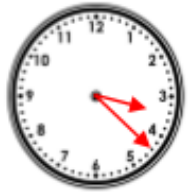

4a. False, it would be between 4 and 5.

Developing

1b. 14 minutes to 3 or 46 minutes past 2.

2b. Four minutes to 5

3b.

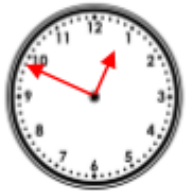

4b. True

Expected

5a. 28 minutes to 11 or 32 minutes past 10.

6a. Twenty-one minutes past 6

7a.

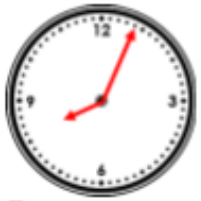

8a. True

Expected

5b. 3 minutes past 11

6b. Eleven minutes past 8

7b.

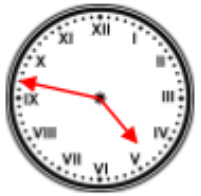

8b. False, it would be between 3 and 4.

Greater Depth

9a. 9 minutes to 3 or 51 minutes past 2

10a. Nine minutes past ten

11a.

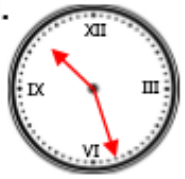

12a. False, it would be between 1 and 2.

Greater Depth

9b. 7 minutes past 3

10b. Twenty-four minutes past 9

11b.

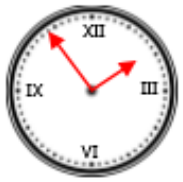

12b. True

Reflection Time

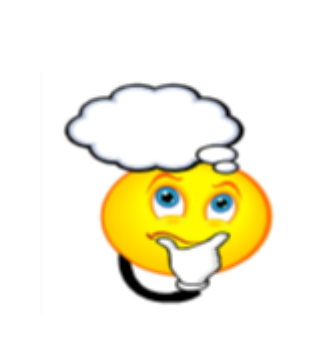

The time is twenty-one minutes to three.
Which arrow is the correct minute hand?

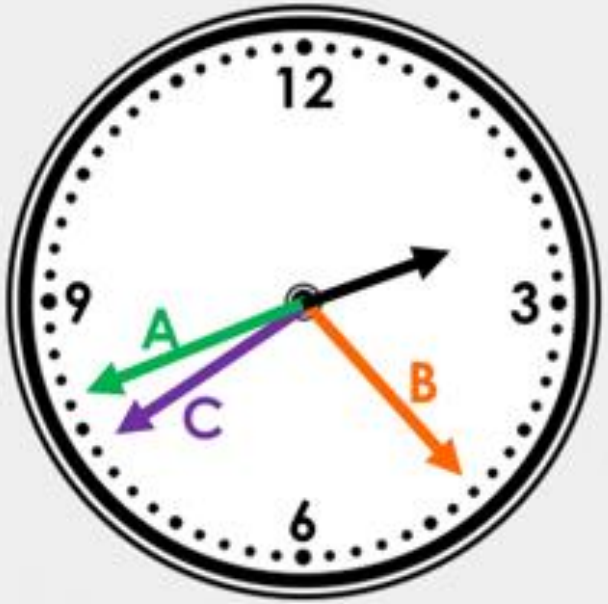

Explain why.

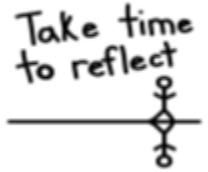

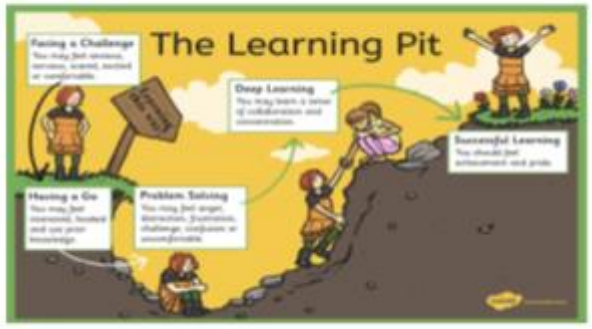

Reflection Time - Answers

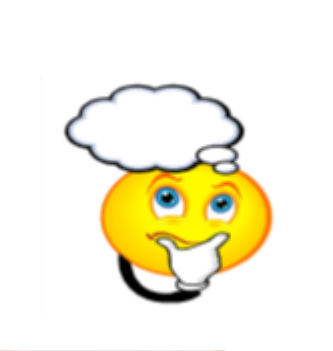

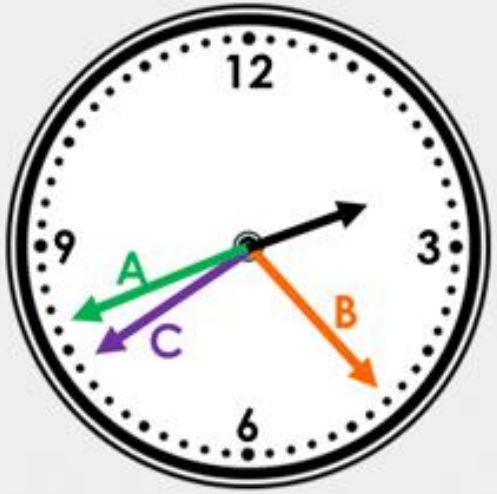

The time is twenty-one minutes to three.
Which arrow is the correct minute hand?

Explain why.

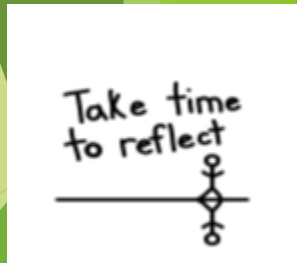

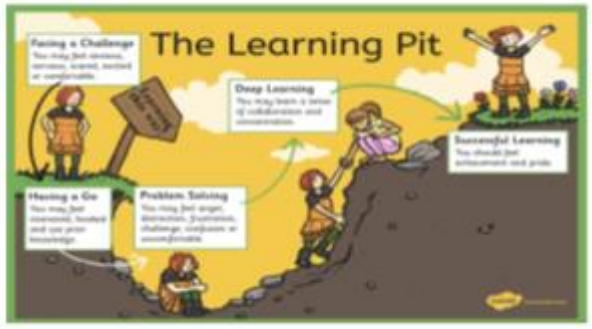

C because it is 'to' the hour so the minute hand is after the 6 and there are 21 minutes until the minute hand gets to the twelve for the next hour.