TIME – DAY 2

Years, Months, Weeks and Days

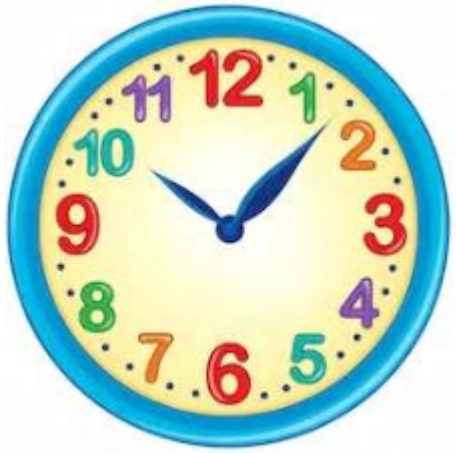

STARTER

Which months have the most days?

Which month has the fewest days?

How many months have 28 days?

How many days are in one year?

How many weeks are in two years?

How often do leap years occur?

Which month gets an extra day in a leap year?

STARTER

Which months have the most days?

January, March, May, July, August, October and December

Which month has the fewest days?

February

How many months have 28 days?

All of them

How many days are in one year?

365

How many weeks are in two years?

104

How often do leap years occur?

Every four years

Which month gets an extra day in a leap year?

February

FLUENCY

Complete the statements.

There are ☐ days in January.

There are ☐ months in half a year.

There are ☐ days in 5 weeks 3 days.

FLUENCY

There are 31 days in January.

There are 6 months in half a year.

There are 38 days in 5 weeks 3 days.

FLUENCY

Circle the true statement.

There are 17 days in 3 weeks.

There are 24 months in 2 years.

There are 50 weeks in 1 year.

FLUENCY

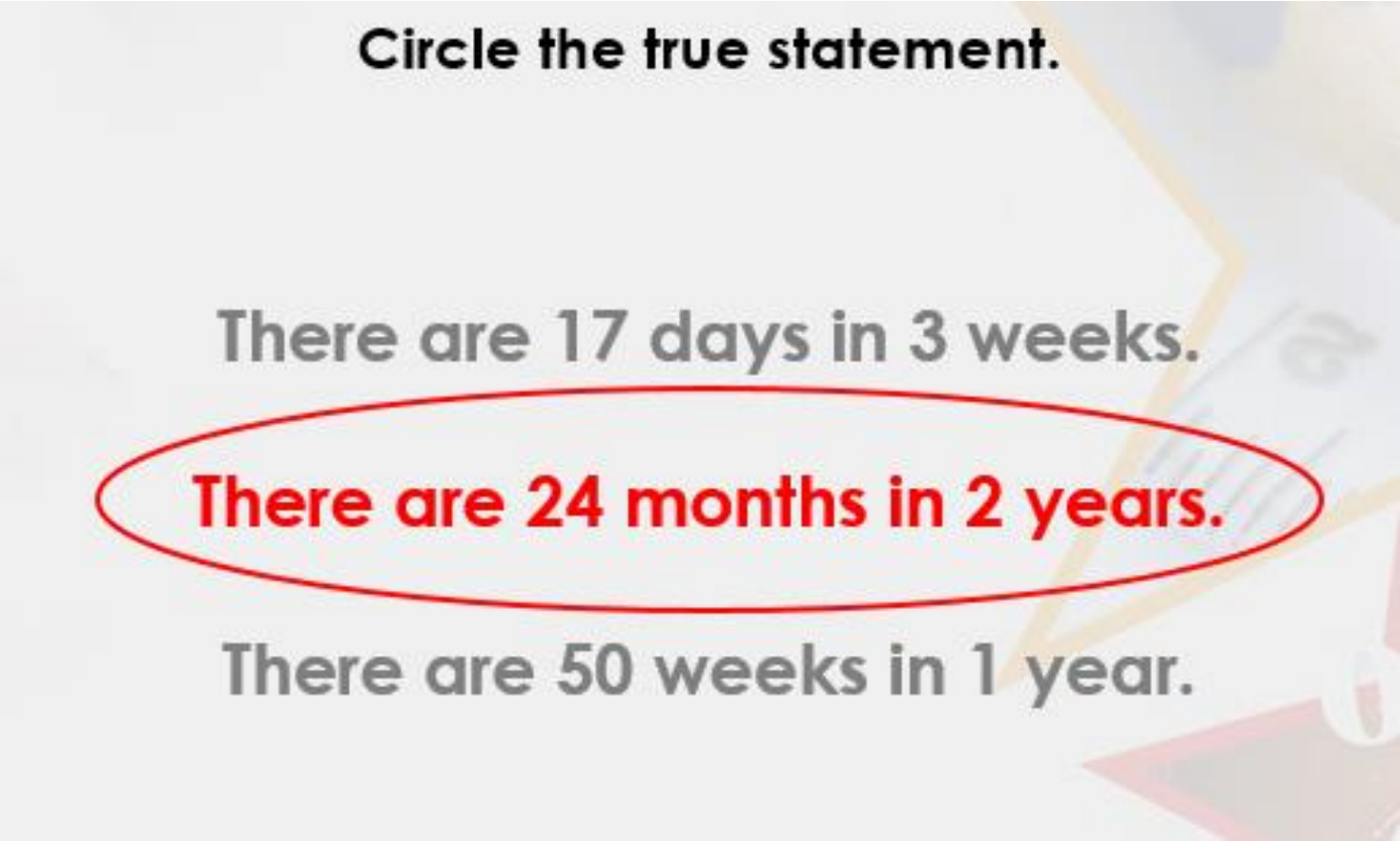
Circle the true statement.
There are 17 days in 3 weeks.
There are 24 months in 2 years.
There are 50 weeks in 1 year.

FLUENCY

Match the durations.

28 days	14 days
2 weeks	1 and a half years
18 months	4 weeks

FLUENCY

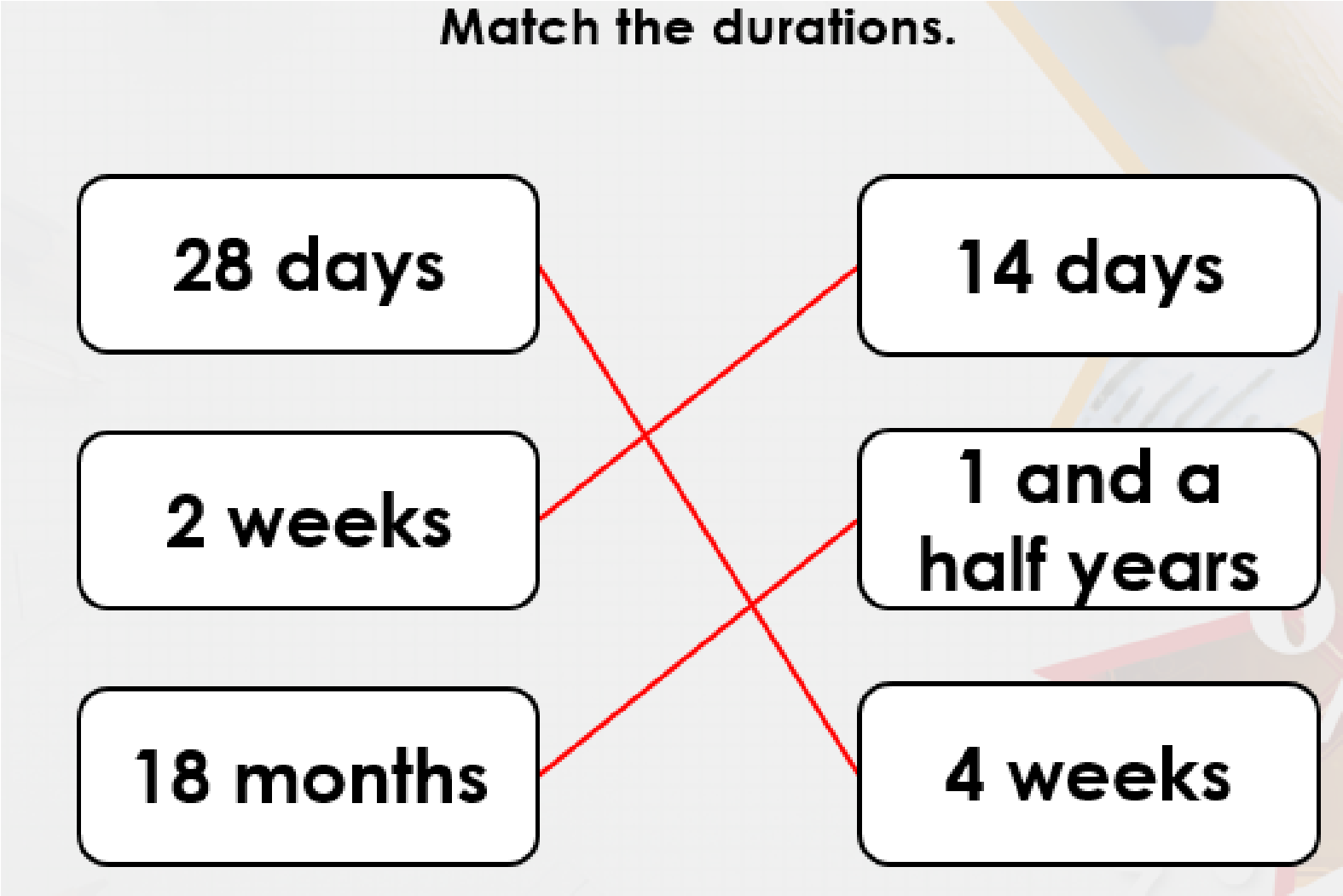
Match the durations.
28 days
2 weeks
18 months
14 days
1 and a half years
4 weeks

FLUENCY

Circle the longest duration.

1 month

3 days

2 weeks

FLUENCY

Circle the longest duration.

1 month

3 days

2 weeks

PROBLEM SOLVING

Amit is 8 years and 11 months old.
Jerry is 5 months older than Amit.
Alex is 6 months younger than Jerry.

How old is Alex?

Alex is ☐ years and ☐ months old.

PROBLEM SOLVING

Amit is 8 years and 11 months old.
Jerry is 5 months older than Amit.
Alex is 6 months younger than Jerry.

How old is Alex?

Alex is 8 years and 10 months old.

PROBLEM SOLVING

George is going camping.
He starts his trip on the 28th March.
He camps for 2 weeks in Cornwall, then camps for 5 days in Devon.

Mon	Tue	Wed	Thurs	Fri	Sat	Sun
		28	29	30	31	
April						
						1
2	3	4	5	6	7	8
9	10	11	12	13	14	15
16	17	18	19	20	21	22

What date does he finish camping?

PROBLEM SOLVING

George is going camping.
He starts his trip on the 28th March.
He camps for 2 weeks in Cornwall, then camps for 5 days in Devon.

Mon	Tue	Wed	Thurs	Fri	Sat	Sun
		28	29	30	31	
April						
						1
2	3	4	5	6	7	8
9	10	11	12	13	14	15
16	17	18	19	20	21	22

What date does he finish camping?

Jack finishes camping on Monday 16th April.

REASONING

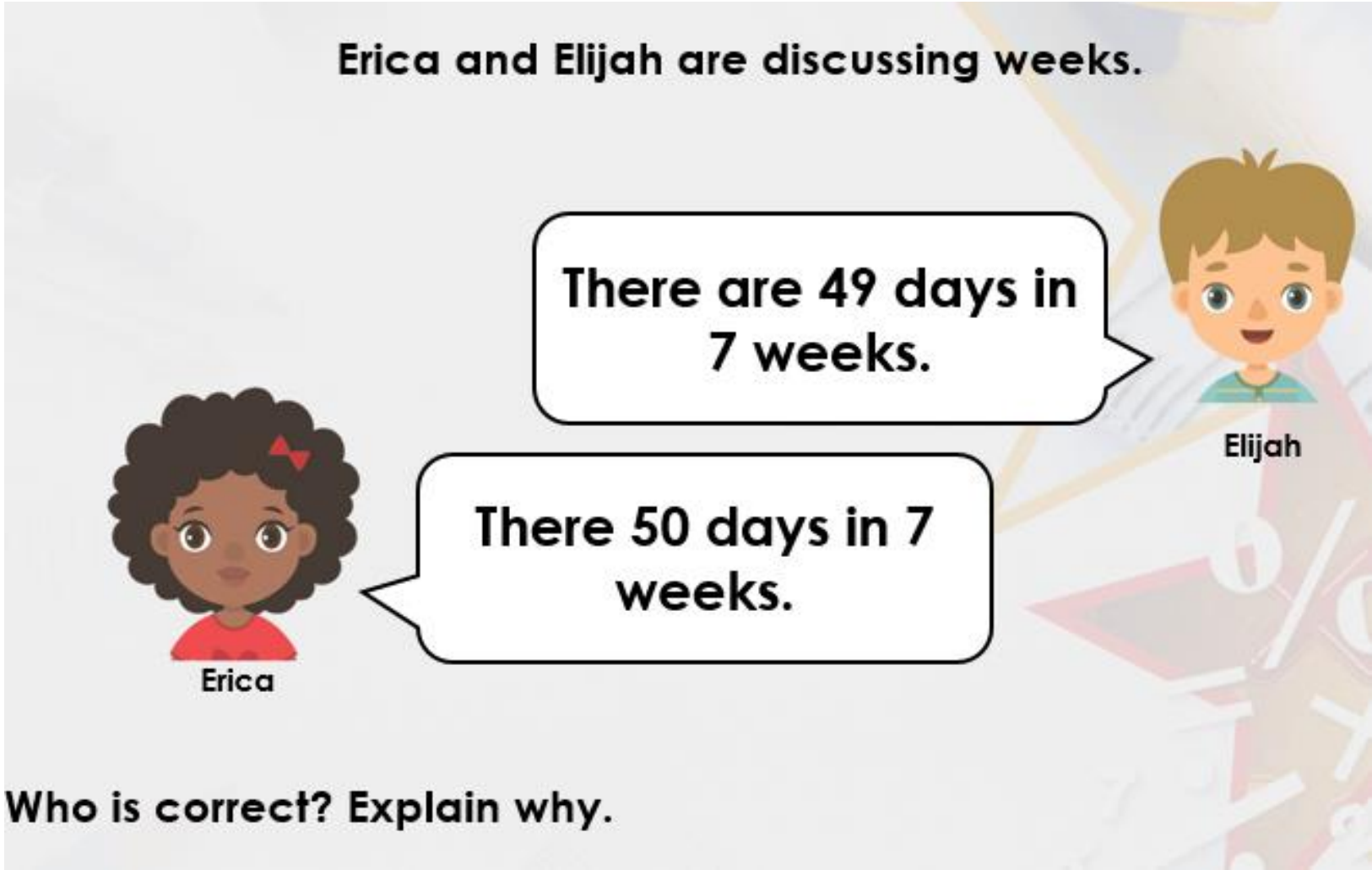
Erica and Elijah are discussing weeks.
There are 49 days in 7 weeks.
Elijah
There 50 days in 7 weeks.
Erica
Who is correct? Explain why.

REASONING

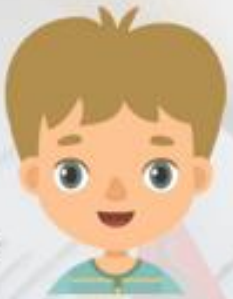

Erica and Elijah are discussing weeks.

Elijah

There are 49 days in 7 weeks.

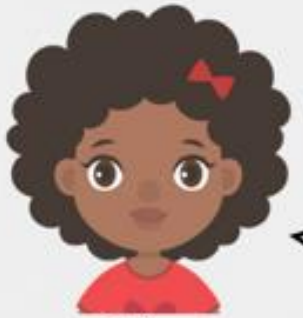

Erica

There 50 days in 7 weeks.

Who is correct? Explain why.

Elijah is correct because there are 7 days in 1 week.

7 x 7 = 49 days.